ΤΑΣΟΣ ΑΝΘΟΥΛΙΑΣ

Μαθηματικά
Α΄ δημοτικού

ΤΕΥΧΟΣ Α΄

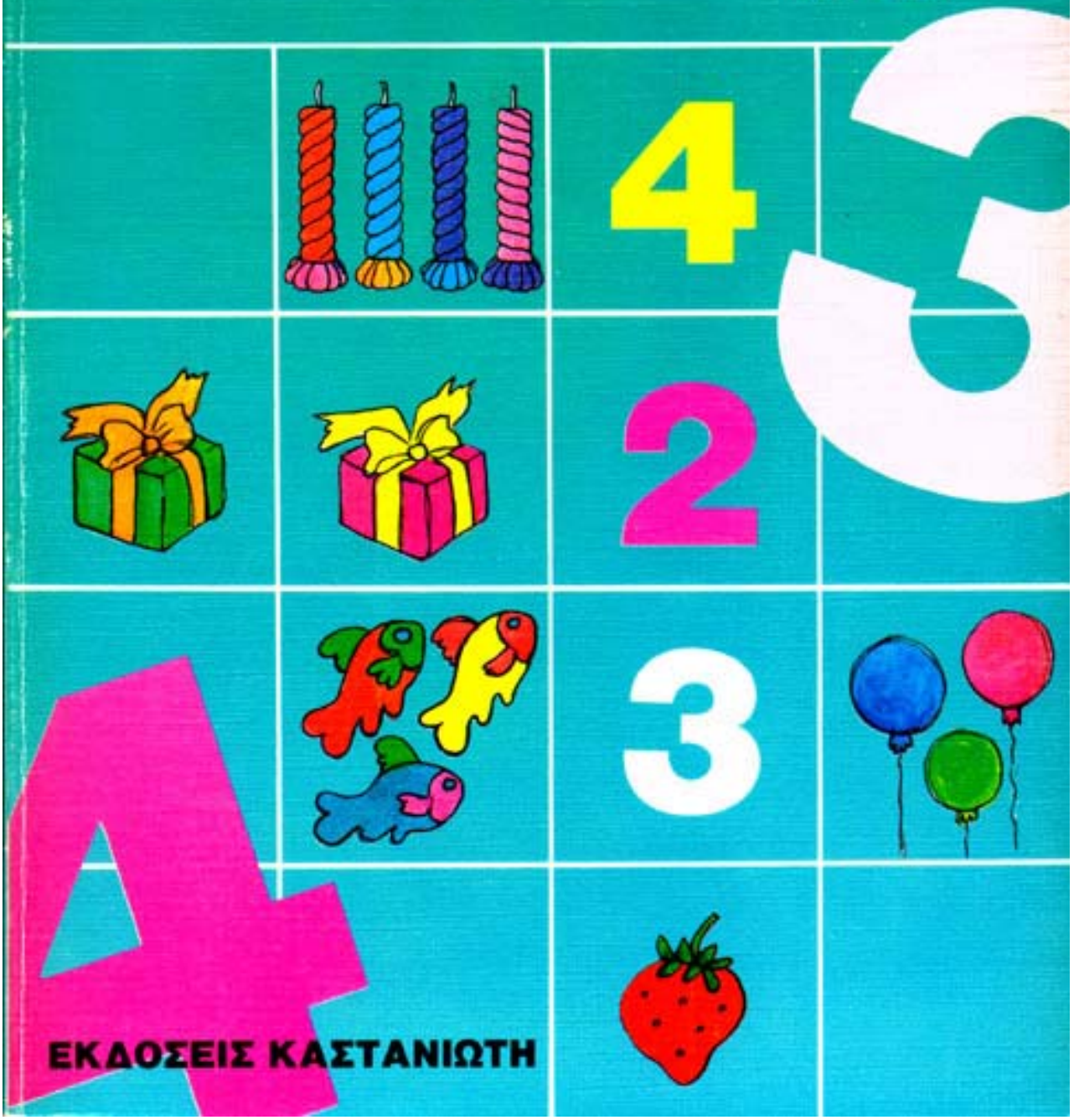

ΕΚΔΟΣΕΙΣ ΚΑΣΤΑΝΙΩΤΗ

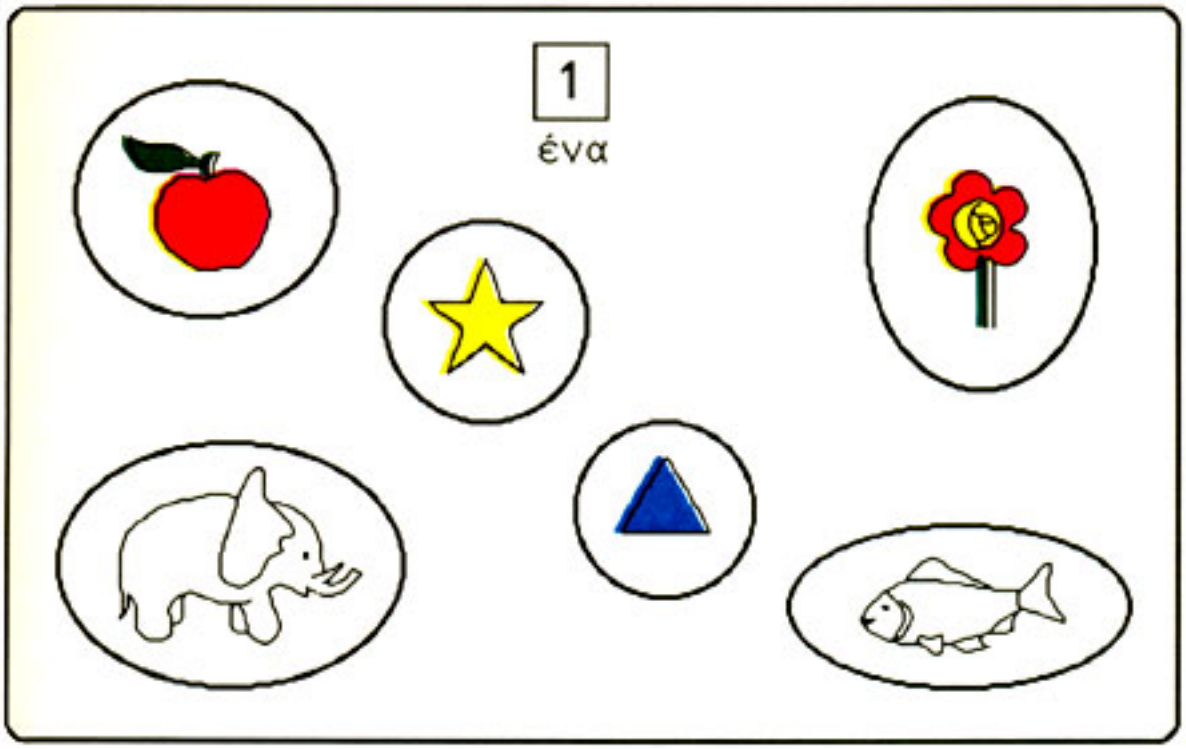

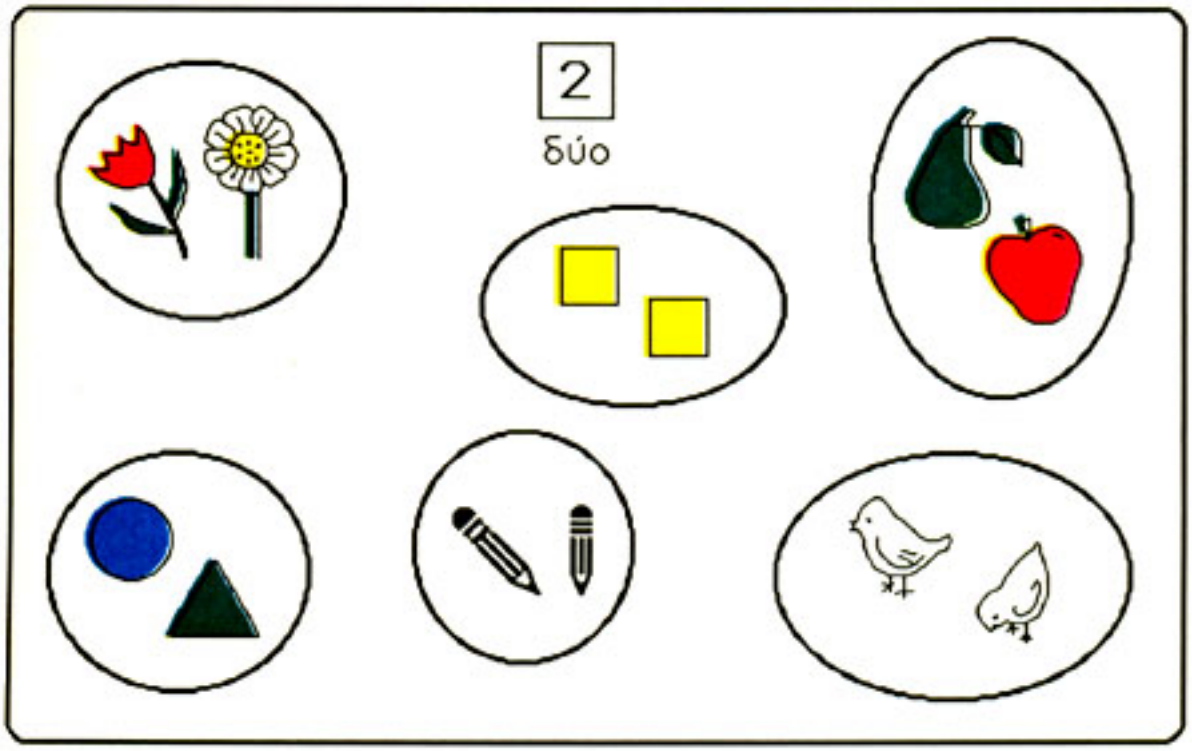

1
ένα

2
δύο

10

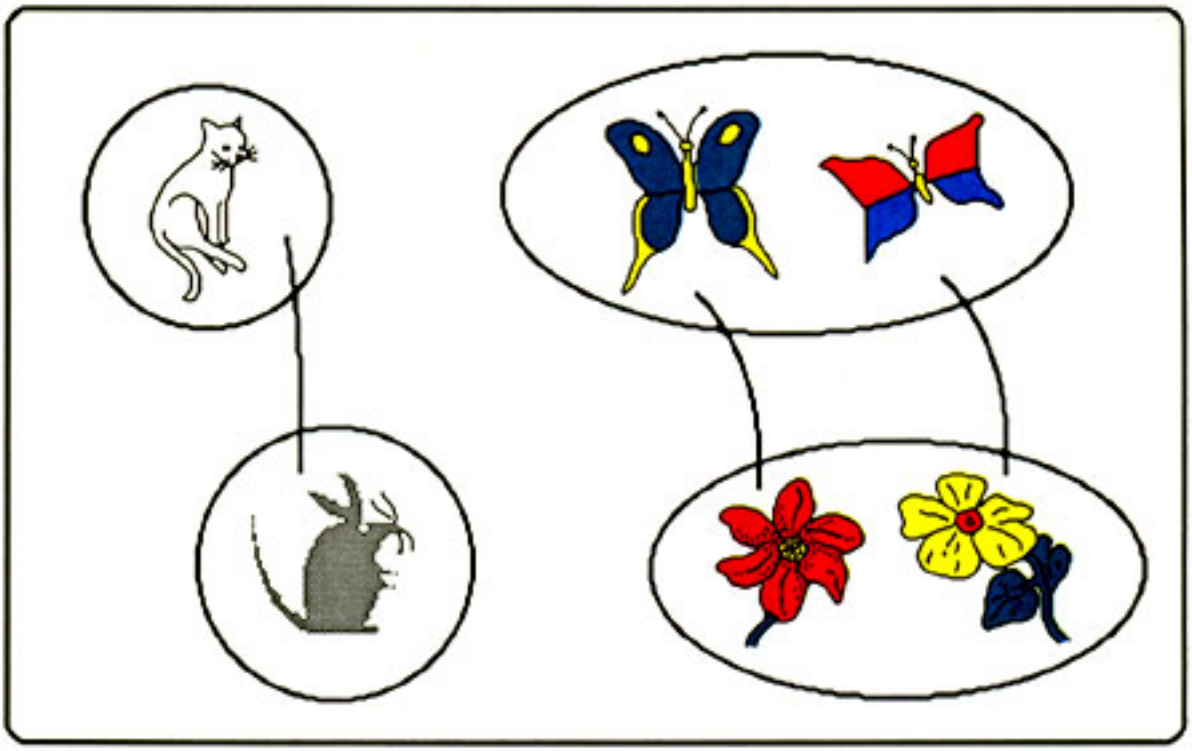

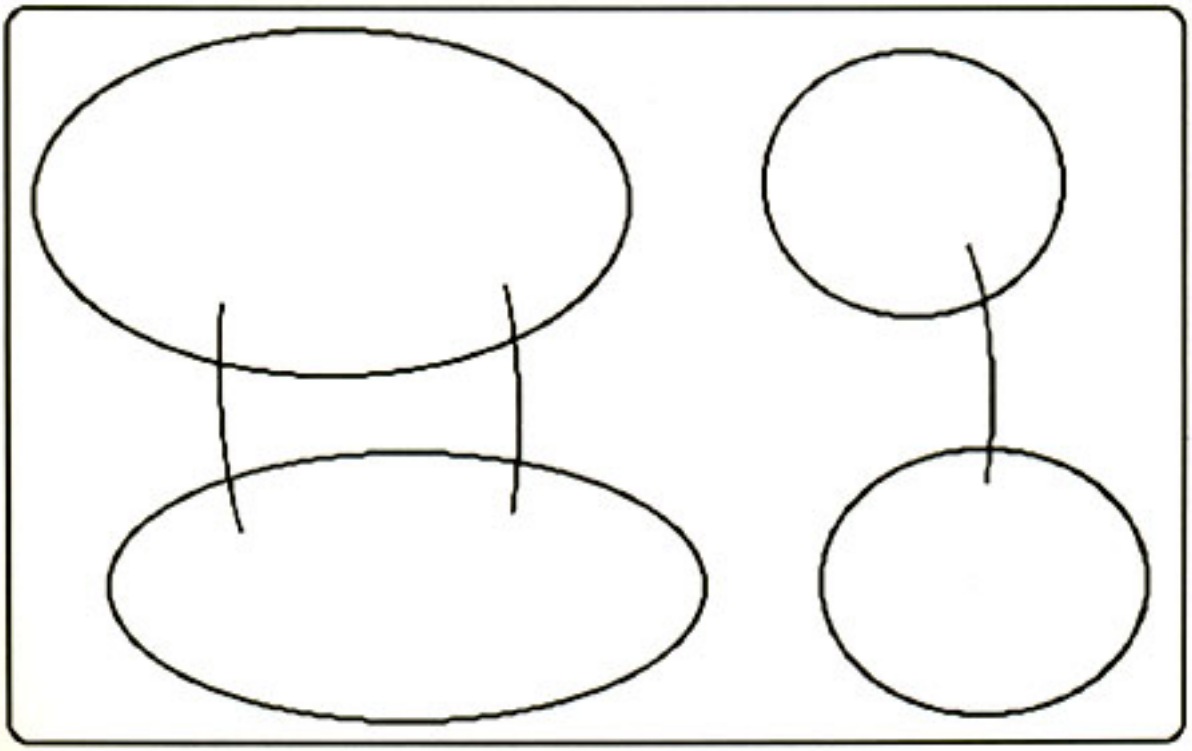

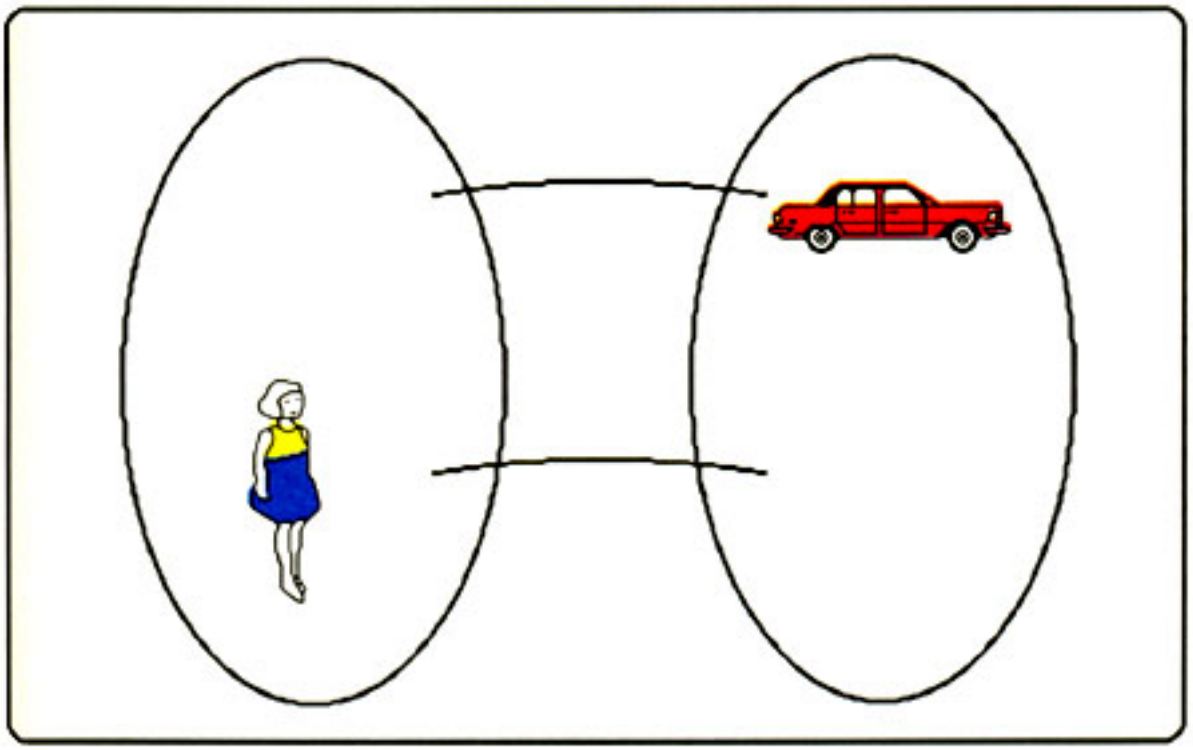

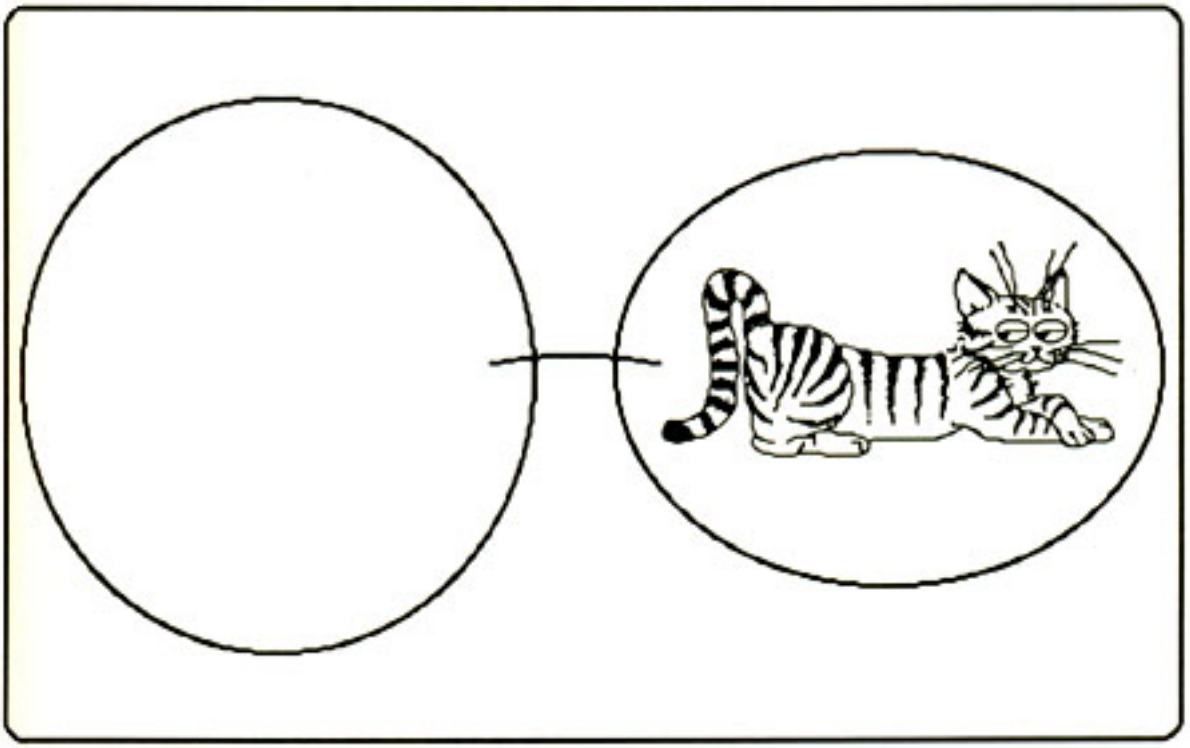

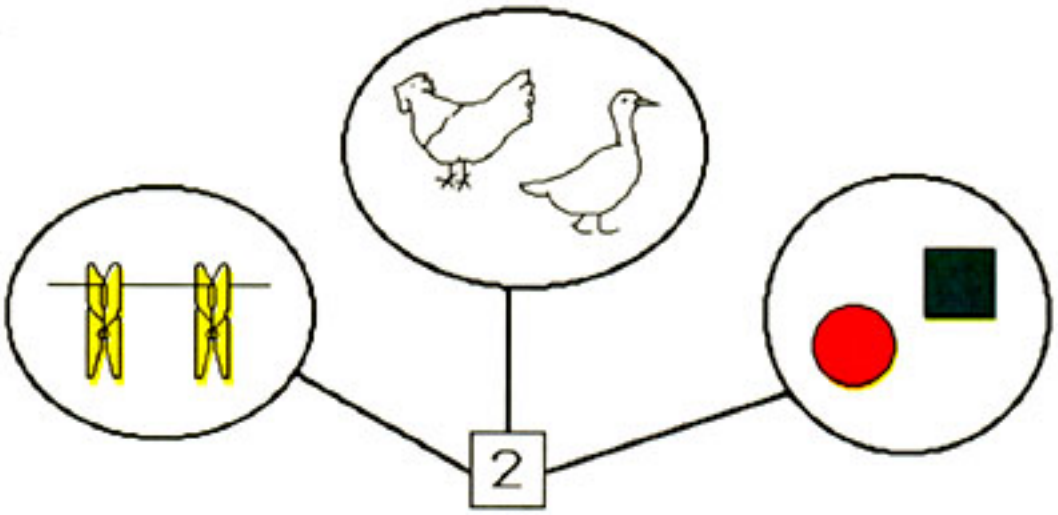

δύο

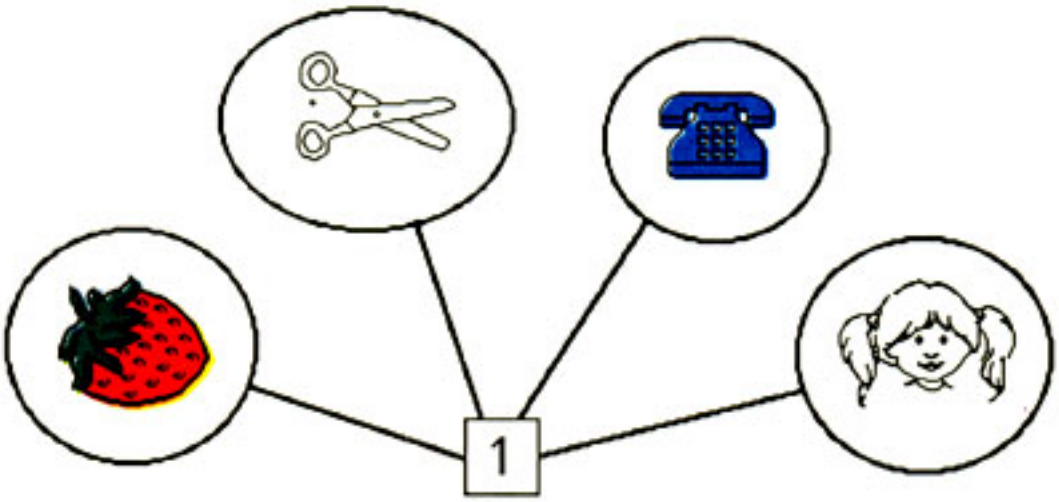

ένα

1										
2										

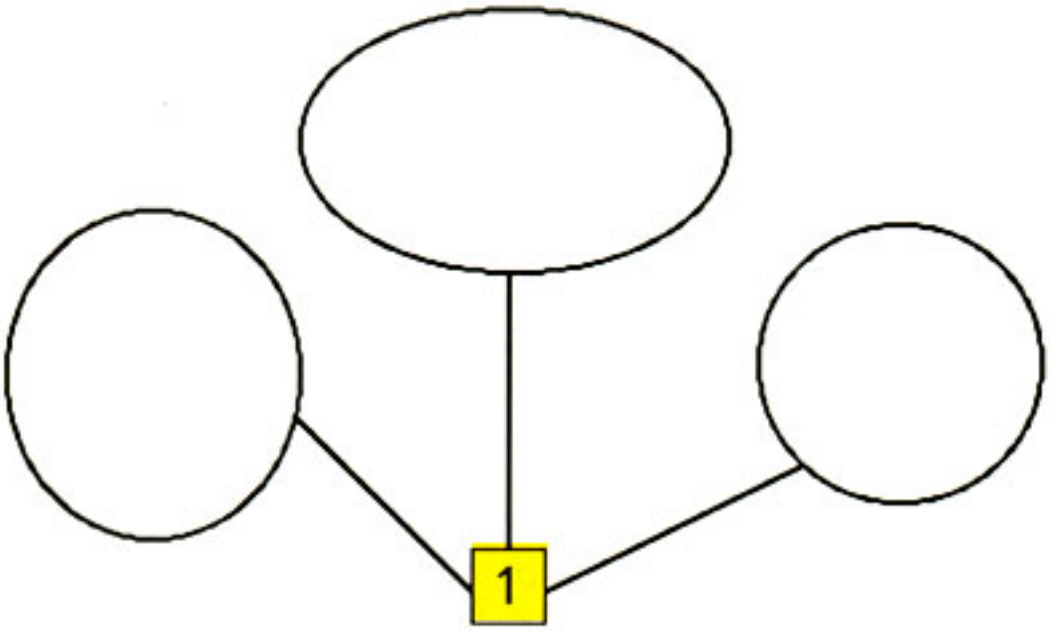

ένα

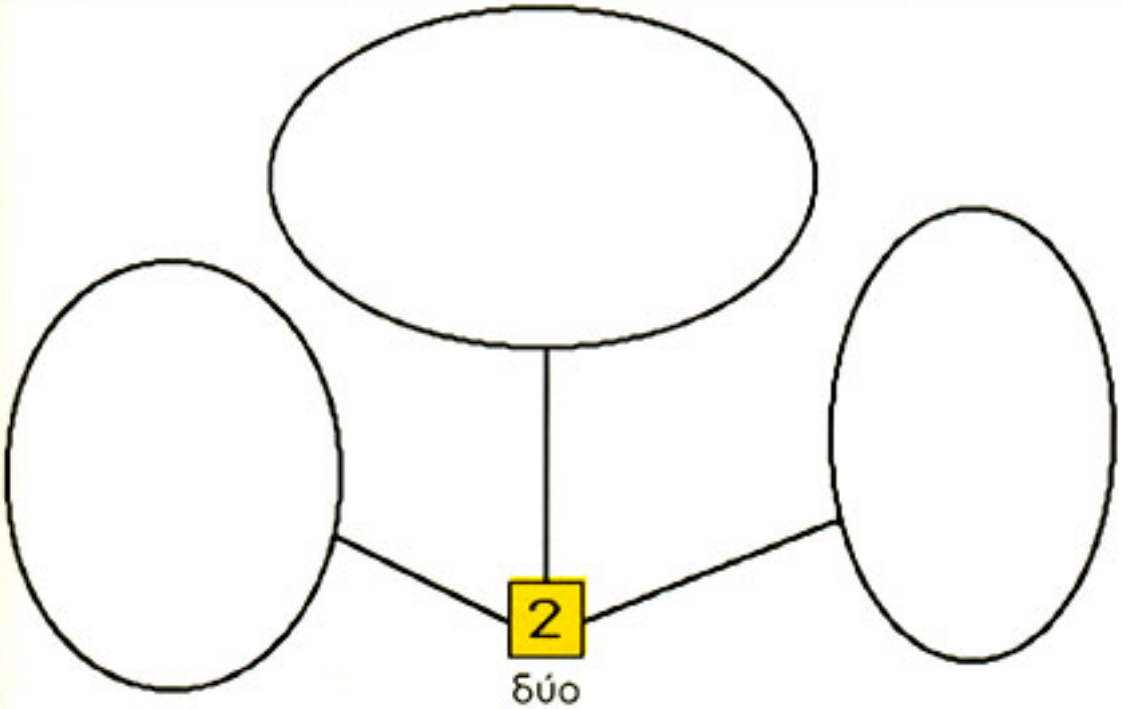

δύο

14

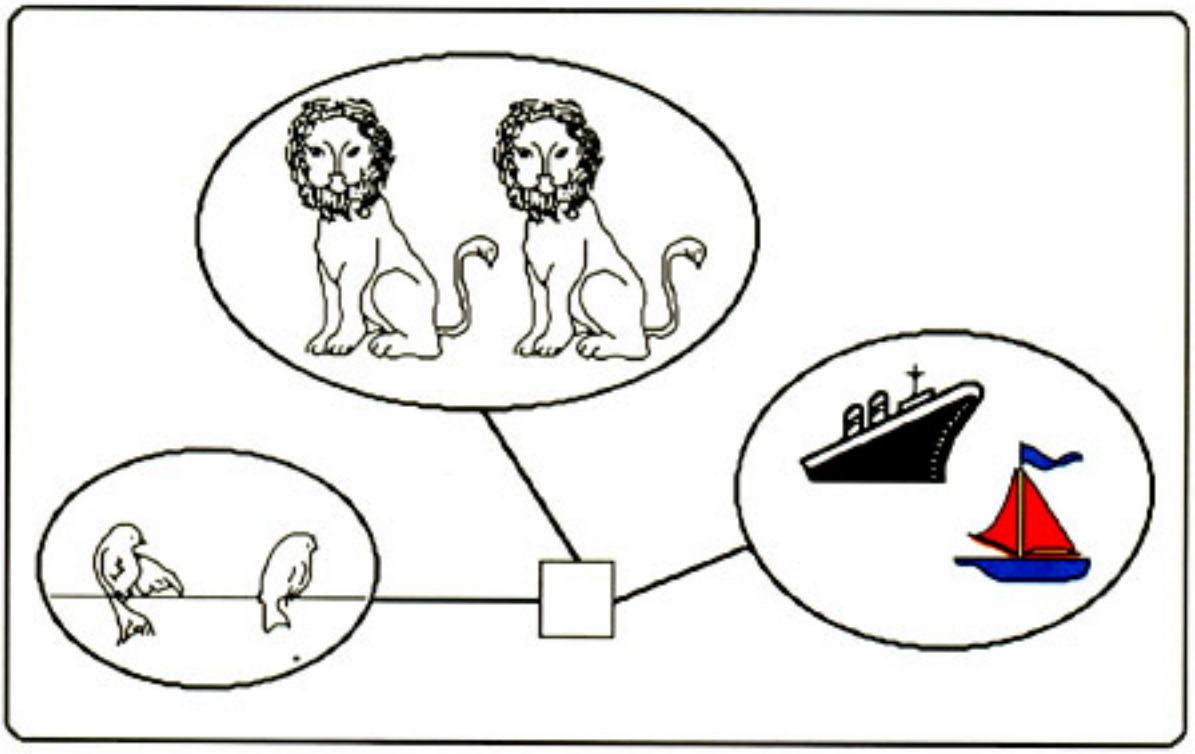

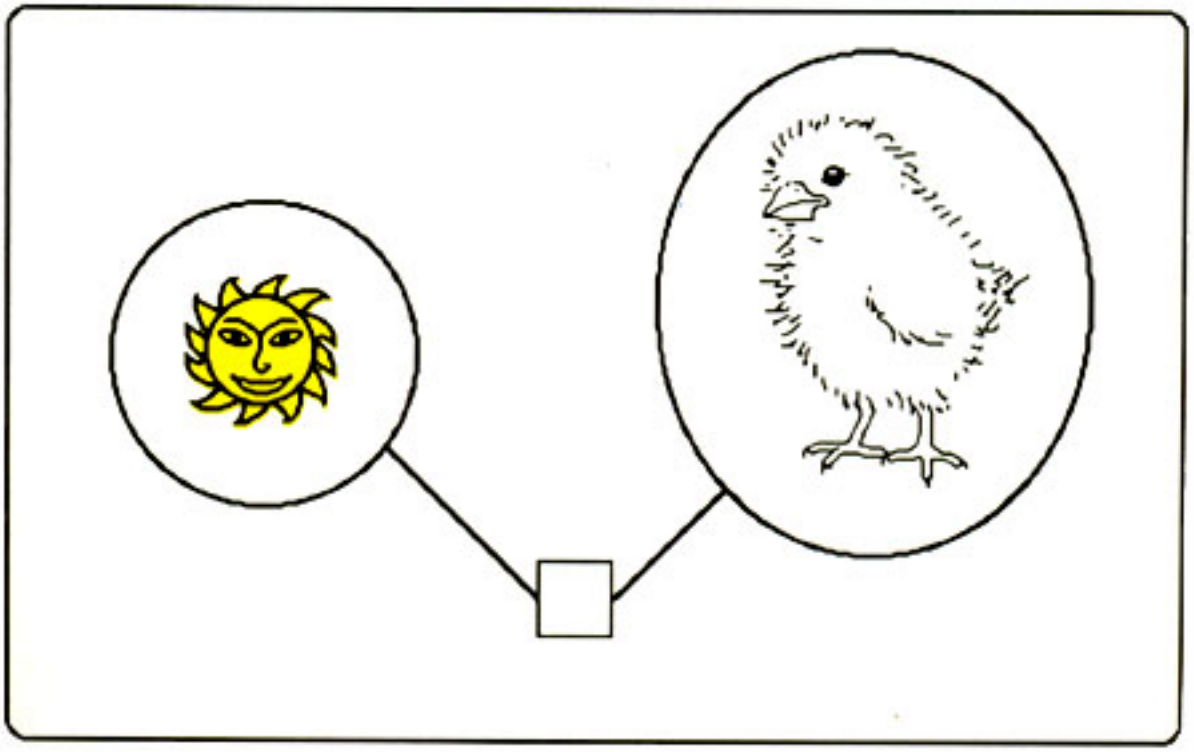

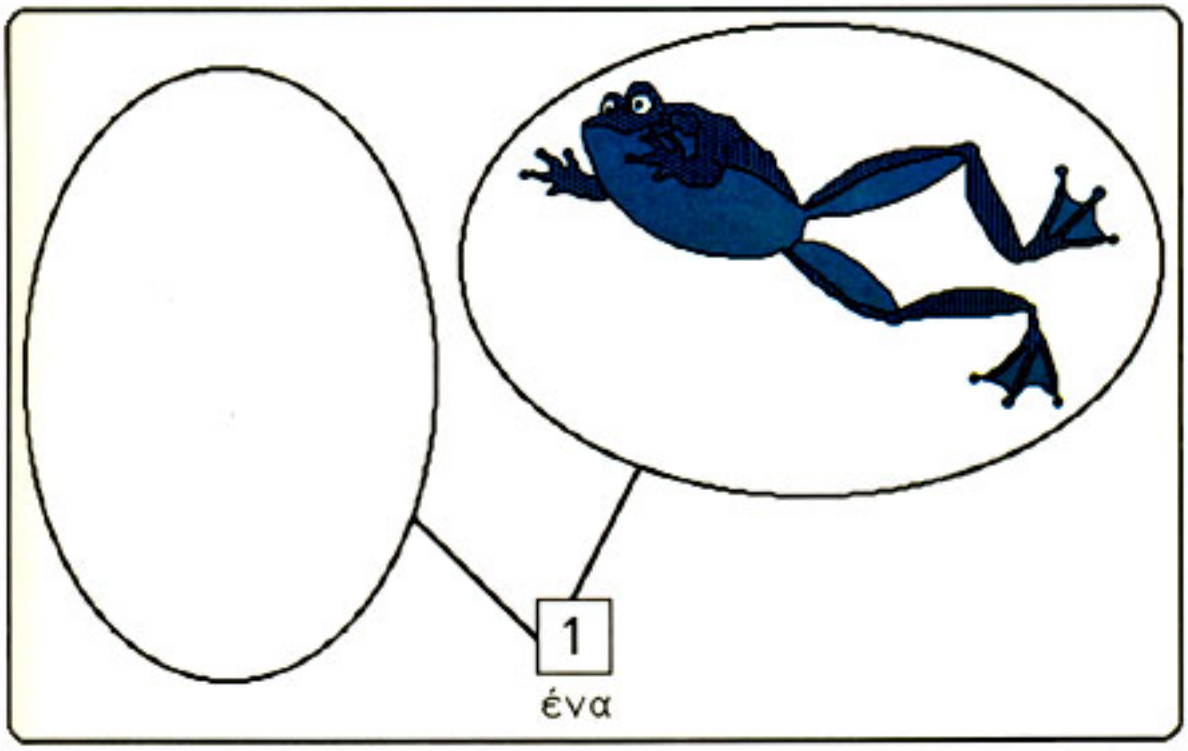

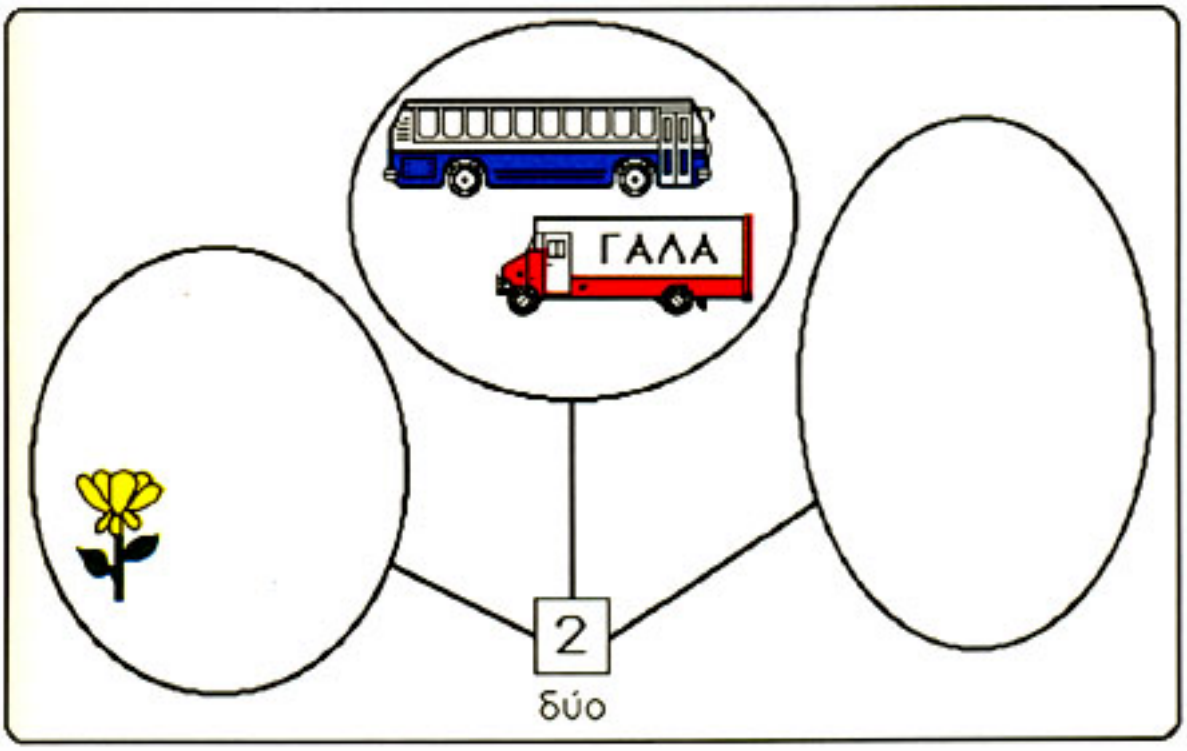

1
ένα

ΓΑΛΑ
2
δύο

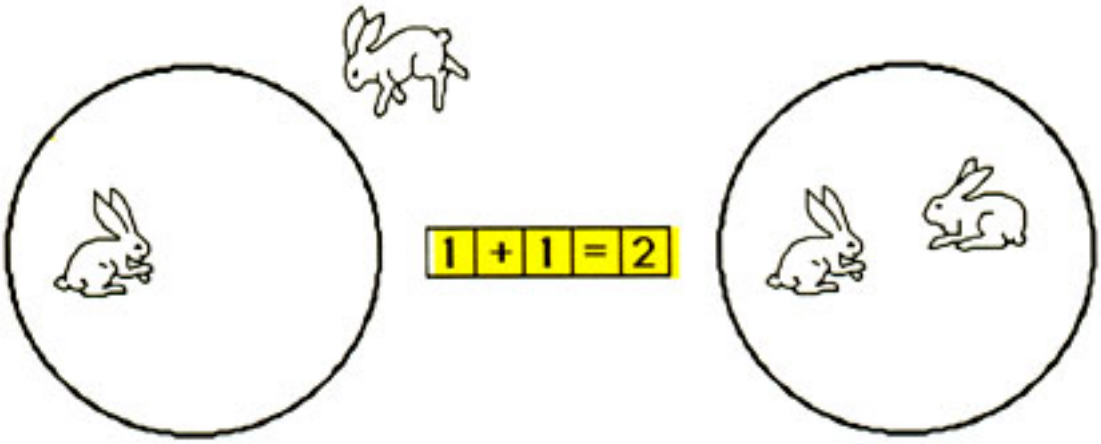

1 + 1 = 2

ένα και ένα ίσον δύο

2 - 1 = 1

δύο πλην ένα ίσον ένα

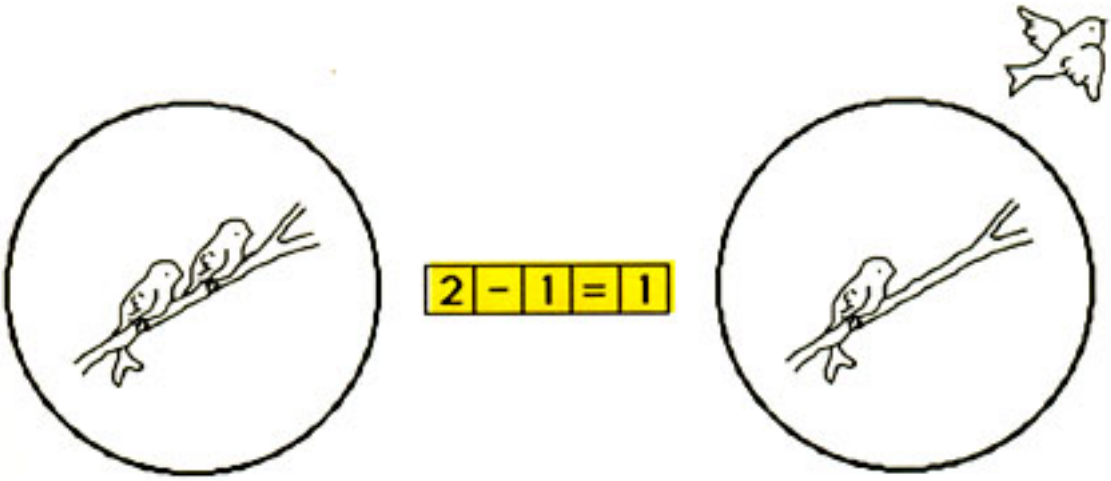

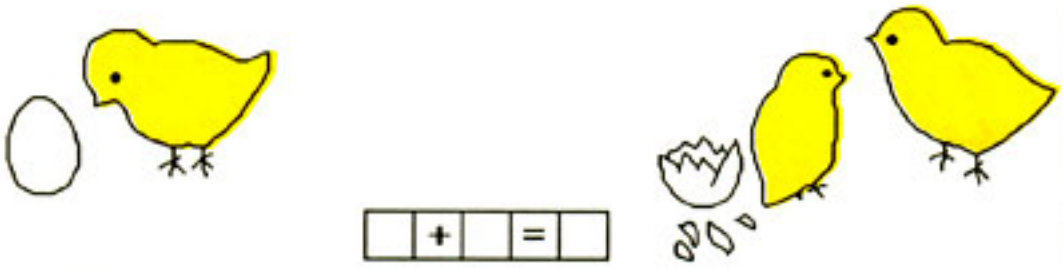

	+		=	

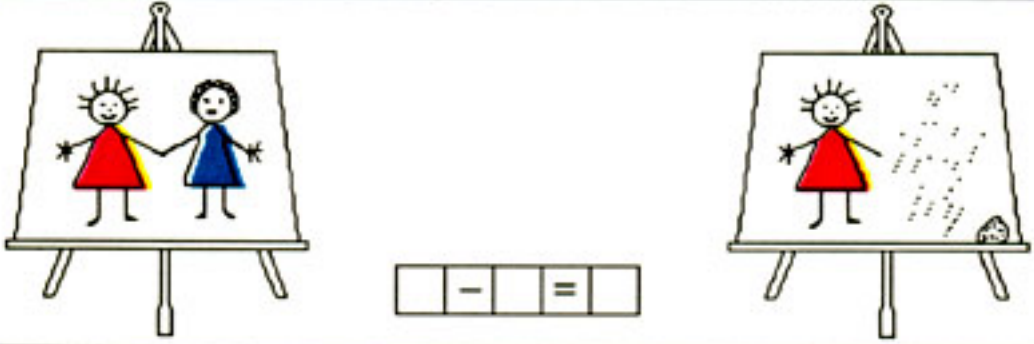

	−		=	

2	−	1	=	1

1	+	1	=	2

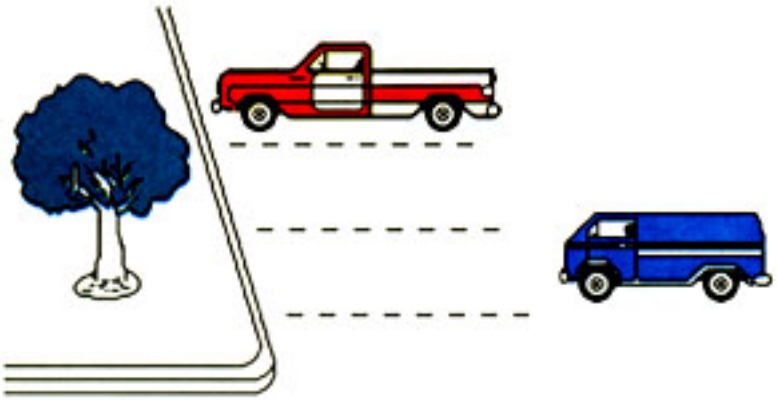

1 + 1 = ☐

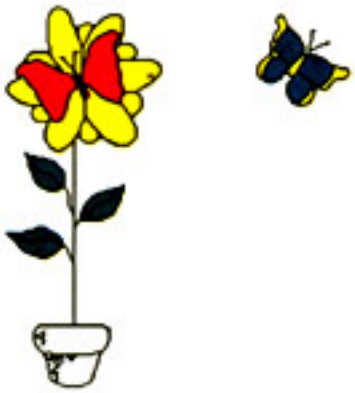

2 − 1 = ☐

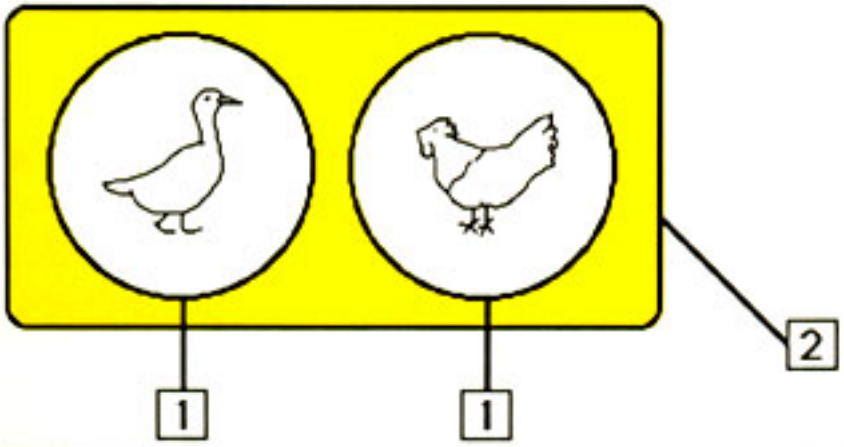

2 = ☐ + ☐

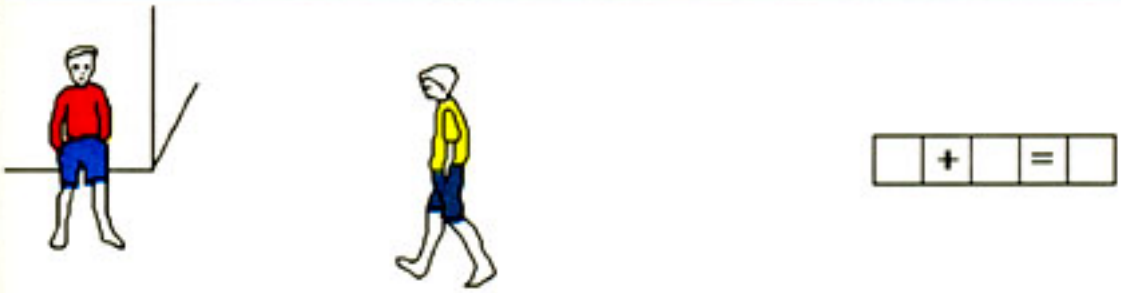

	+		=	

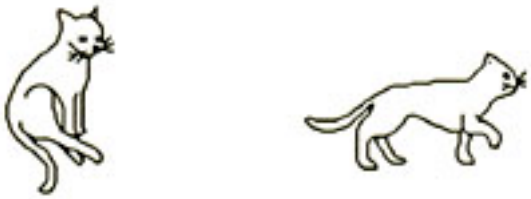

	−		=	

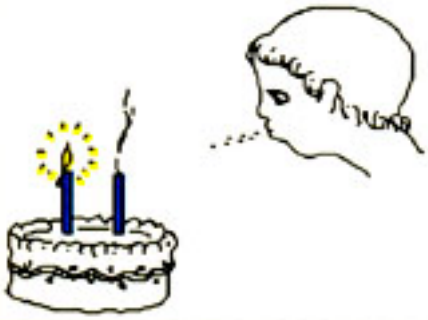

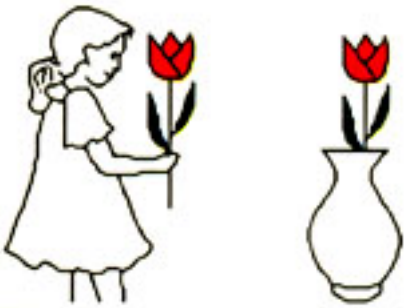

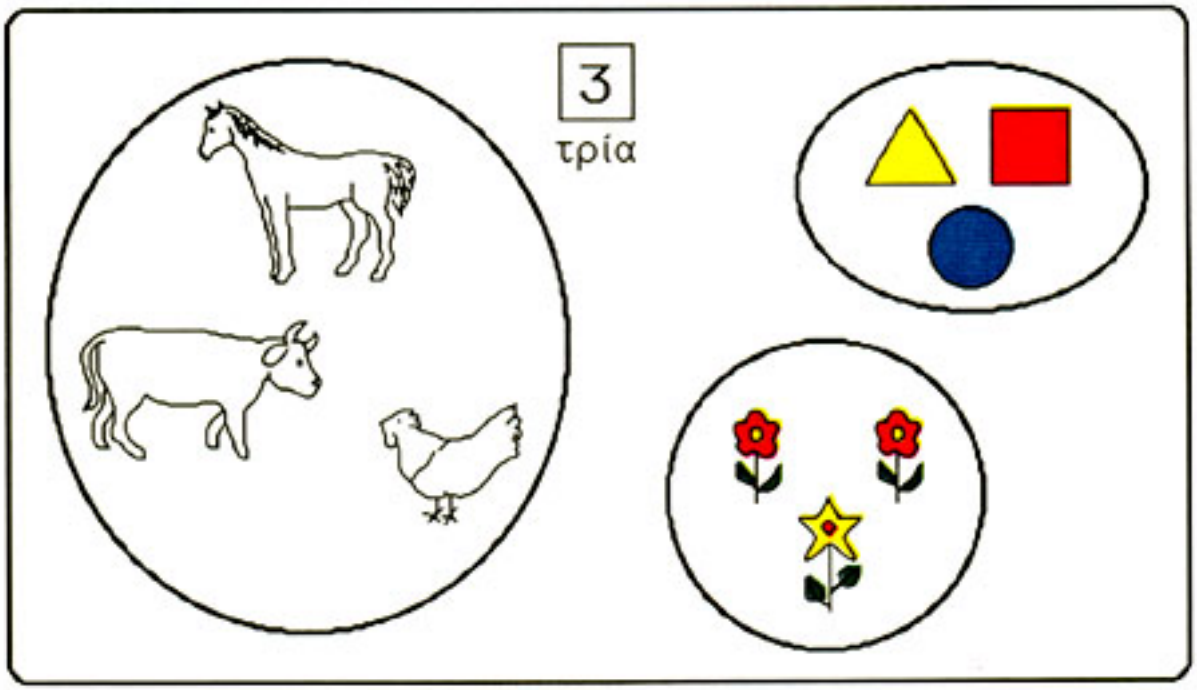
3
τρία

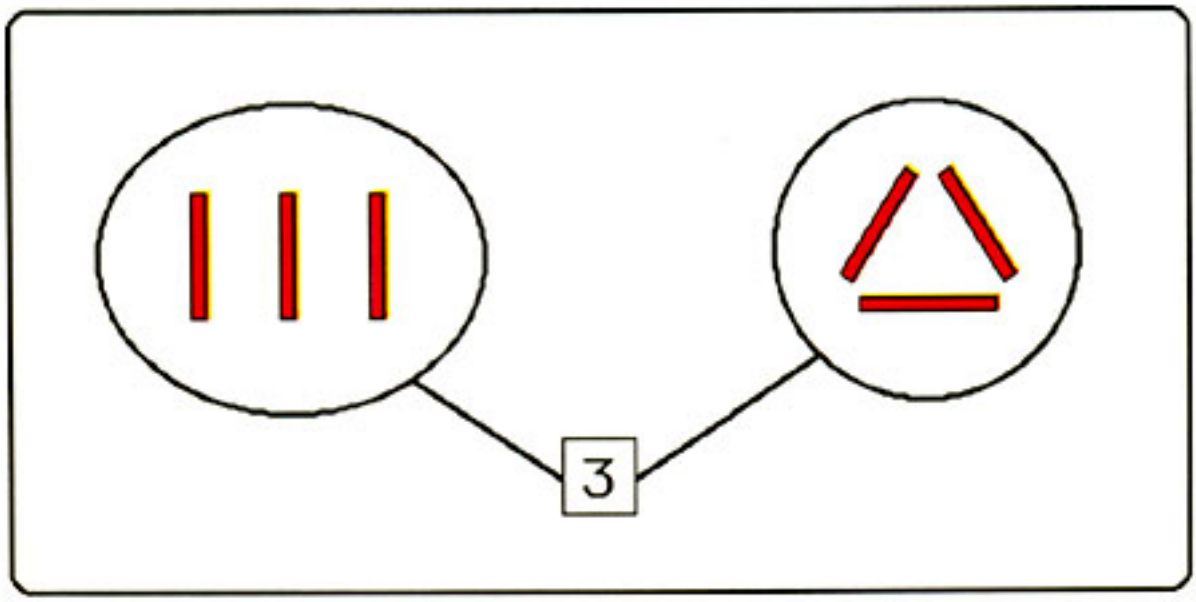
3

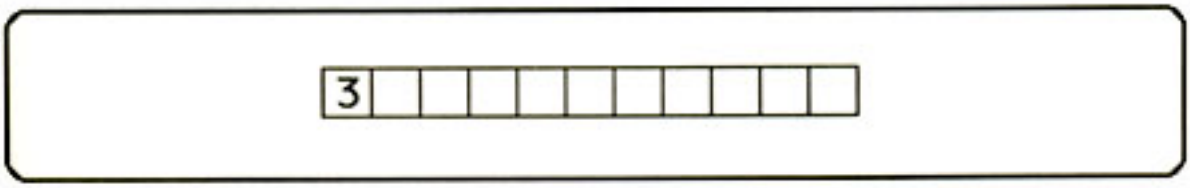
3

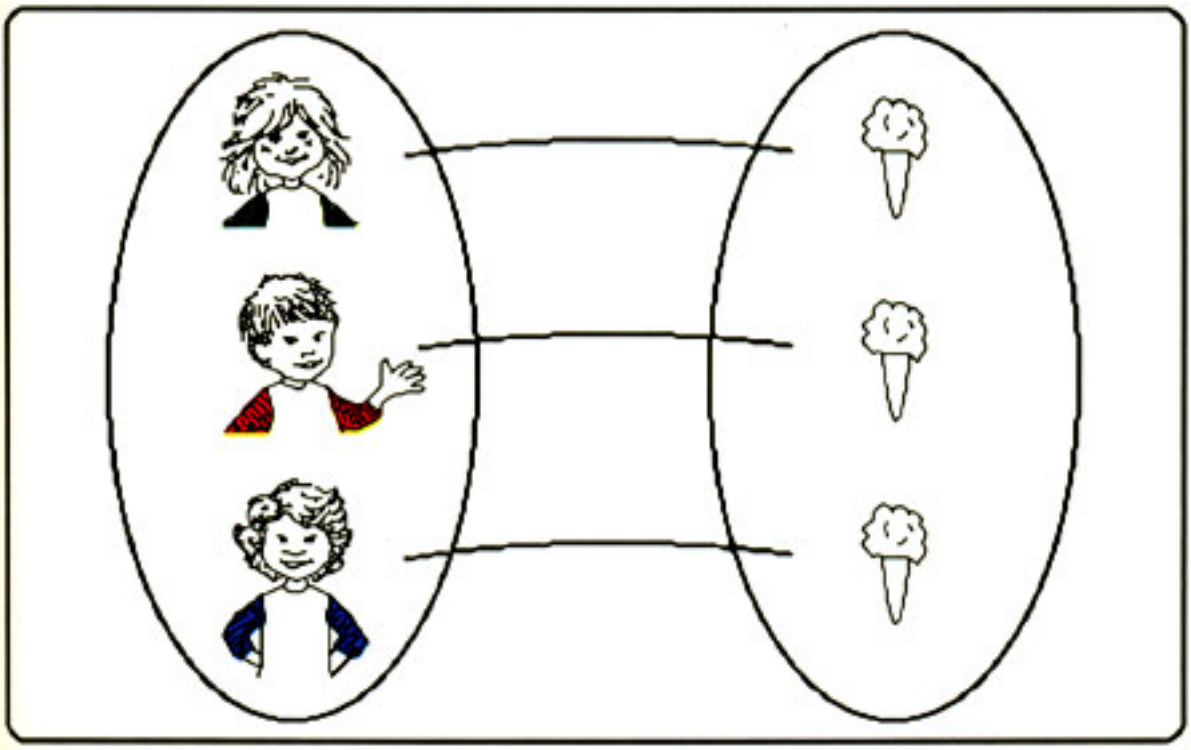

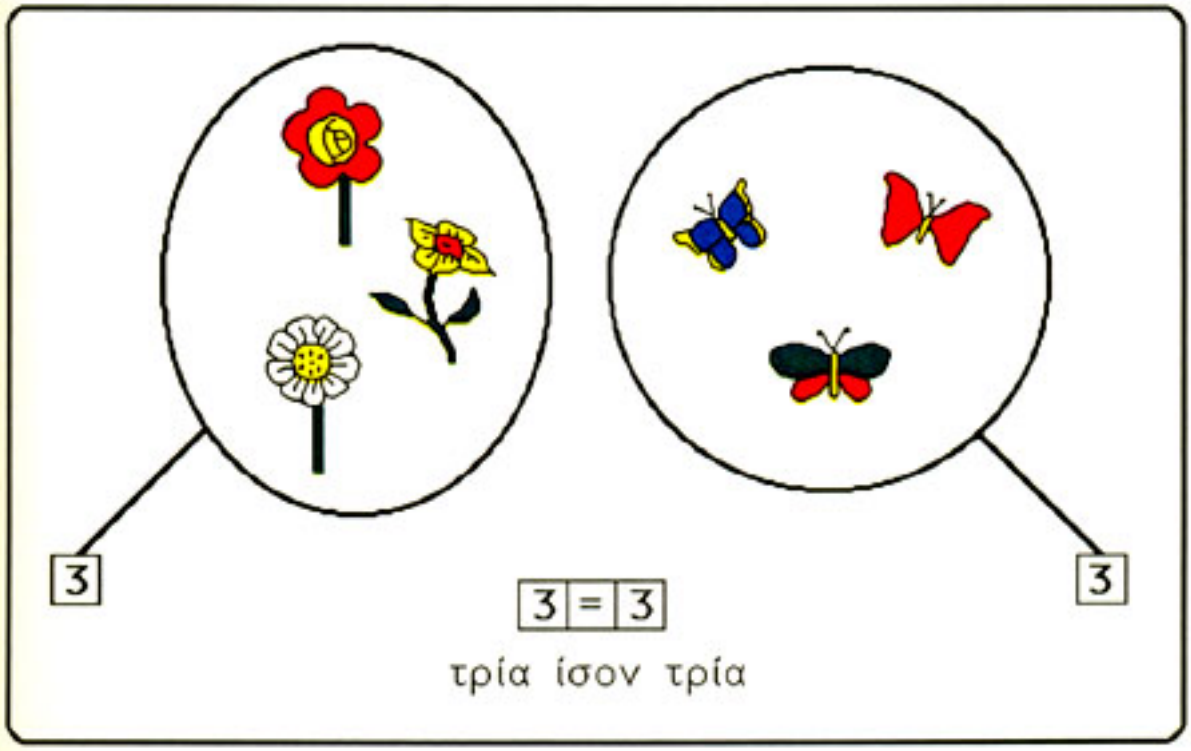

τρία ίσον τρία

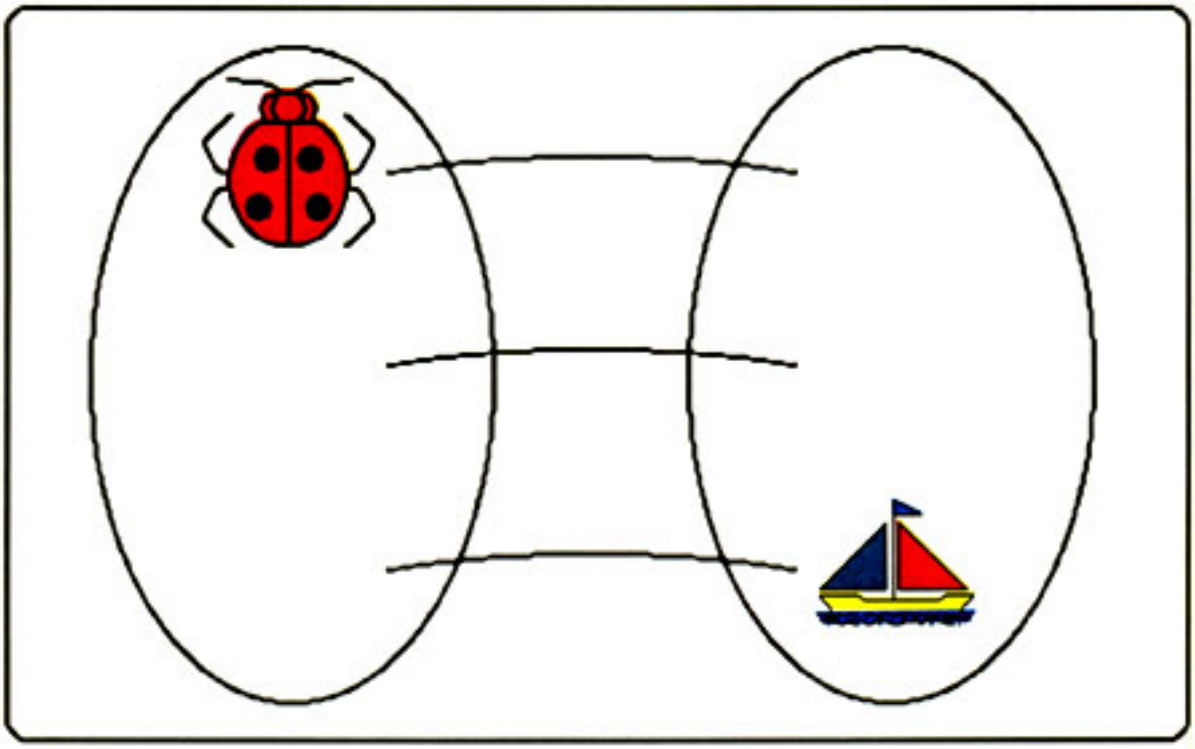

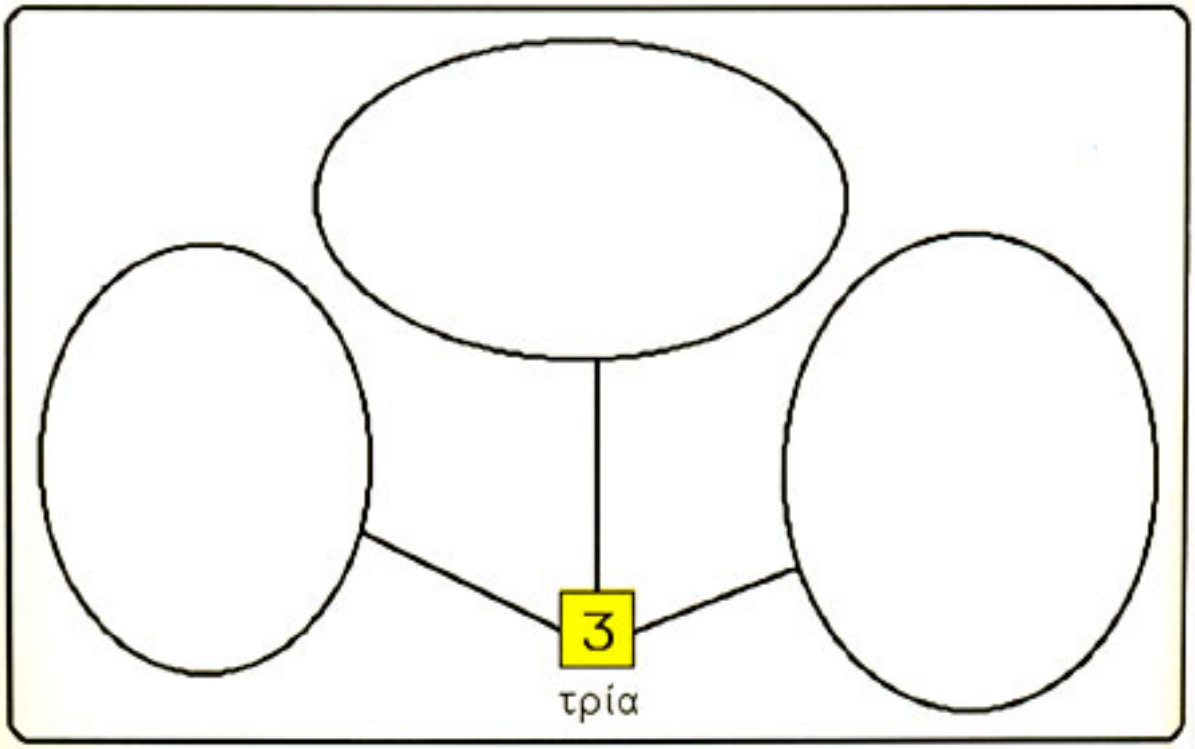
3
τρία

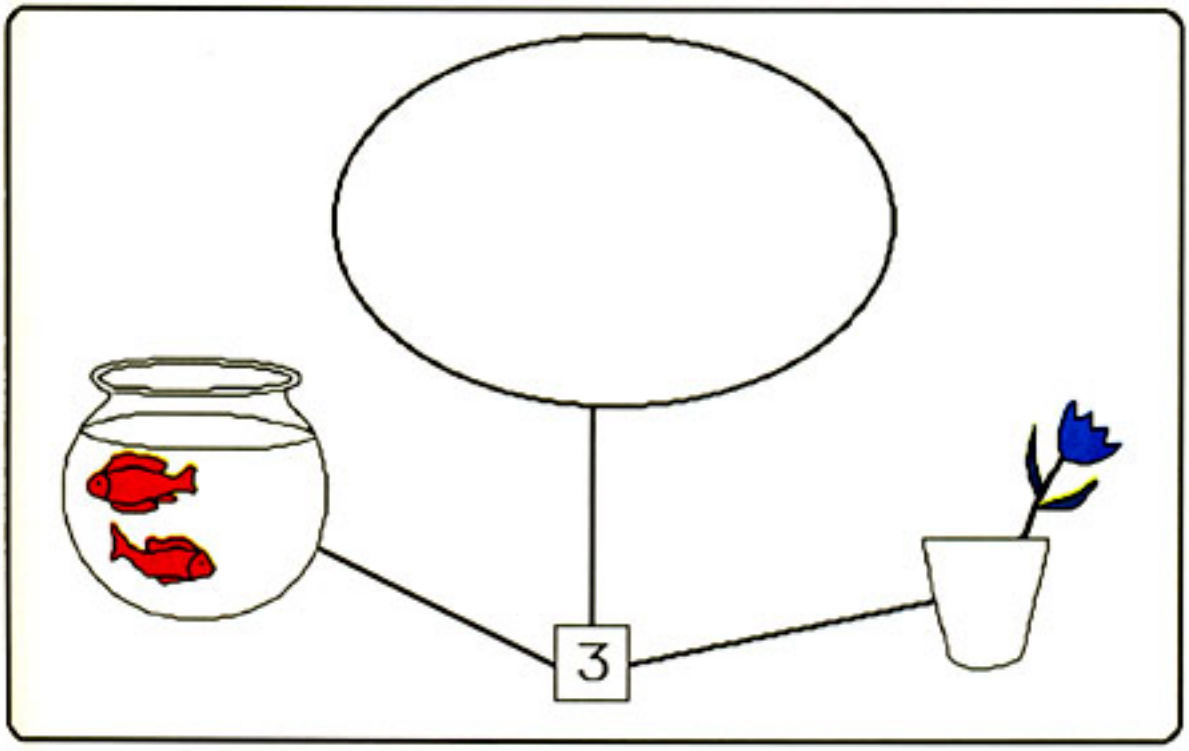
3

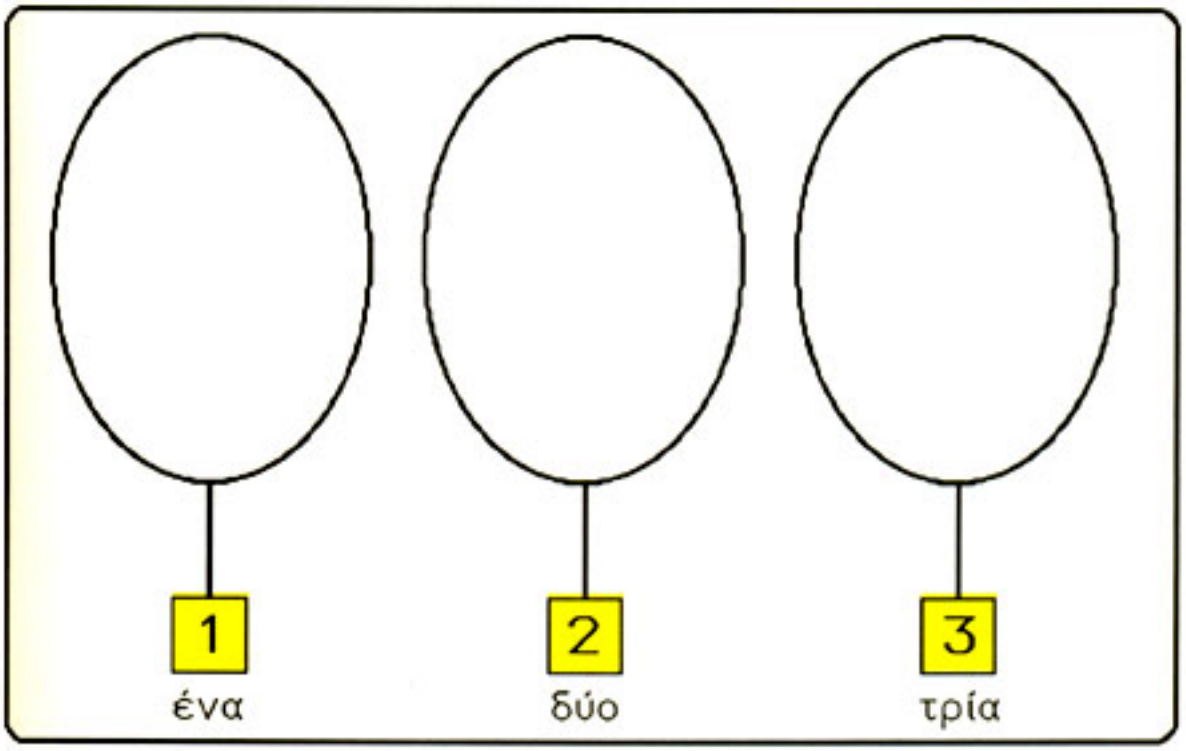
1
ένα
2
δύο
3
τρία

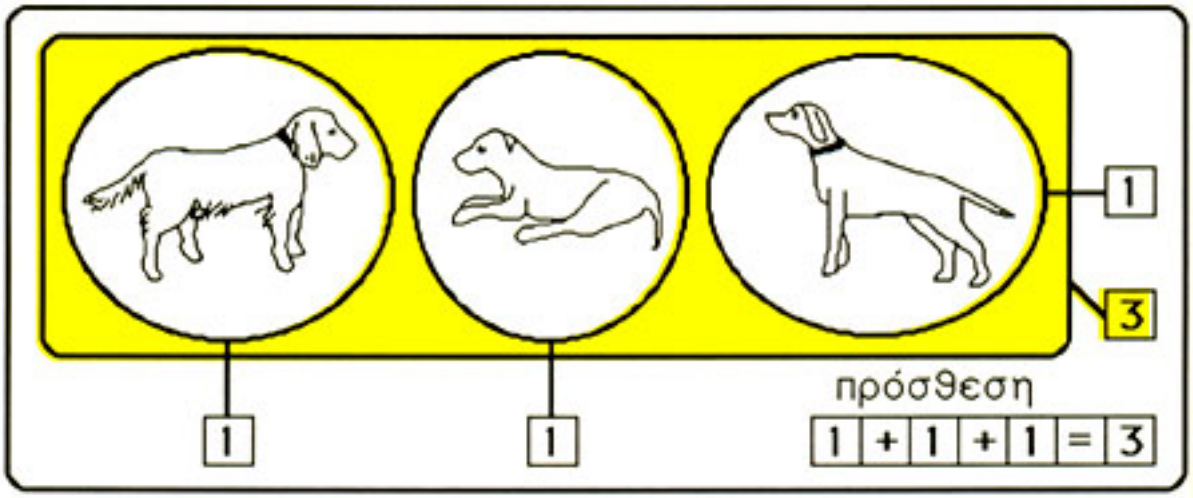
1
3
1
1
πρόσθεση
1 + 1 + 1 = 3

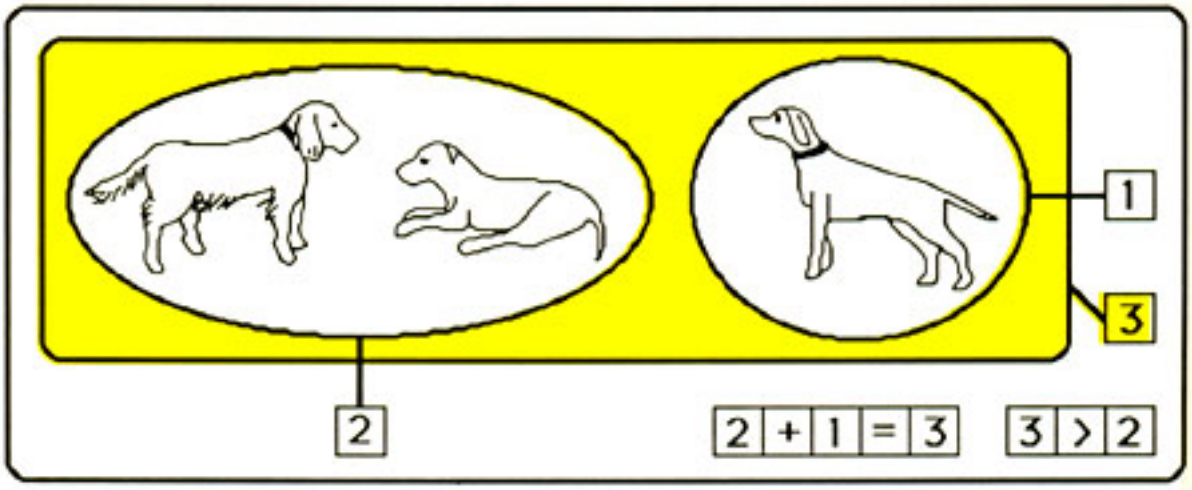
1
3
2
2 + 1 = 3
3 > 2

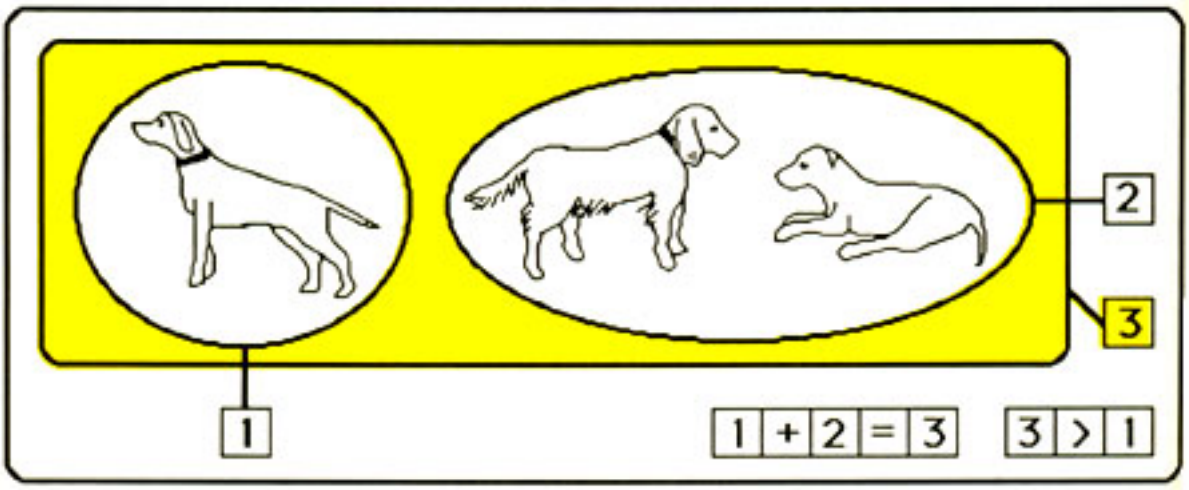
2
3
1
1 + 2 = 3
3 > 1

τρία
ελεφαντάκια

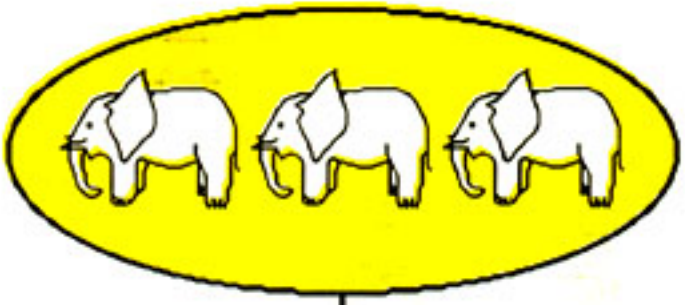

3

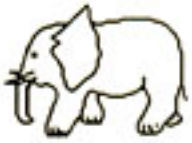

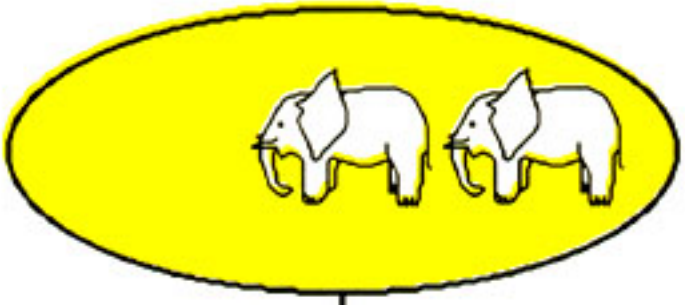

αφαίρεση

3 − 1 = 2 2 < 3

2

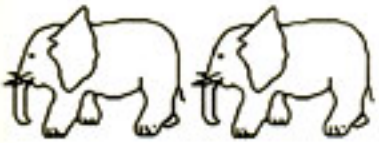

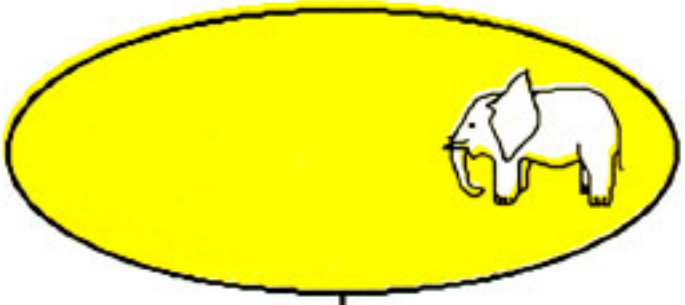

3 − 2 = 1 1 < 3

1

26

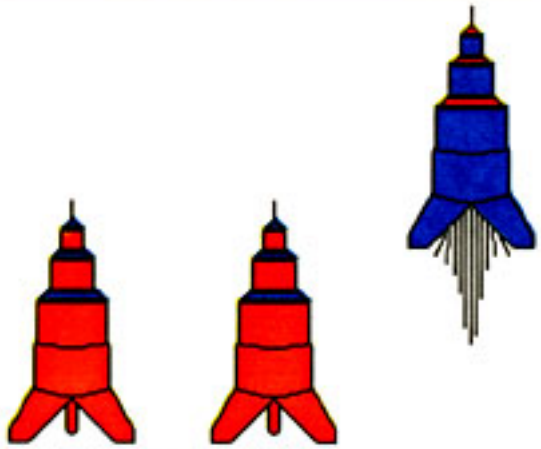

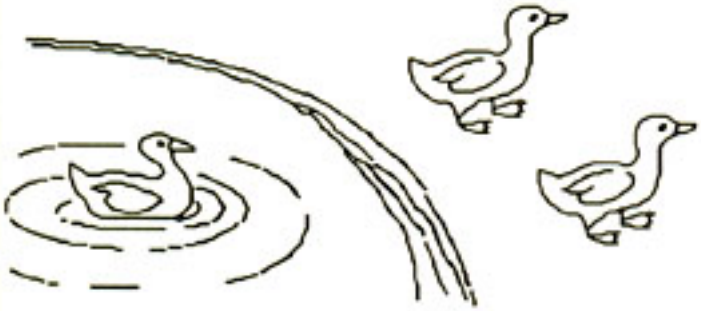

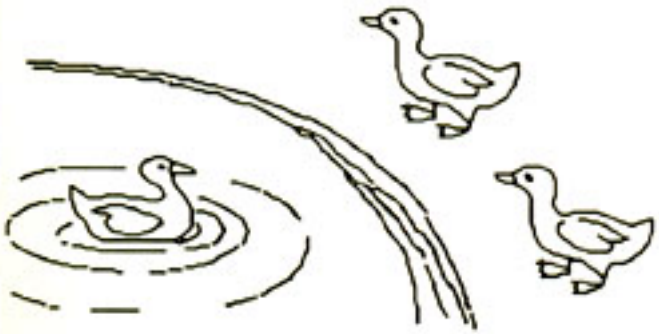

3 - 1 = 2

3 - 2 = 1

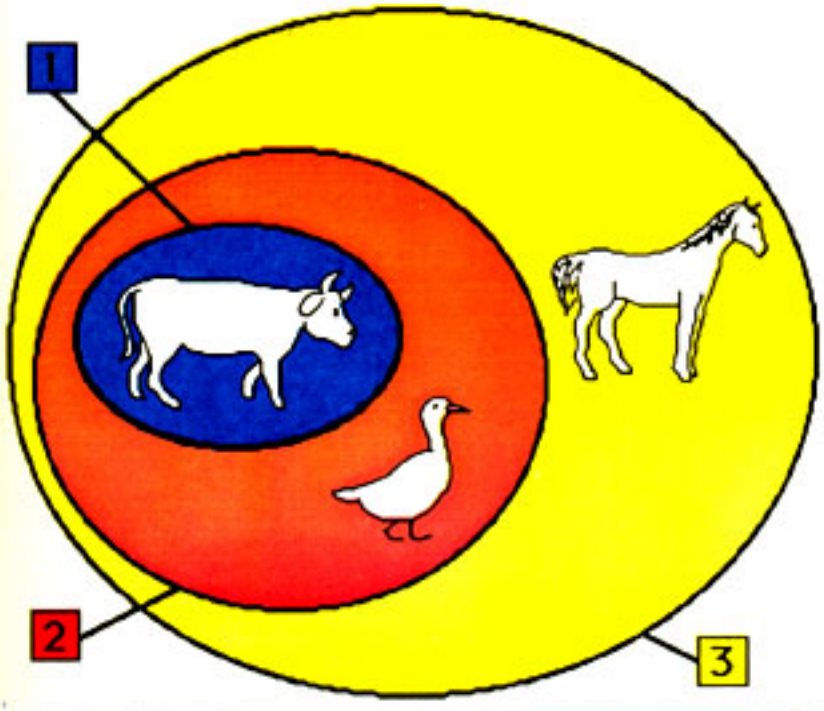

1 + 1 = 2

2 + 1 = 3

3 > 2 > 1

 < <

4

τέσσερα

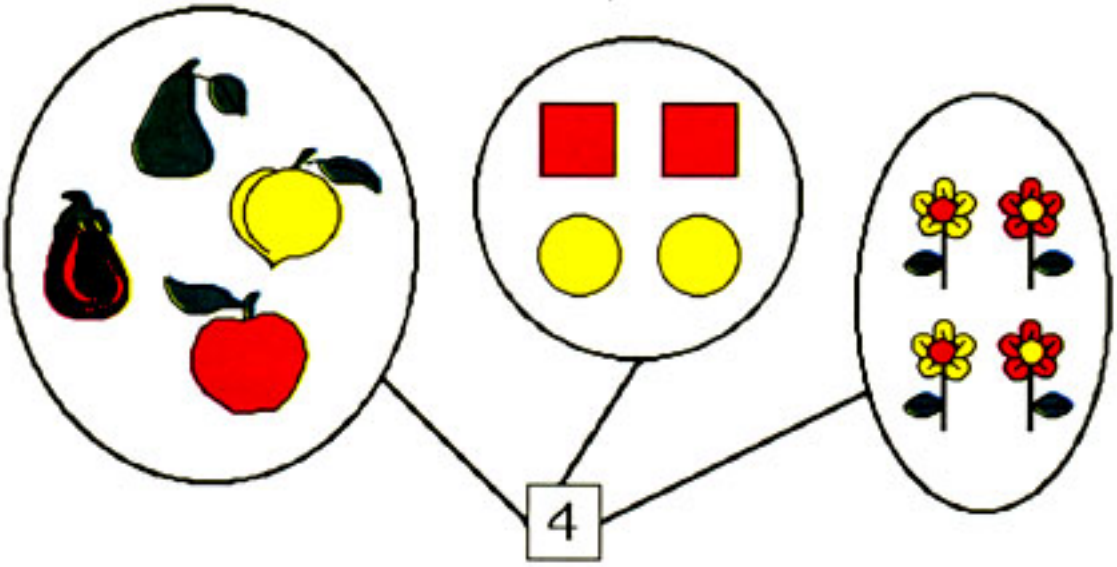

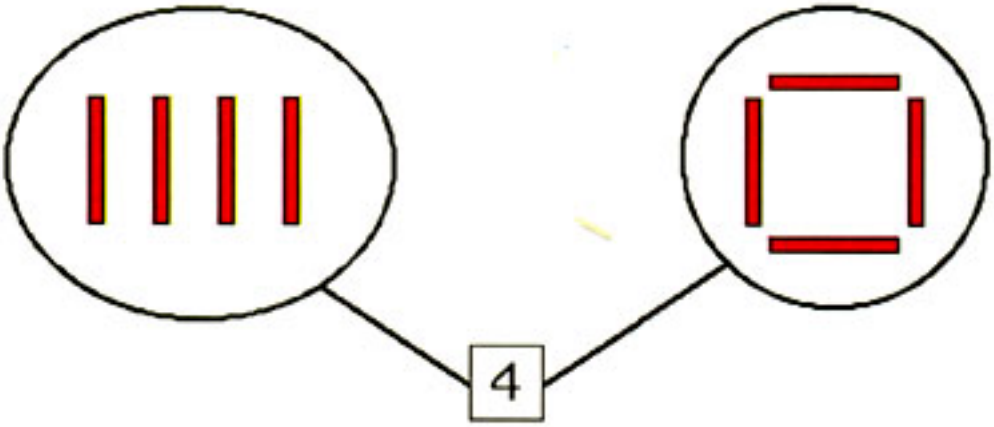

4										

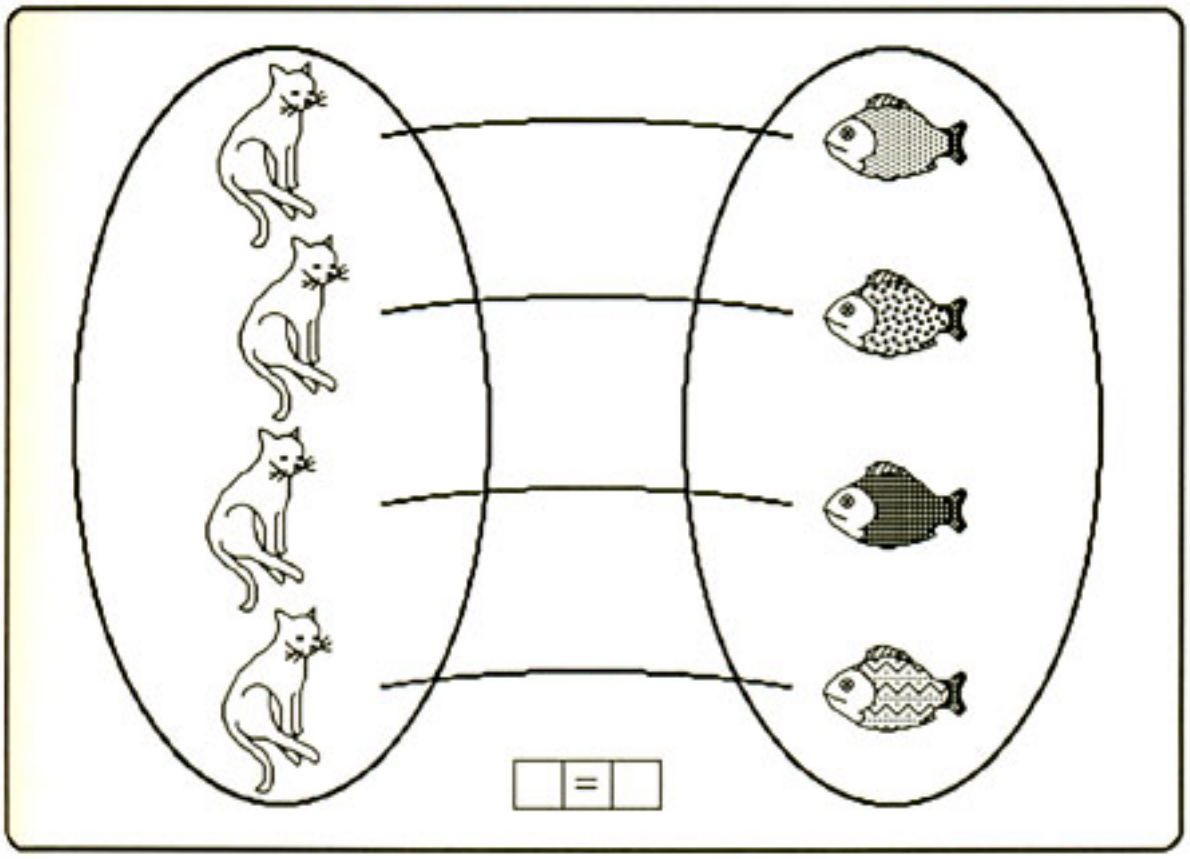
=

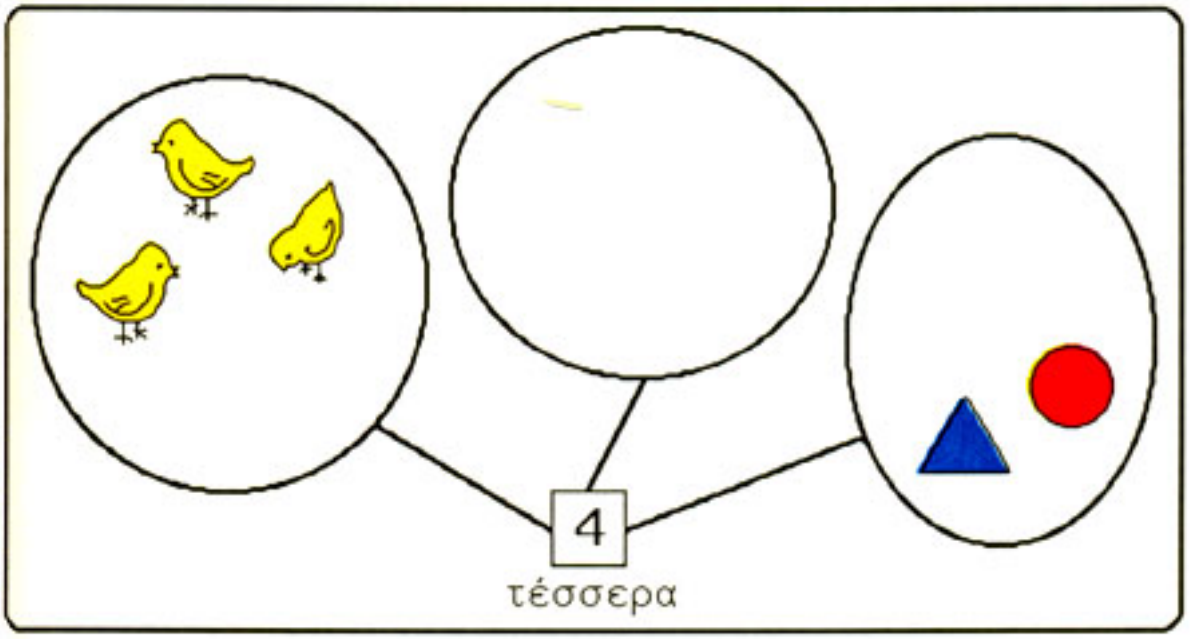
4
τέσσερα

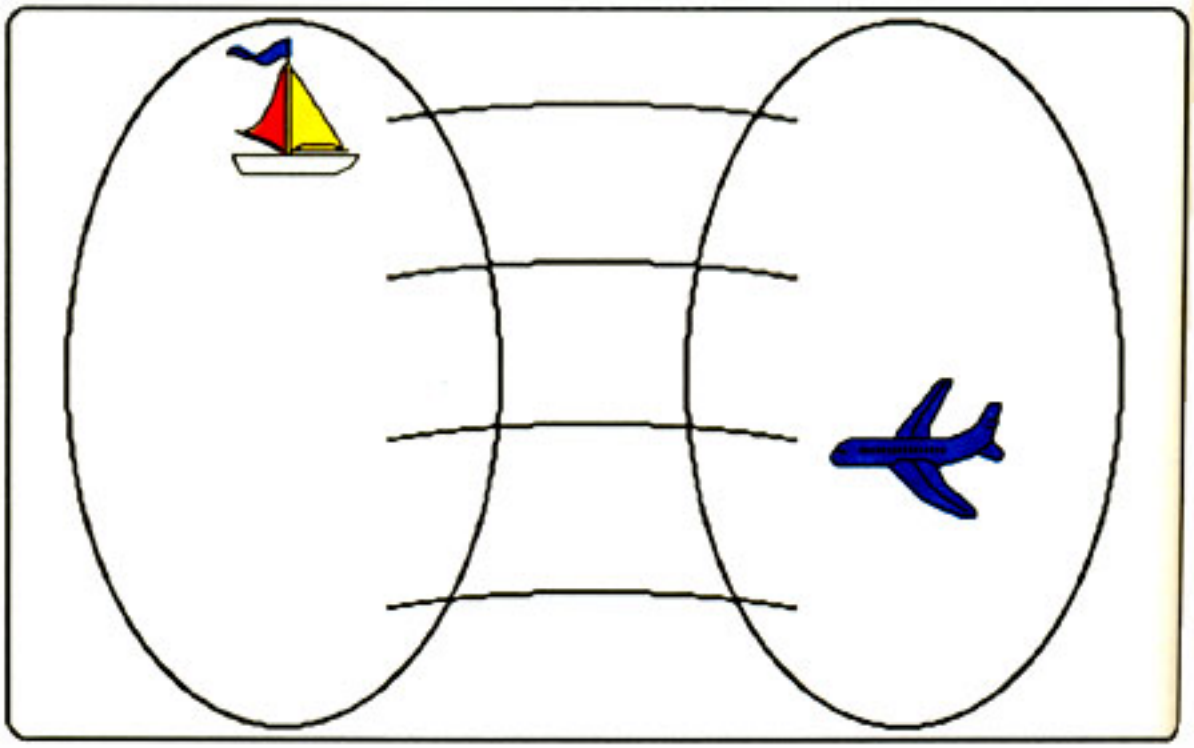

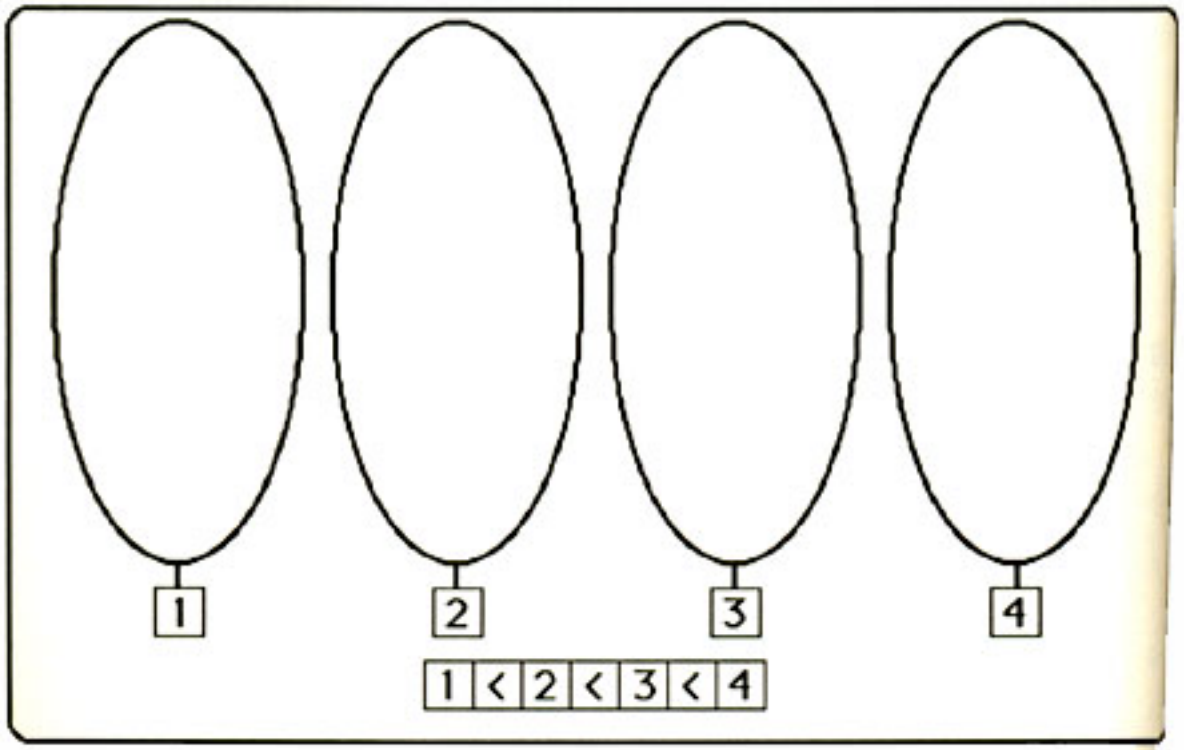
1
2
3
4
1 < 2 < 3 < 4

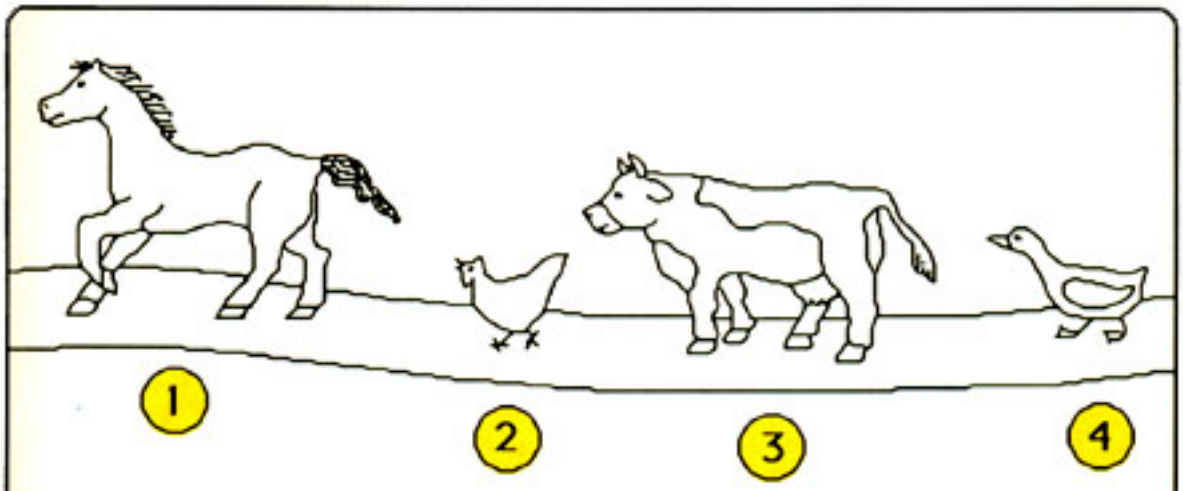

1, 2, 3, 4

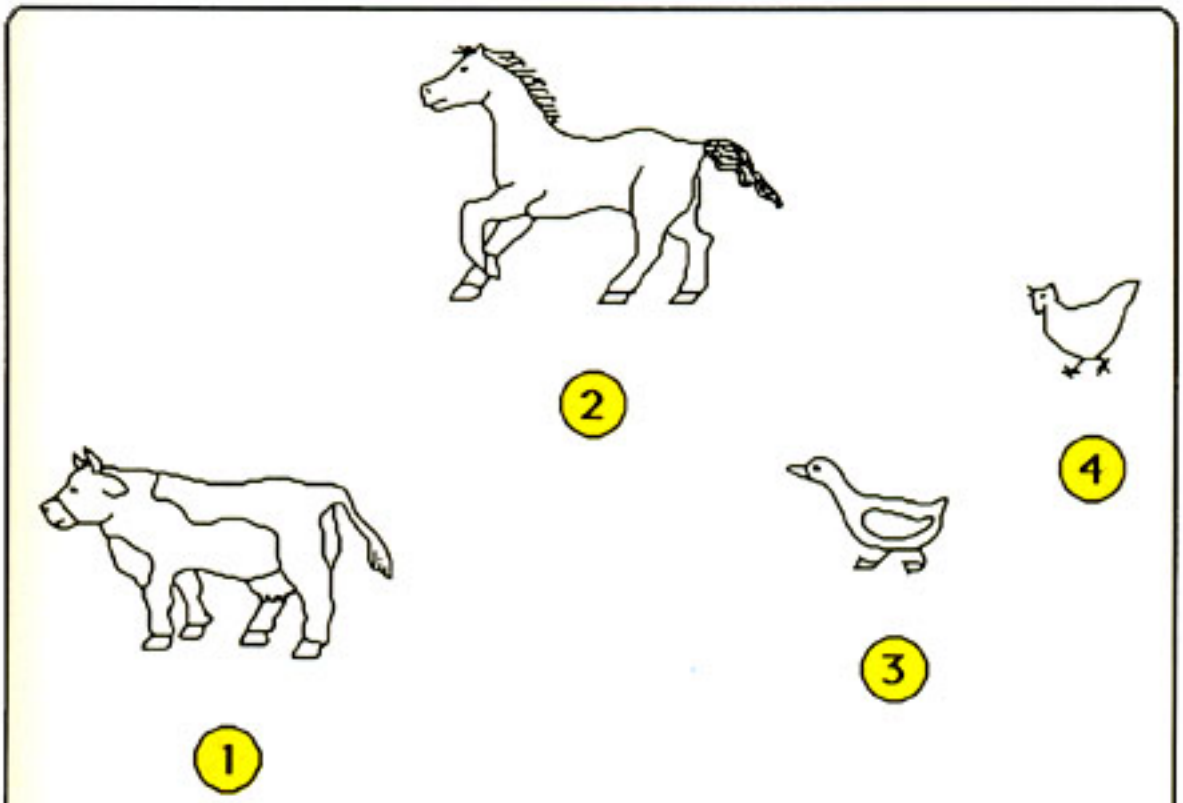

1, 2, 3, 4

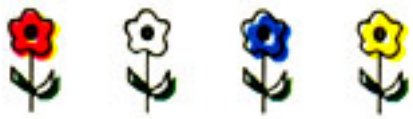

1 + 1 + 1 + 1 = 4

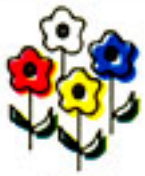

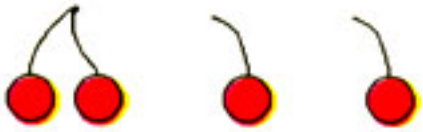

2 + 1 + 1 = 4

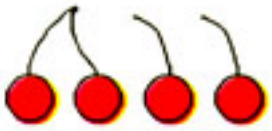

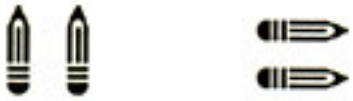

2 + 2 = 4

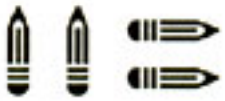

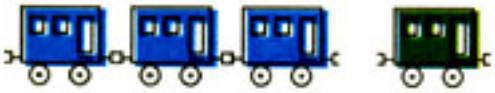

3 + 1 = 4

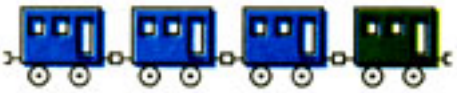

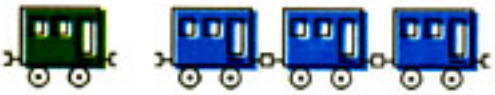

1 + 3 = 4

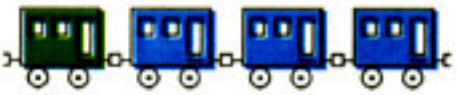

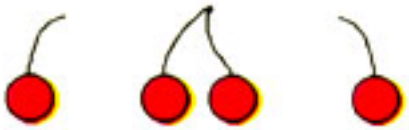

1 + 2 + 1 = 4

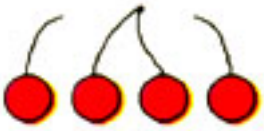

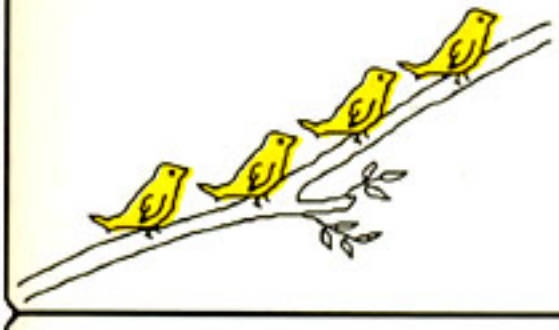

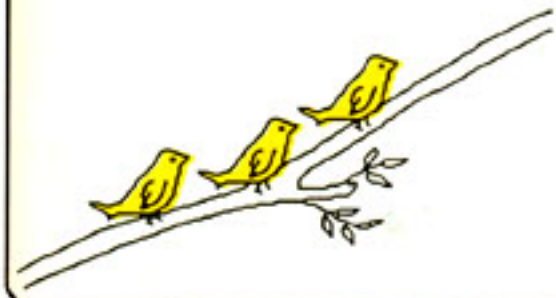

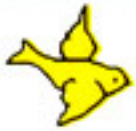

τέσσερα πουλάκια
κάθονται στο κλαδί

έφυγε ένα
έμειναν τρία

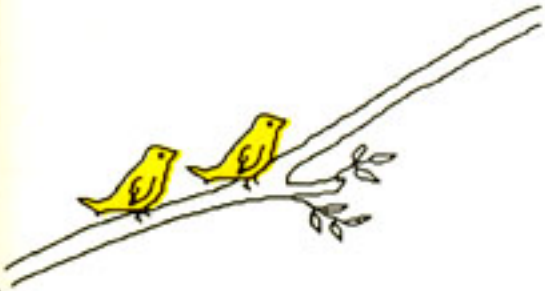

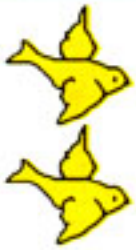

4	−	1	=	3

έφυγαν δύο
έμειναν δύο

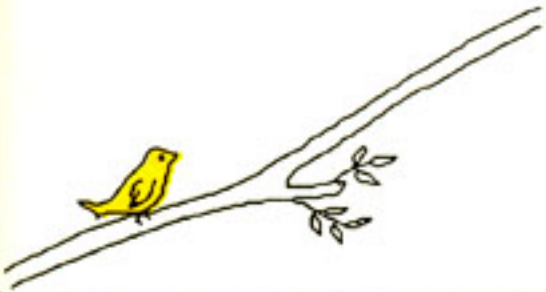

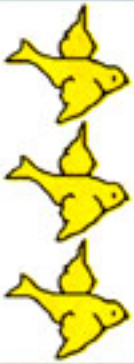

4	−	2	=	2

έφυγαν τρία
έμεινε ένα

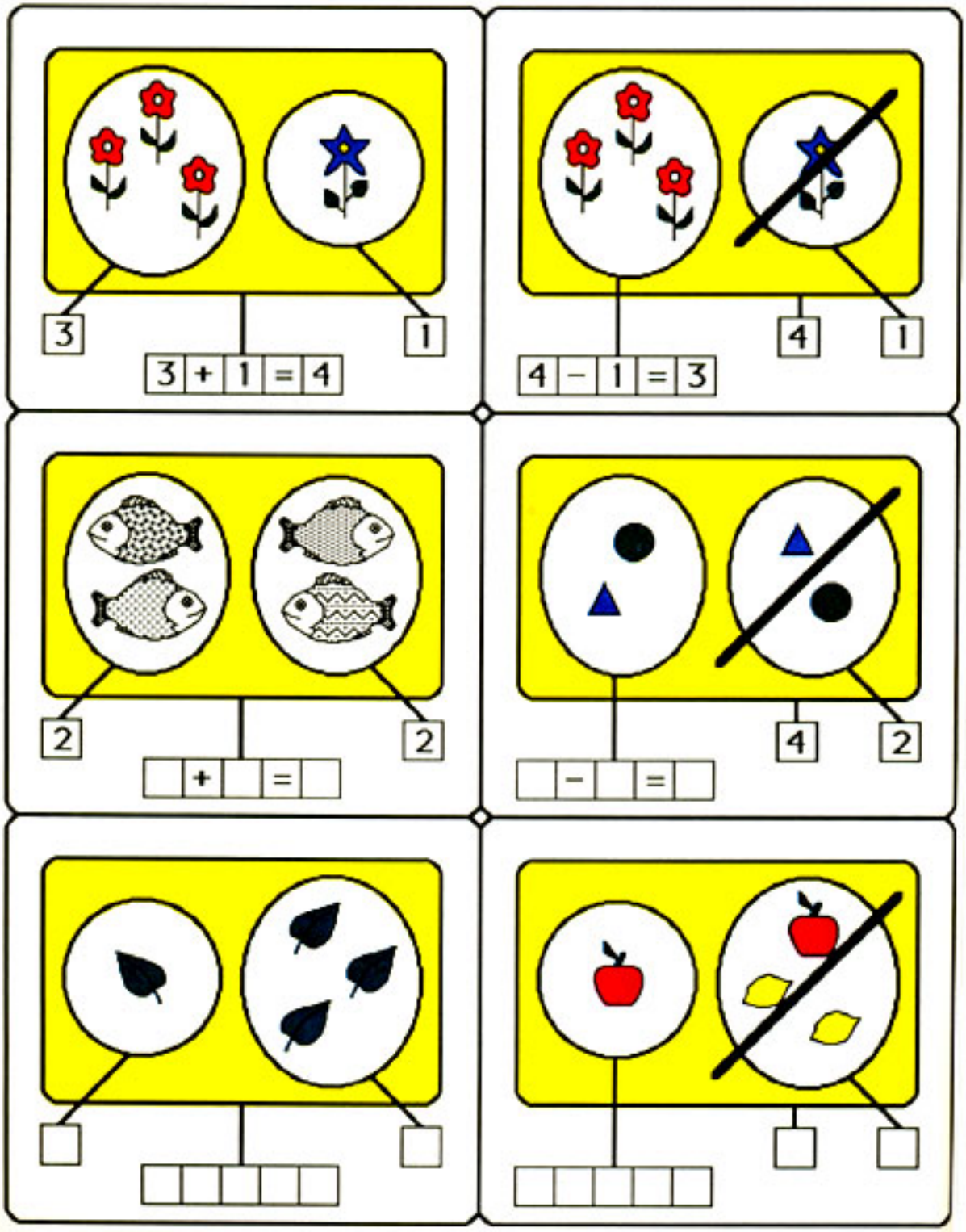

4	−	3	=	1

3
1
3 + 1 = 4
4
1
4 − 1 = 3
2
2
+ =
4
2
− =

1 —+2→ 3

3 —+1→ 4

2 —−1→ 1

2 1 3 —+1→ 3 2 4

2 —+2→ ☐

4 —−1→ ☐

3 —−2→ ☐

4 2 3 —−1→ ☐

2 —+1→ ☐

4 —→ 2

☐ —+3→ 4

3 1 2 —→ 4 2 3

Χρωμάτισε τους βόλους

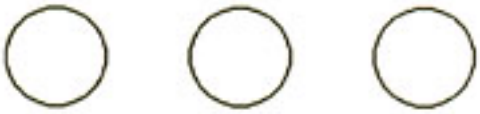

μπλε

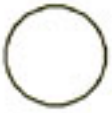

κίτρινο

Πόσους μπλε βόλους έχεις;

– Έχω ☐ _____ _____

Πόσους κίτρινους βόλους έχεις;

– Έχω ☐ _____ _____

Πόσοι είναι όλοι οι βόλοι;

☐ + ☐ = ☐

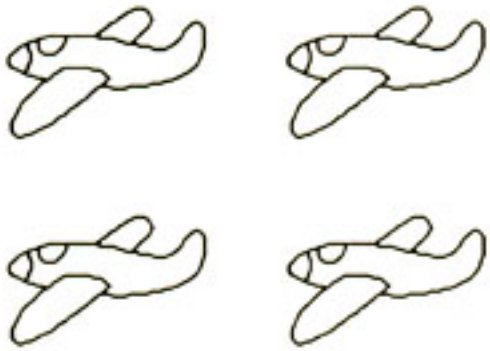

Χρωμάτισε τα αεροπλάνα

κόκκινα

πράσινα

Πόσα κόκκινα αεροπλάνα έχεις;

- Έχω ☐ _____ _____

Πόσα πράσινα αεροπλάνα έχεις;

- Έχω ☐ _____ _____

Πόσα είναι όλα τα αεροπλάνα;

☐ + ☐ = ☐

Χρωμάτισε τα ποτήρια

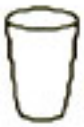

μπλε

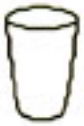

κόκκινο

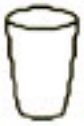

κίτρινο

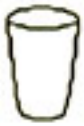

πράσινο

Πόσα ποτήρια έχεις;

	+		+		+		=		

5

πέντε

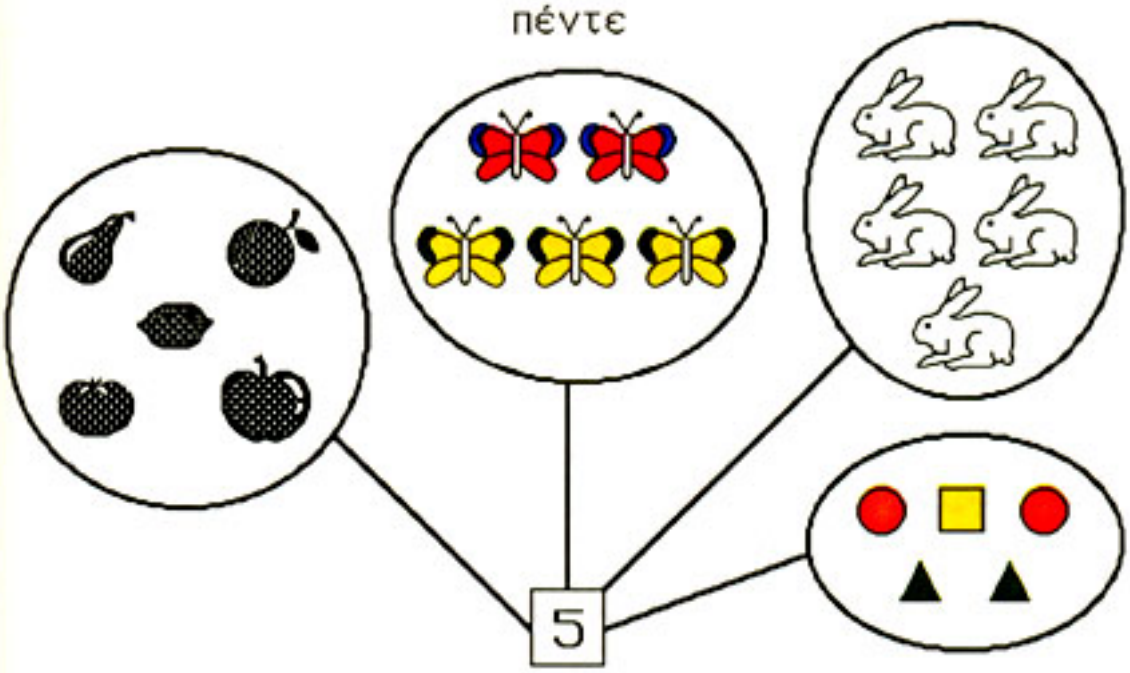

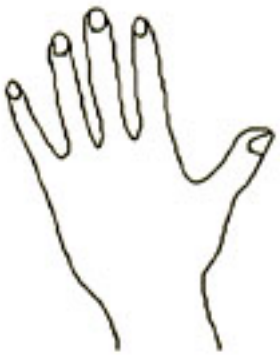

ένα χέρι έχει πέντε δάχτυλα

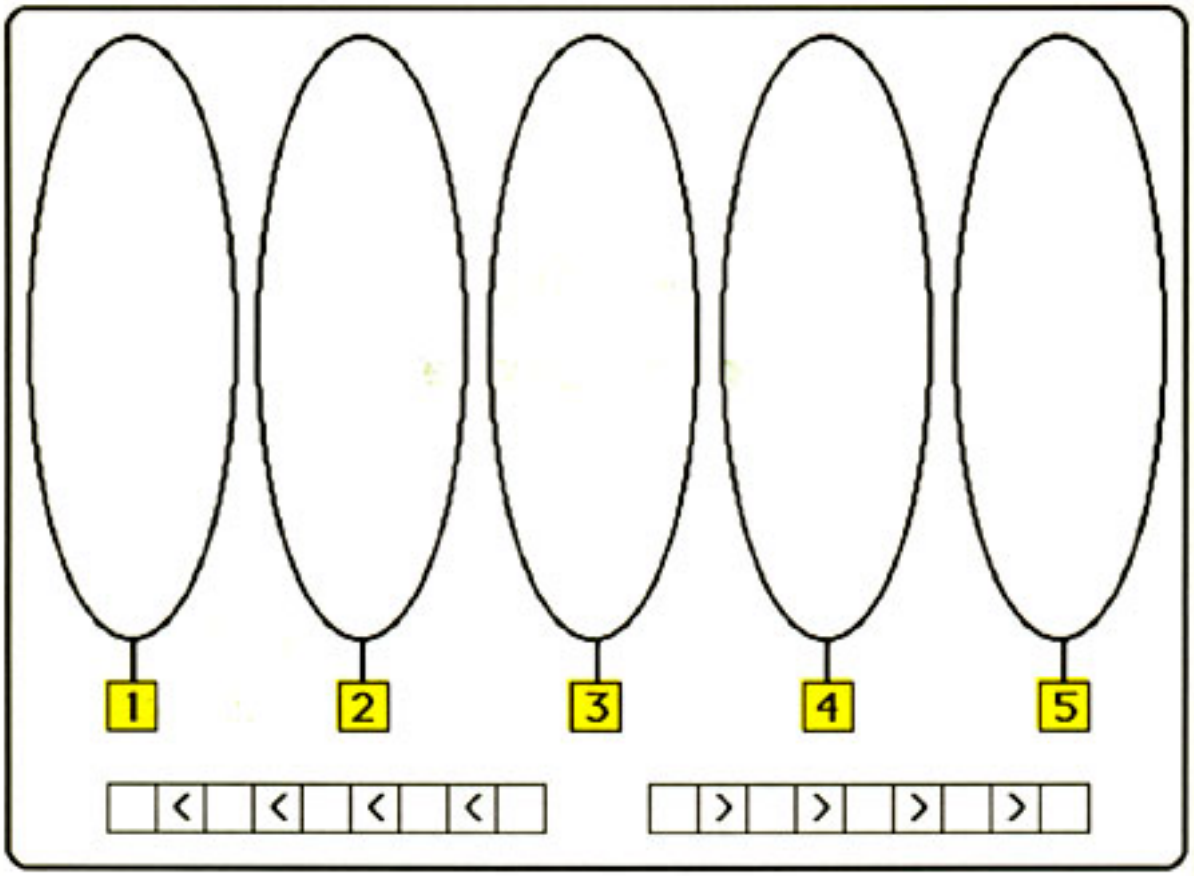

5										

1
2
3
4
5

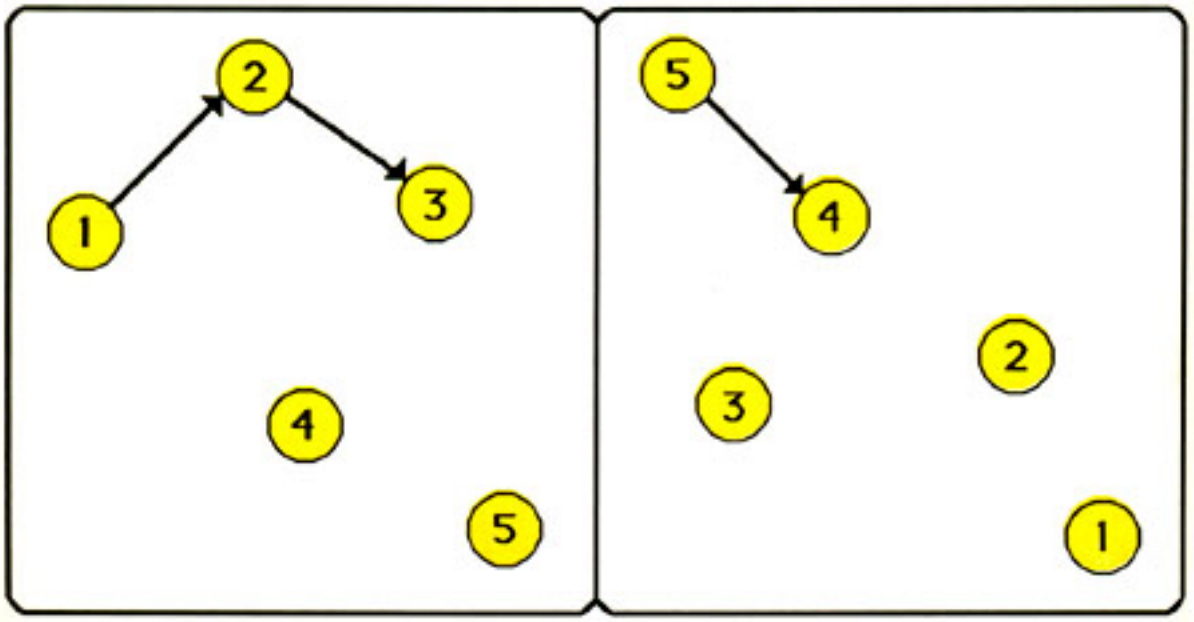
2
1
3
4
5
5
4
2
3
1

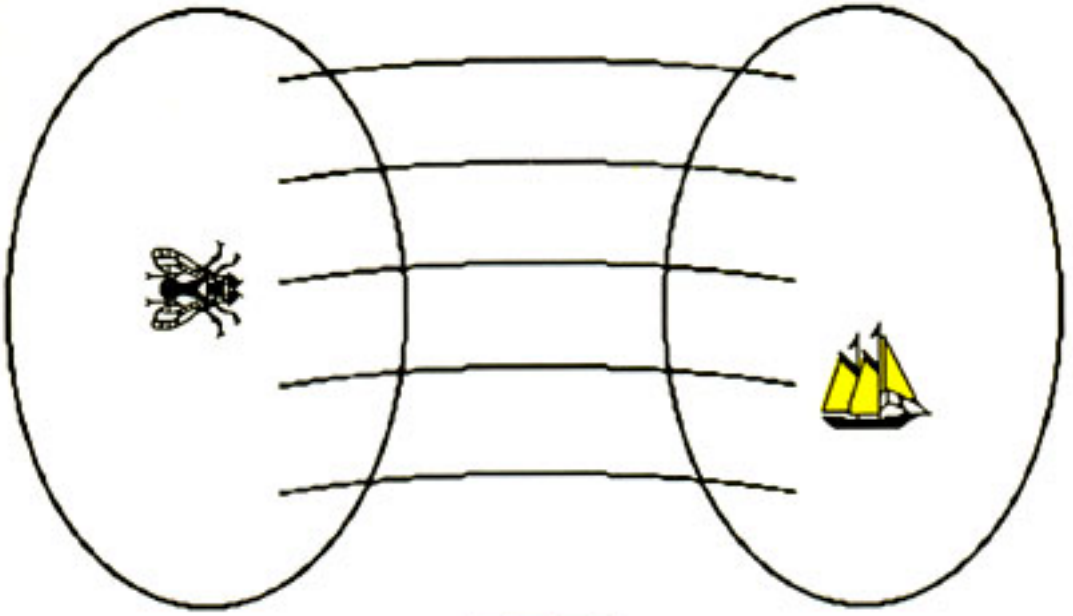

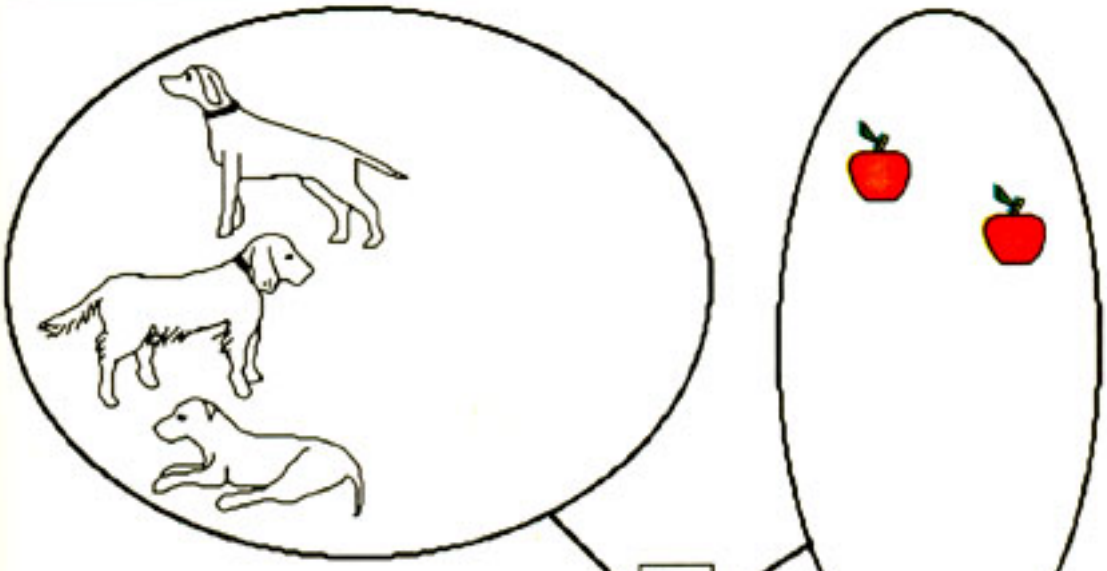
5
πέντε

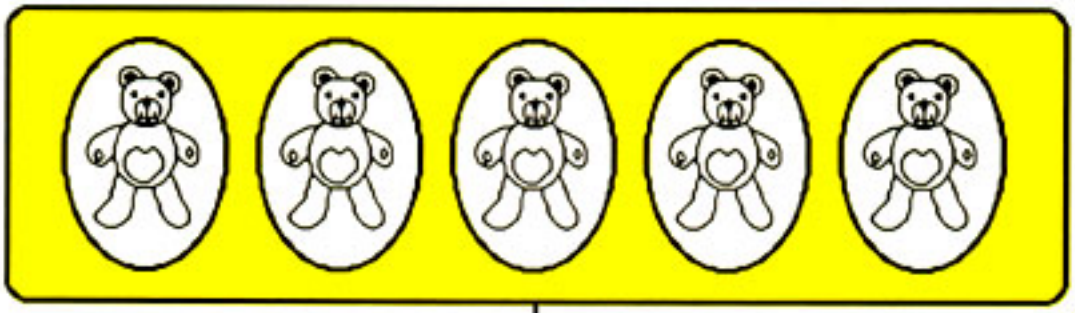

1 + 1 + 1 + 1 + 1 = 5

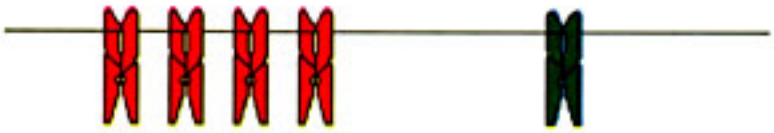

4 + 1 = 5
5 - 1 = 4

5 > 4

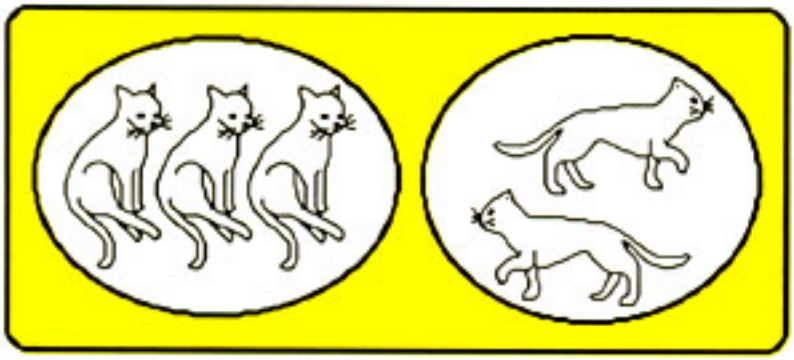

3 + 2 = 5
5 - 2 = 3

5 > 3

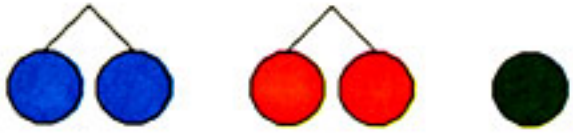

2 + 2 + 1 = 5
5 - 2 - 2 = 1
5 - 2 - 1 = 2

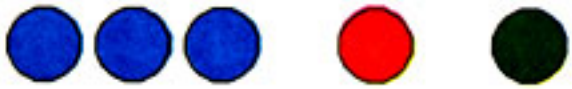

3 + 1 + 1 = 5
5 - 3 - 1 = 1
5 - 1 - 1 = 3

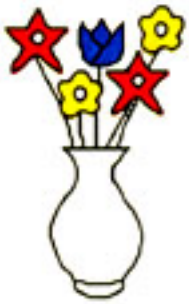

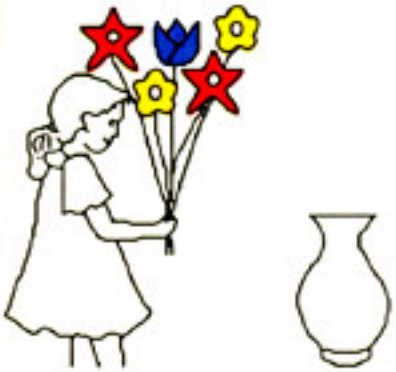

0

μηδέν

στο βάζο ήταν
πέντε λουλούδια

η Άννα τα πήρε όλα

έτσι στο βάζο
δεν έμεινε
κανένα λουλούδι

5 − 5 = 0

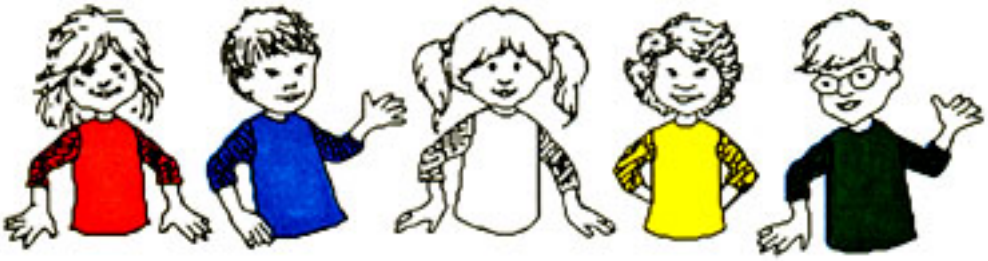

πέντε παιδιά παίζουν

αν δεν έρθει κανένα άλλο
θα είναι πάλι πέντε

5 + 0 = 5

αν δεν φύγει κανένα
θα μείνουν πάλι πέντε

5 − 0 = 5

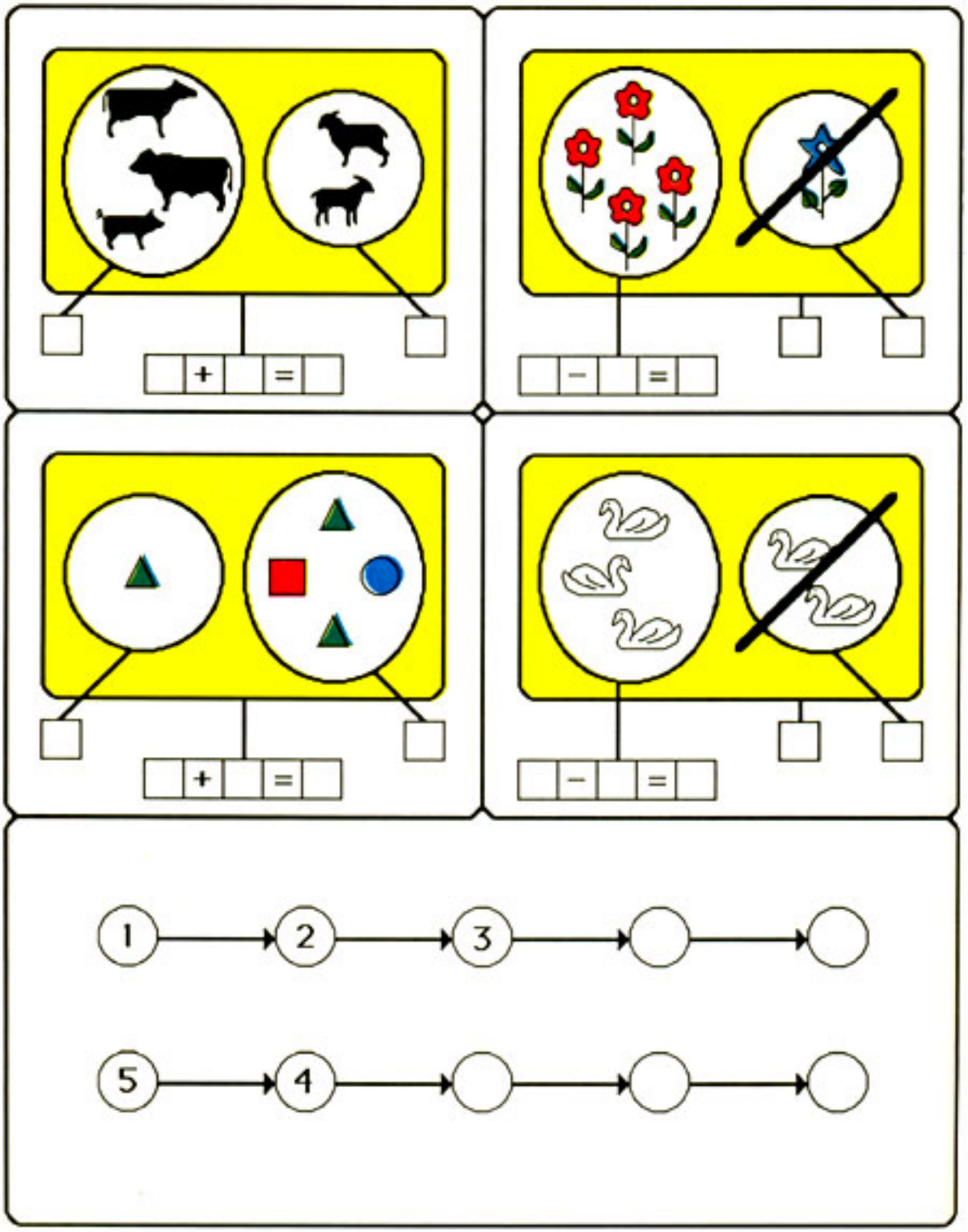
+ =
− =
+ =
− =
1 2 3
5 4

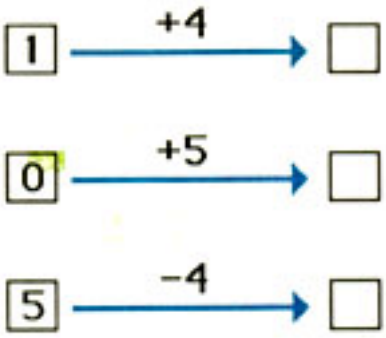
1
+4
0
+5
5
−4

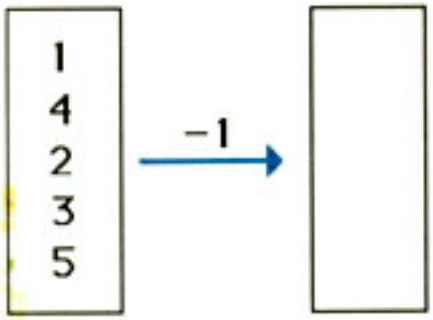
1
4
2
3
5
−1

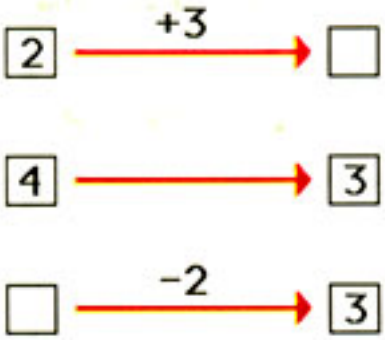

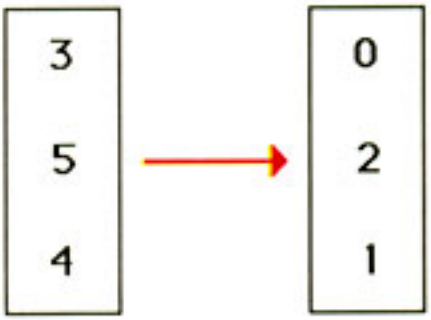

2
+3
4
3
−2
3

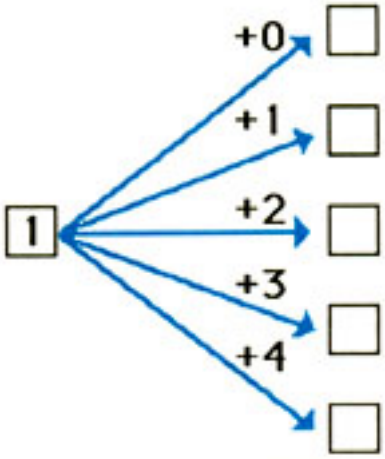

3
5
4
0
2
1

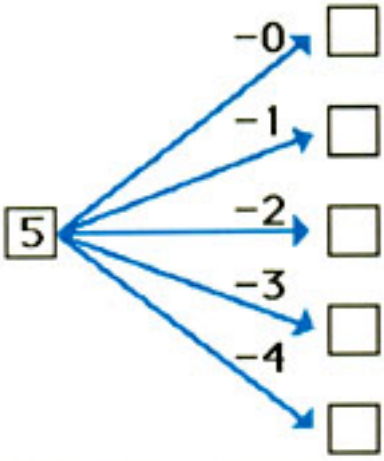

1
+0
+1
+2
+3
+4

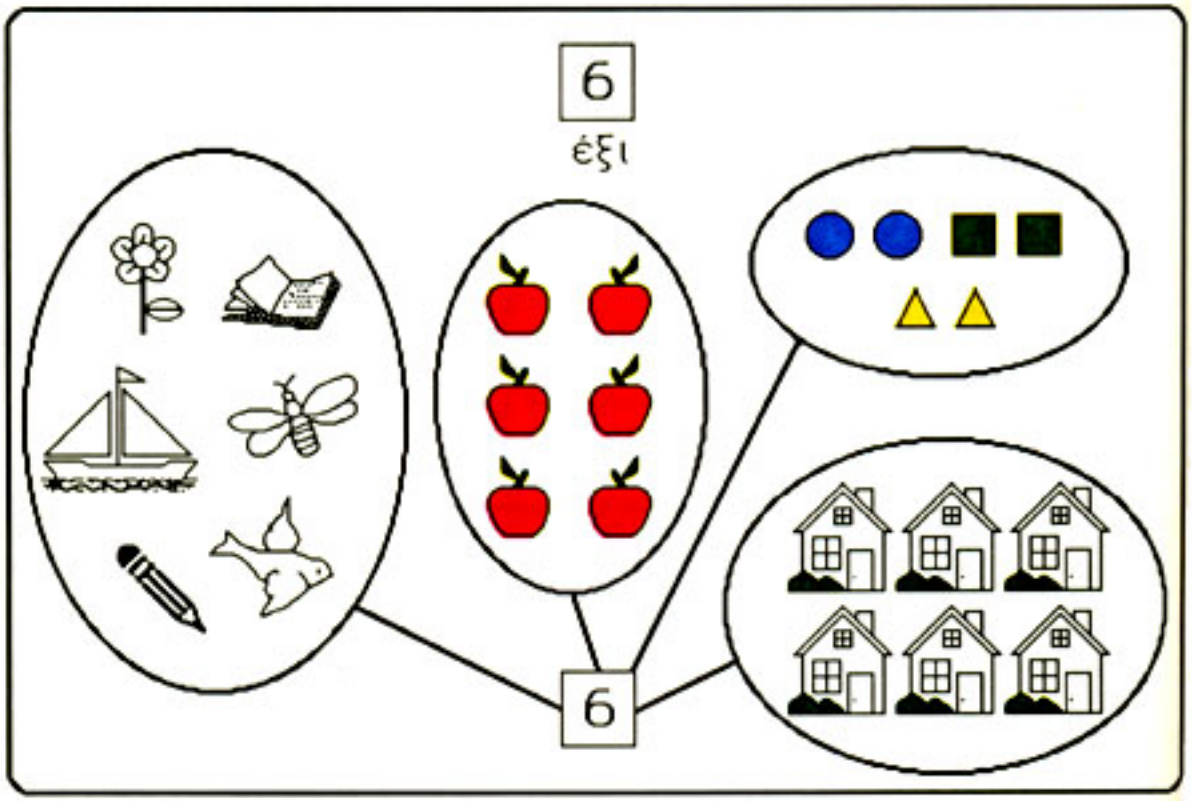

5
−0
−1
−2
−3
−4

6
έξι
6

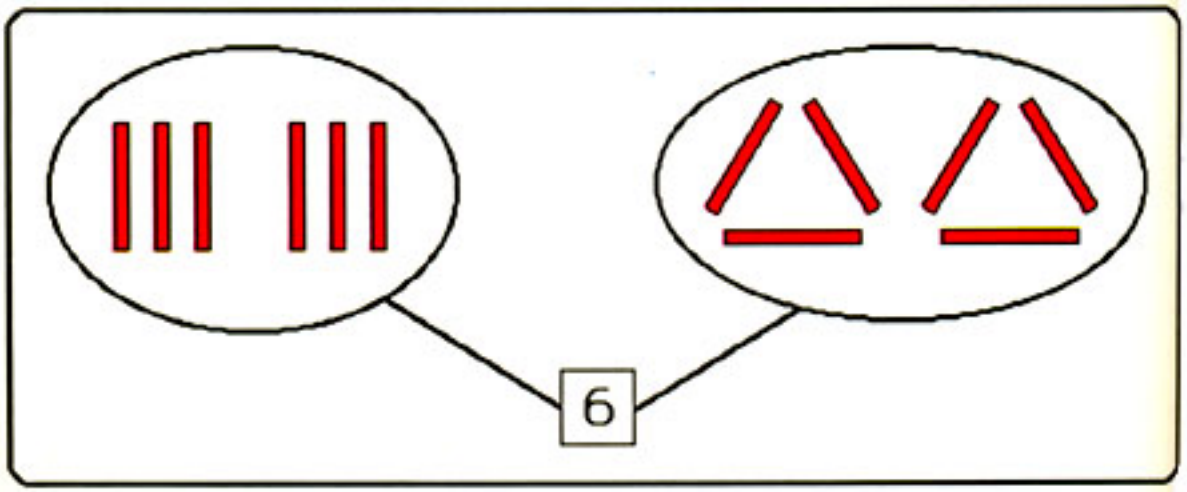
6

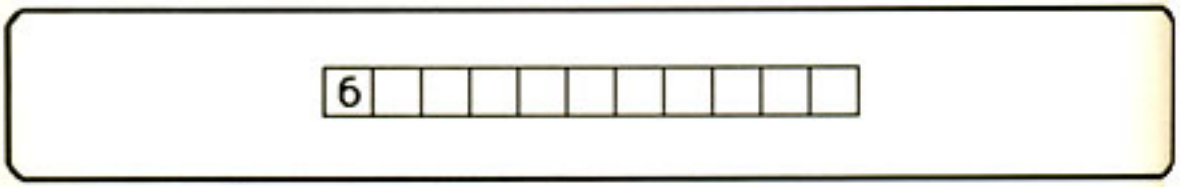
6

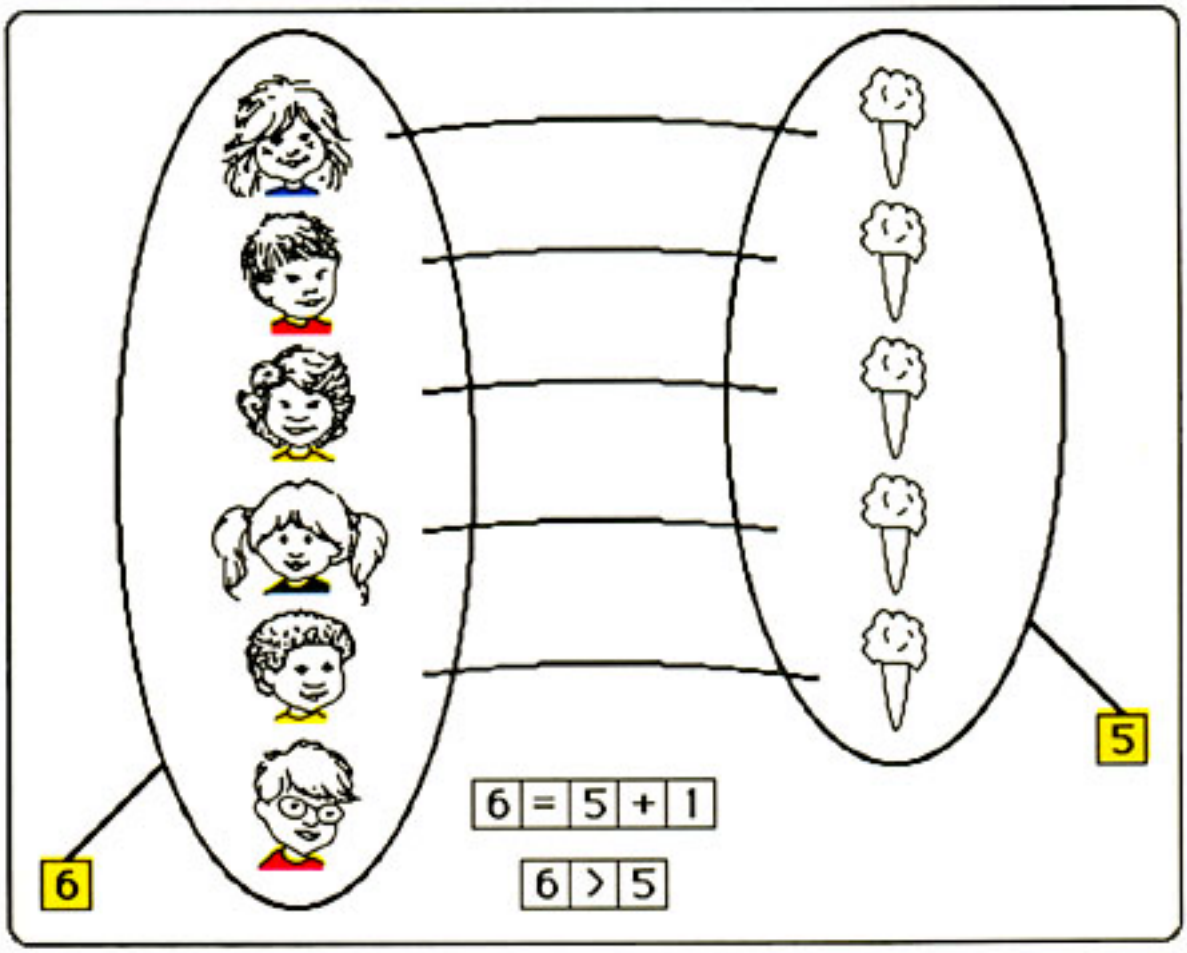

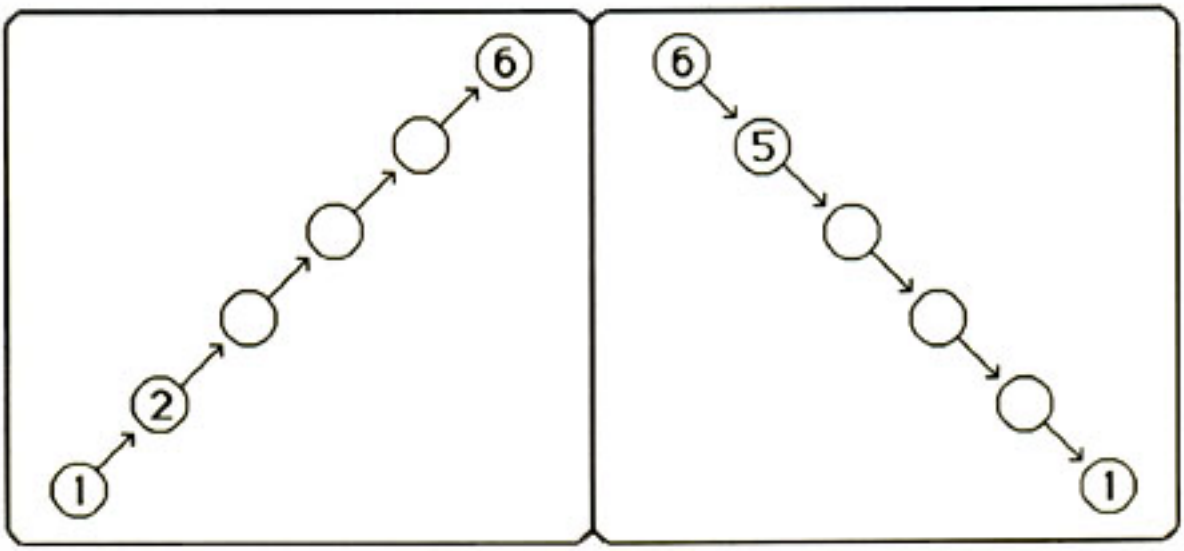

6
5
6 = 5 + 1
6 > 5

1
2
6
6
5
1

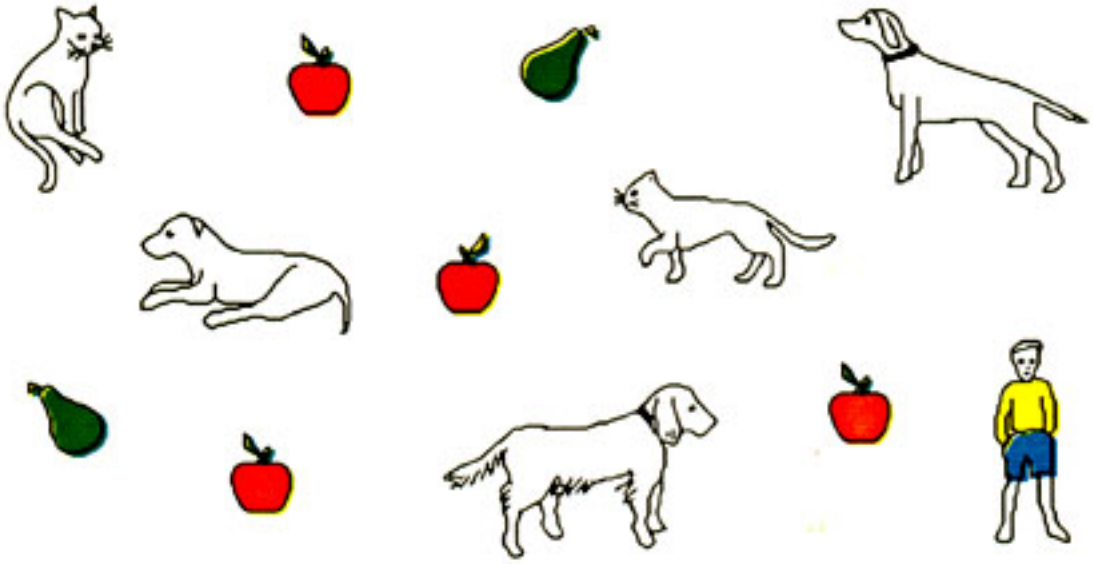

Πόσα είναι;

παιδιά ☐

μήλα ☐

αχλάδια ☐

φρούτα ☐ + ☐ = ☐

γάτες ☐

σκύλοι ☐

πάπιες ☐

ζώα ☐ + ☐ + ☐ = ☐

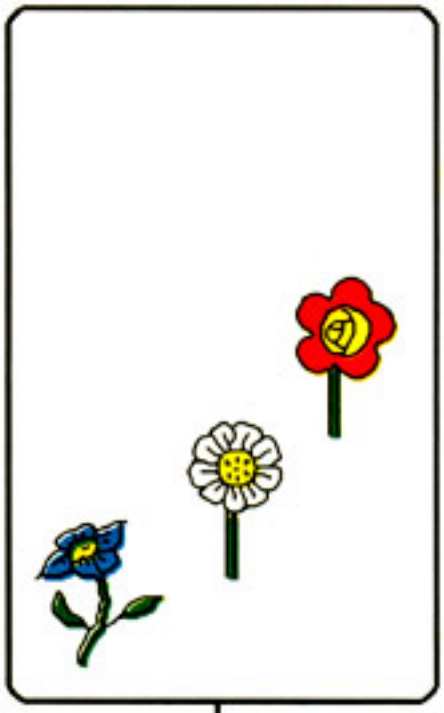

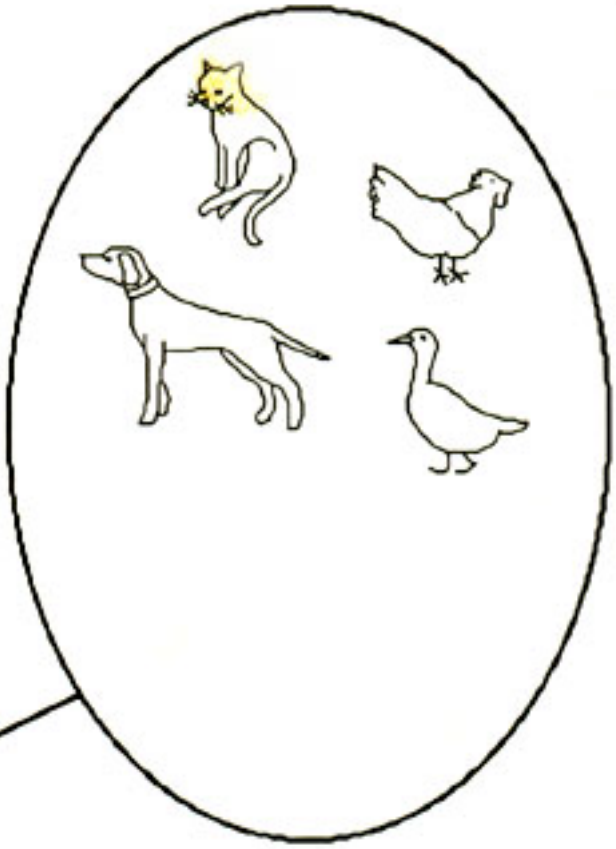

ἑξ 6

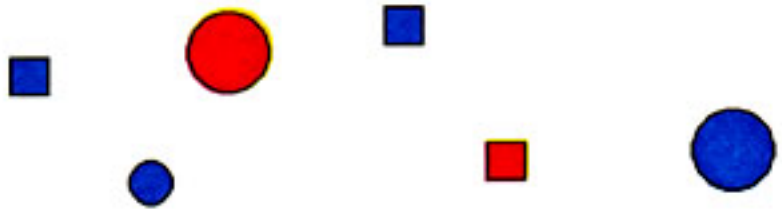

κόκκινα	2
μπλε	4

□	3
○	3

μικρά	4
μεχάλα	2

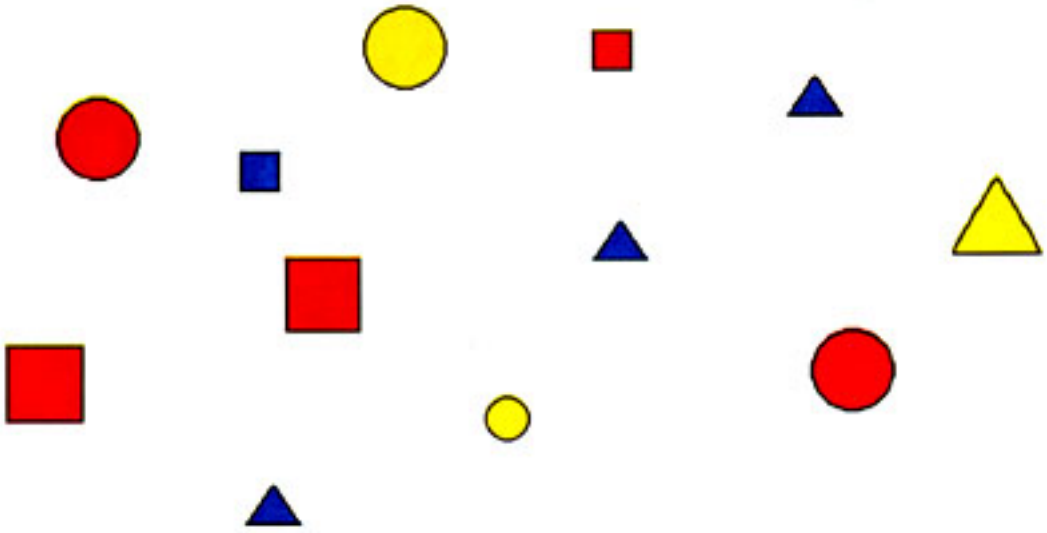

κόκκινα	
μπλε	
κίτρινα	

□	
○	
△	

μικρά	
μεχάλα	

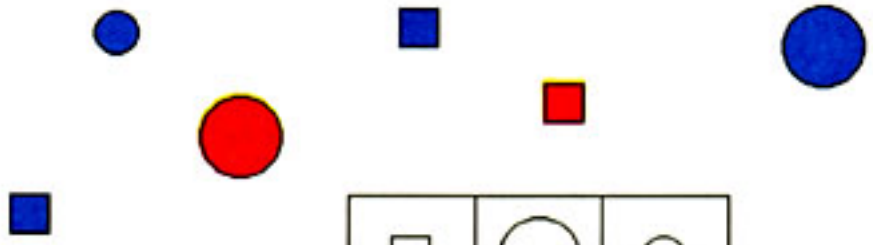

	□	○	○
κόκκινα	1	1	0
μπλε	2	1	1

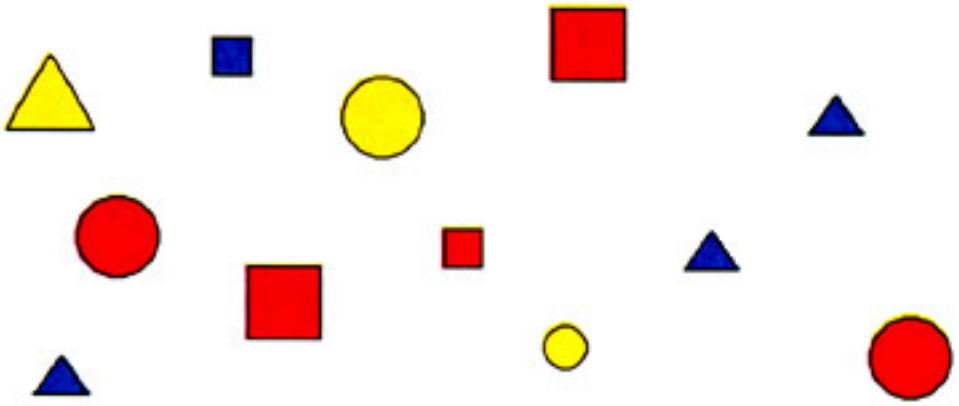

	□	□	○	○	△	△
κόκκινα						
μπλε						
κίτρινα						

Ποιές λέξεις;

	α	ε	ι	ο
μήλο				
χάτα πίτα				
τόπι				
κότα μαμά				
μέλι				

– Πόσες; ☐ ☐ ☐ ☐

Ποιές λέξεις;

	μ	λ	π	τ
μήλο				
χάτα πίτα				
τόπι				
κότα μαμά				
μέλι				

– Πόσες; ☐ ☐ ☐ ☐

Πόσα χράμματα;

μήλο
χάτα πίτα
τόπι
κότα μαμά
μέλι

α	ε	ι	ο	μ	λ	π	τ

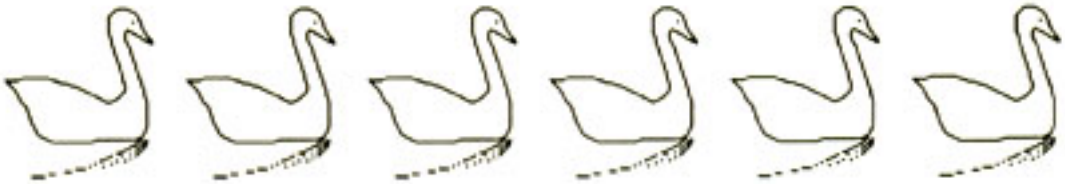

1 + 1 + 1 + 1 + 1 + 1 = 6

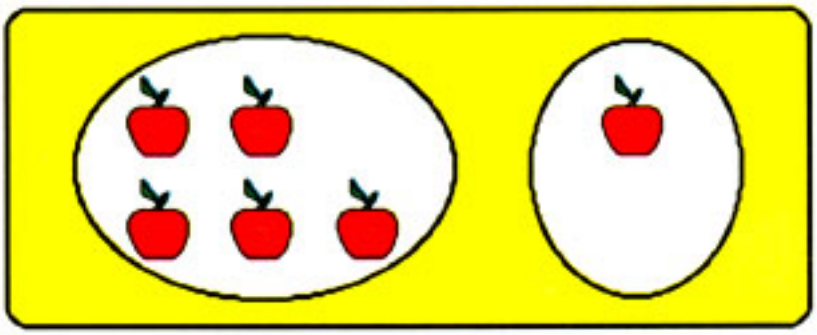

5 + 1 = 6
6 - 1 = 5

6 > 5

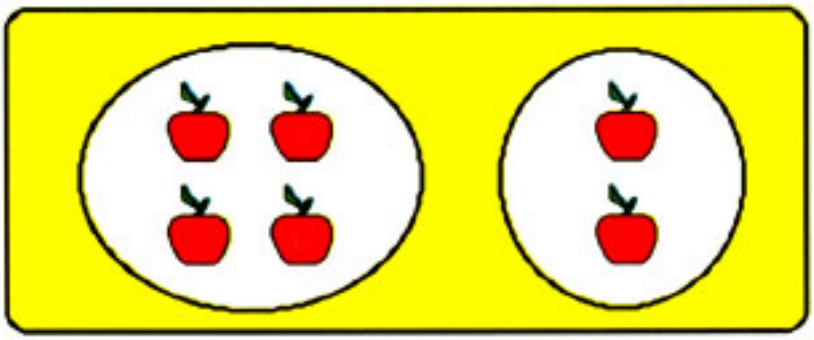

4 + 2 = 6
6 - 2 = 4

6 > 4

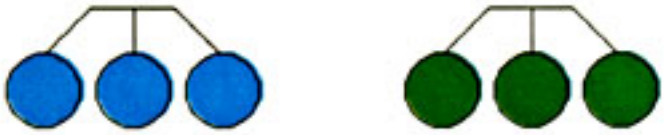

3 + 3 = 6
6 - 3 = 3

6 > 3

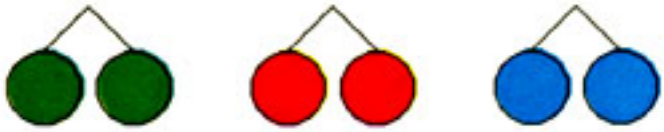

2 + 2 + 2 = 6
6 - 2 - 2 = 2

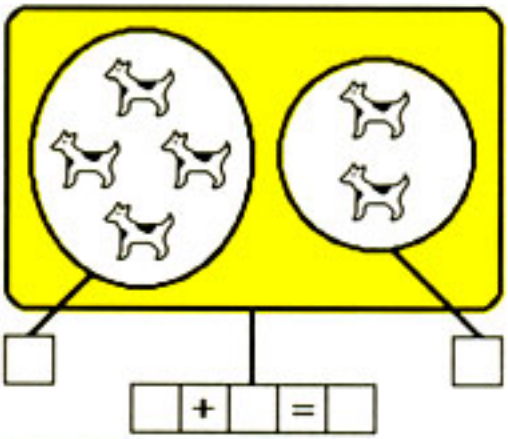
+
=

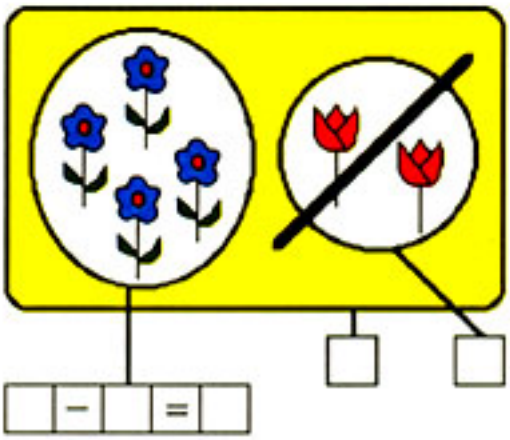
−
=

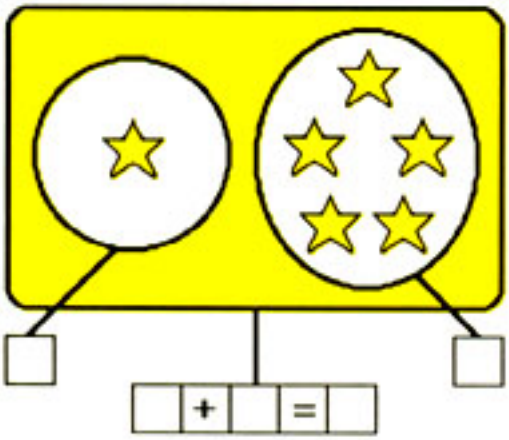
+
=

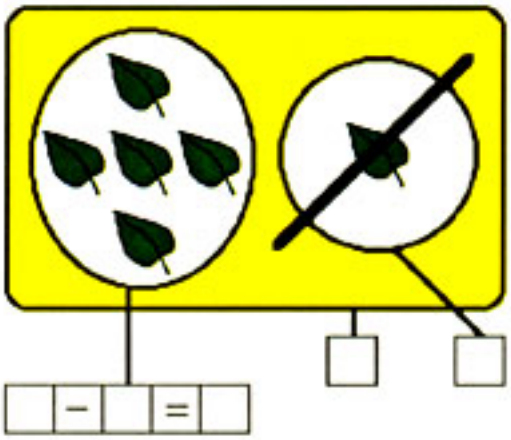
−
=

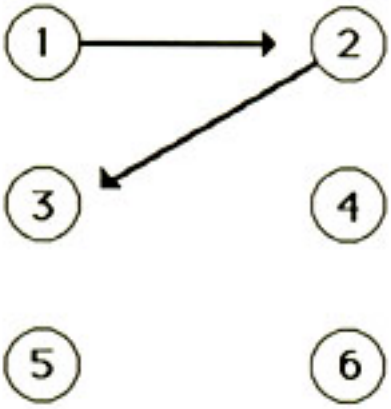
1
2
3
4
5
6

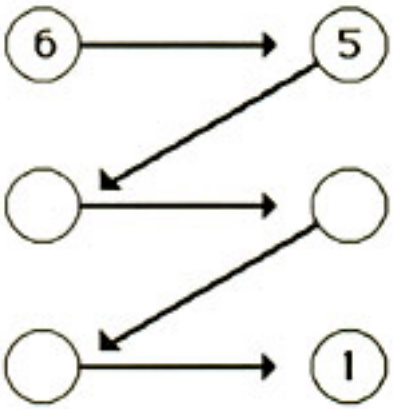
6
5
1

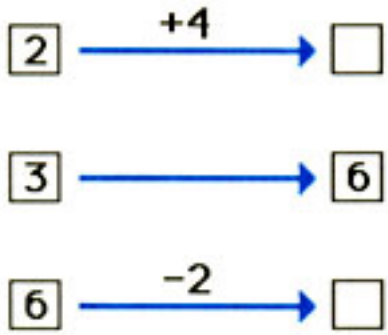

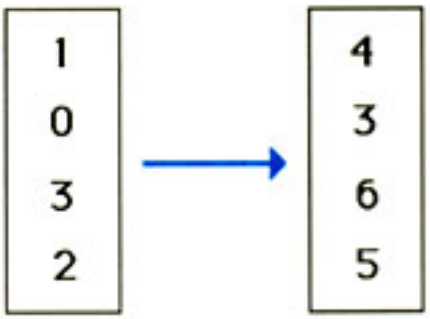

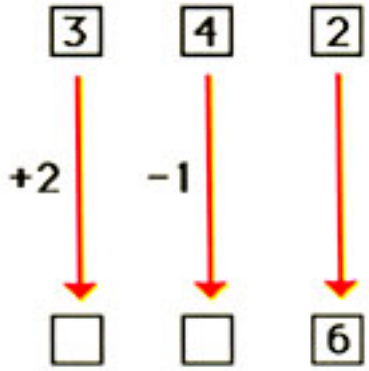

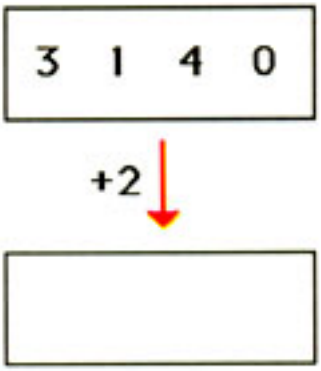

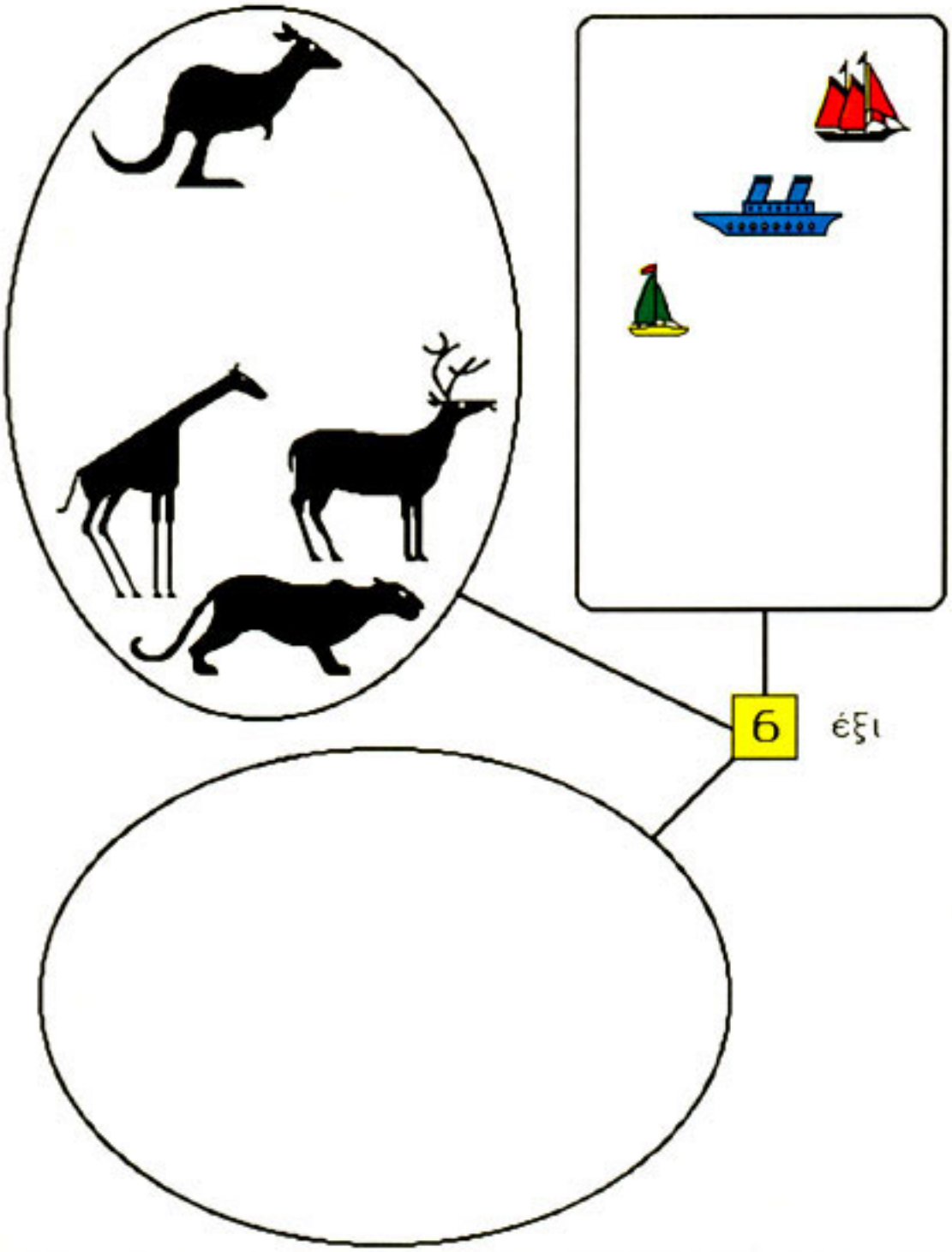

4	3	6	1	5	4
+ 2	− 1	− 2	+ 4	− 3	+ 0
___	___	___	___	___	___

6
έξι

Λαβύρινθος

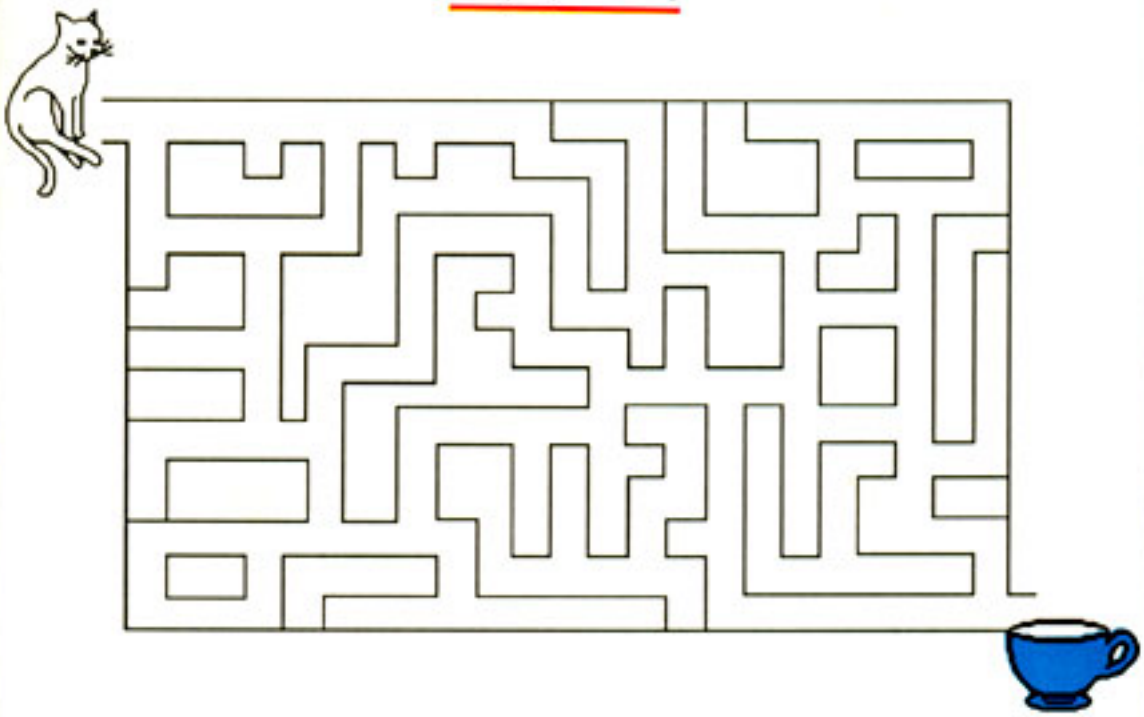

0 + 1 =	1 + 1 =	1 − 0 =
1 + 4 =	1 + 3 =	2 − 2 =
2 + 0 =	2 − 0 =	4 − 3 =
3 + 1 =	0 + 6 =	5 − 5 =
2 + 4 =	6 − 0 =	0 − 0 =
5 + 1 =	3 − 1 =	2 − 1 =
2 + 1 =	4 + 1 =	6 − 3 =
4 + 2 =	3 − 2 =	4 − 1 =

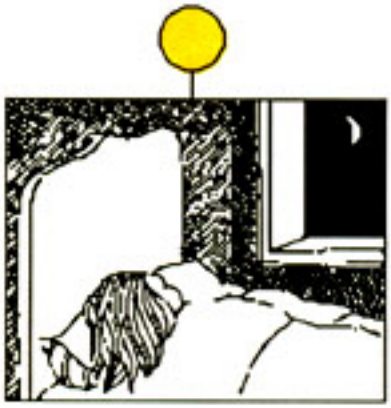

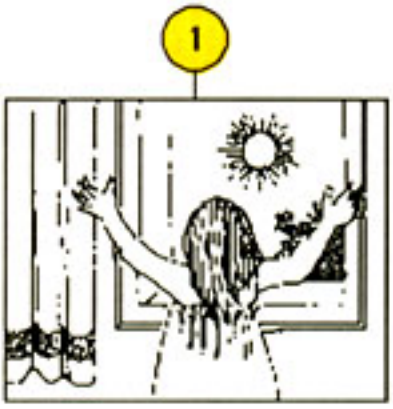
1

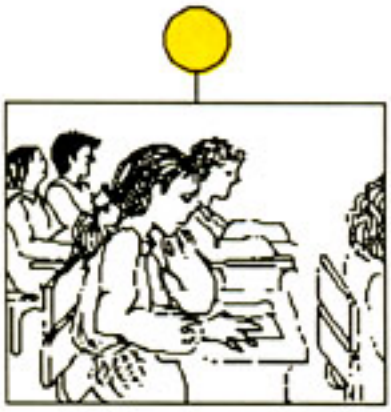

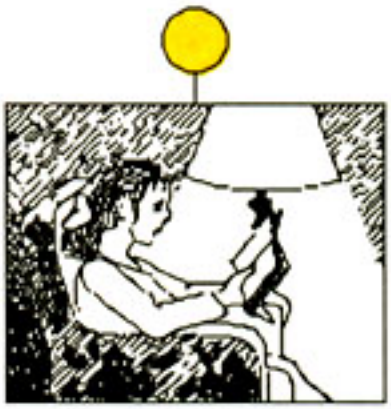

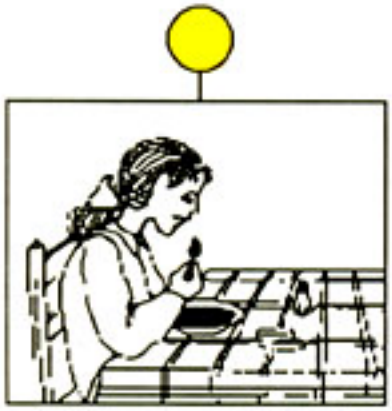

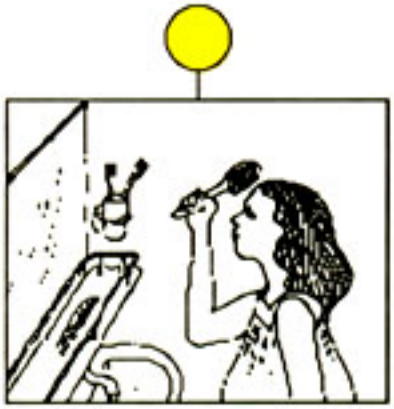

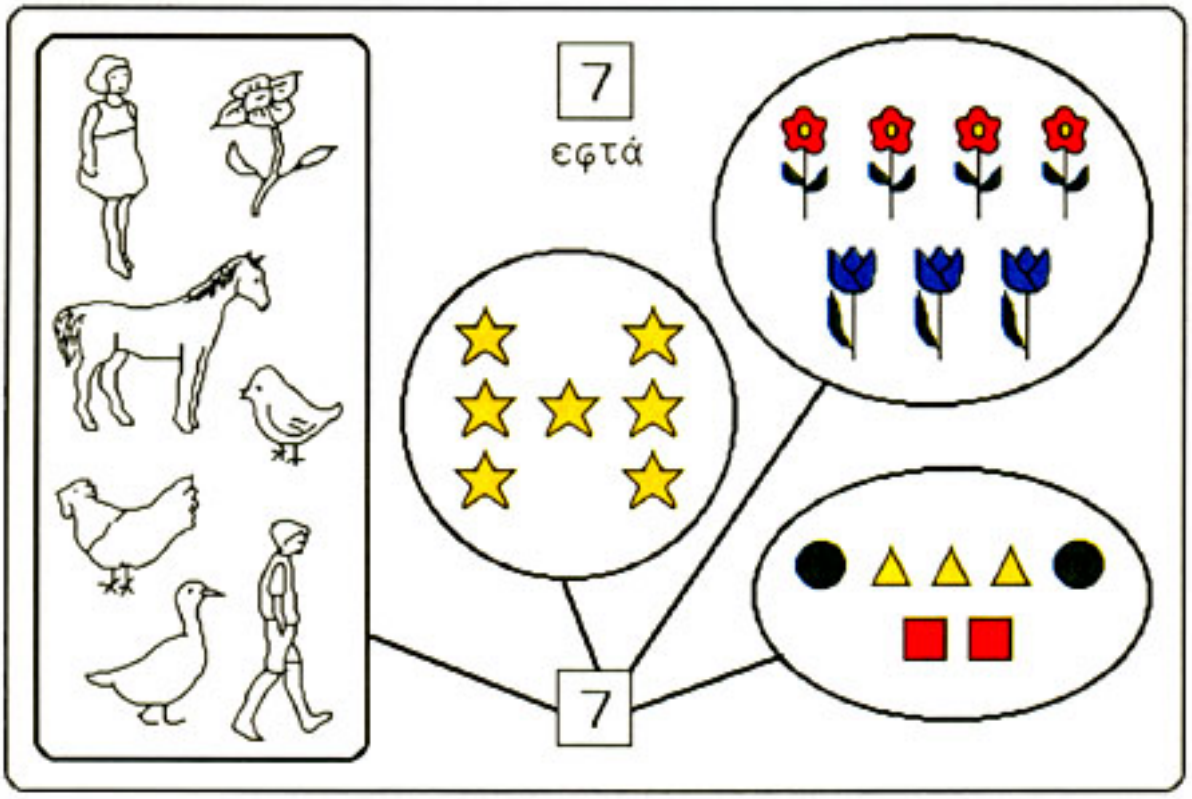
7
εφτά
7

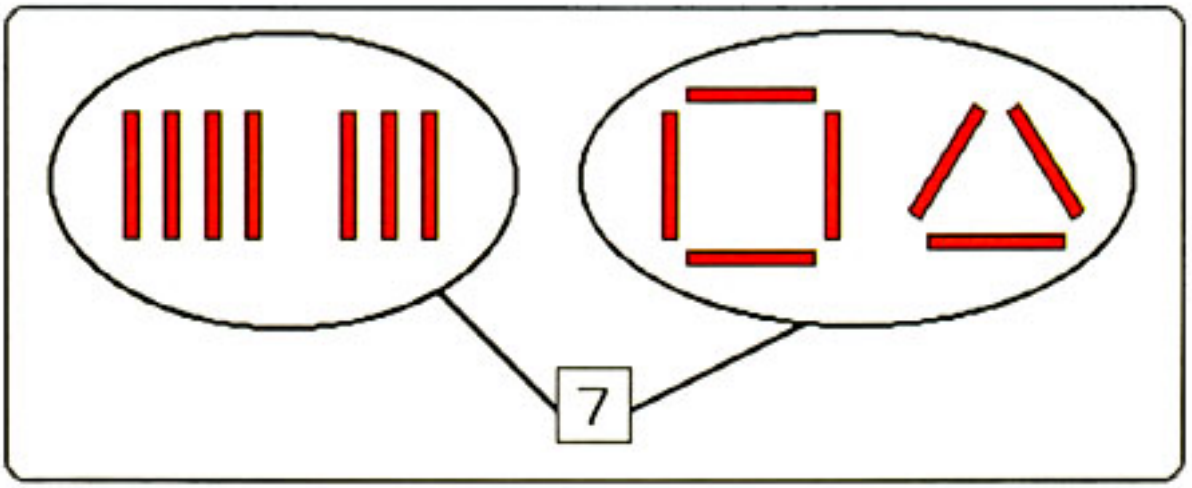
7

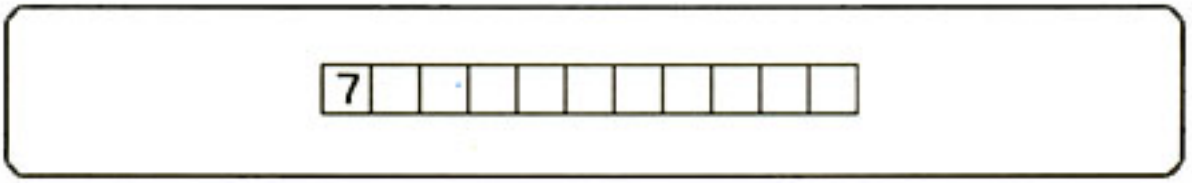
7

60

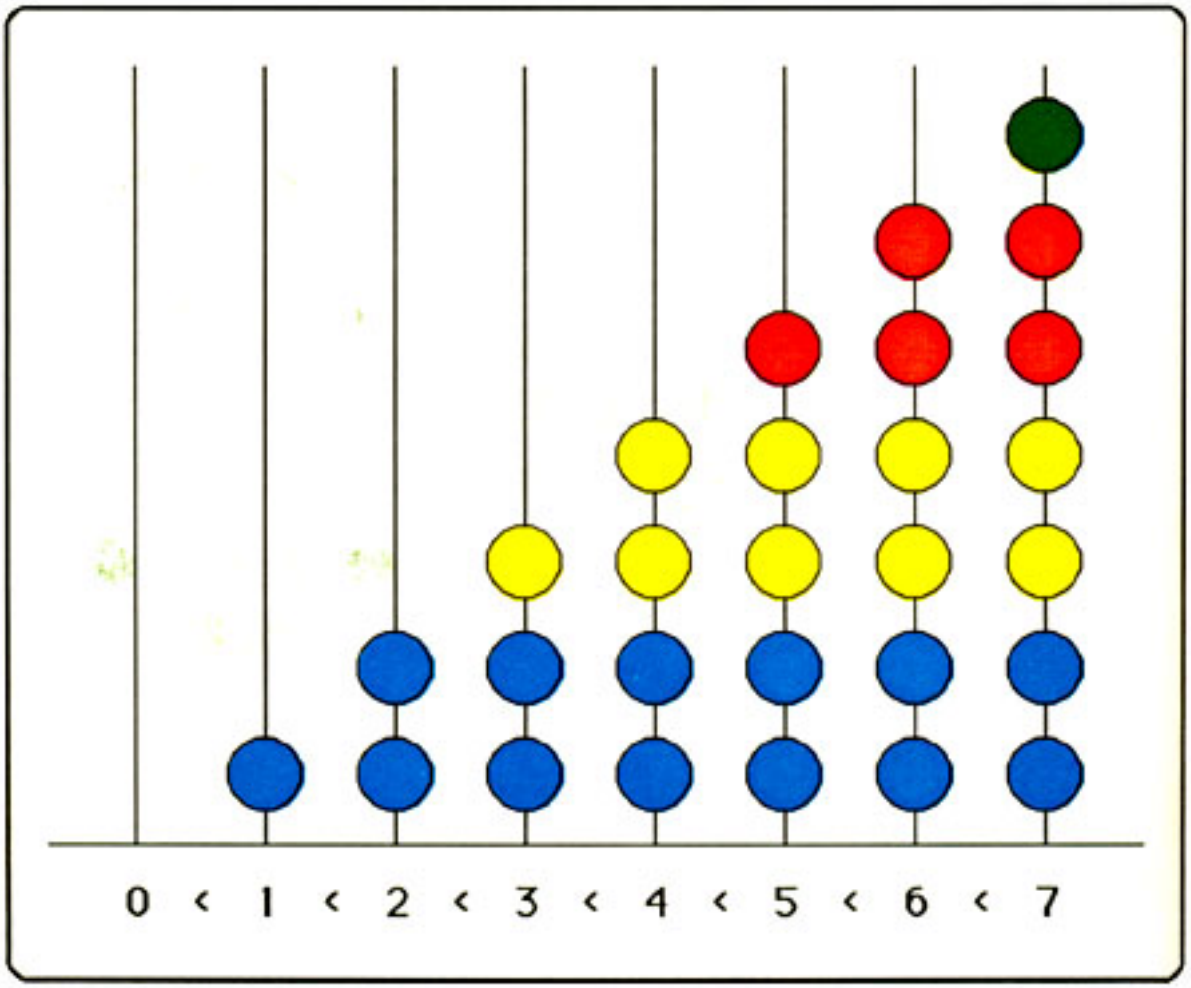

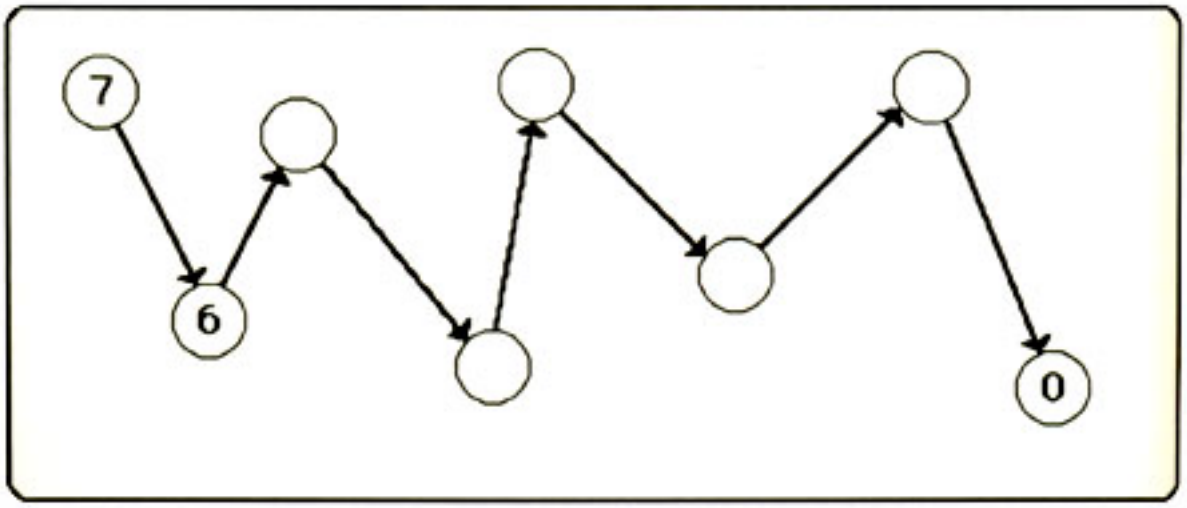

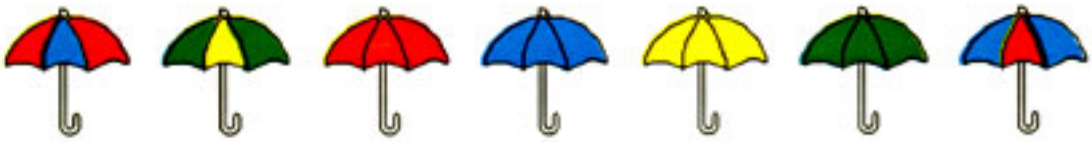

1 + 1 + 1 + 1 + 1 + 1 + 1 = 7

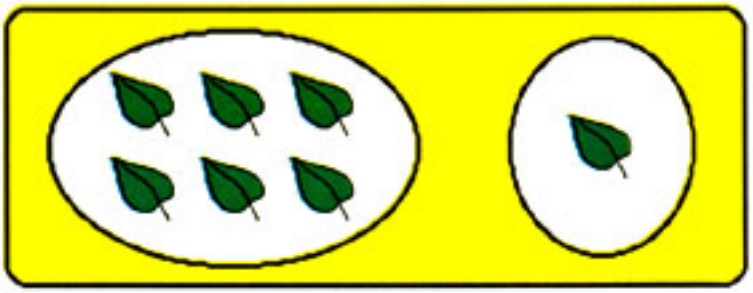

6 + 1 = 7
7 − 1 = 6

7 > 6

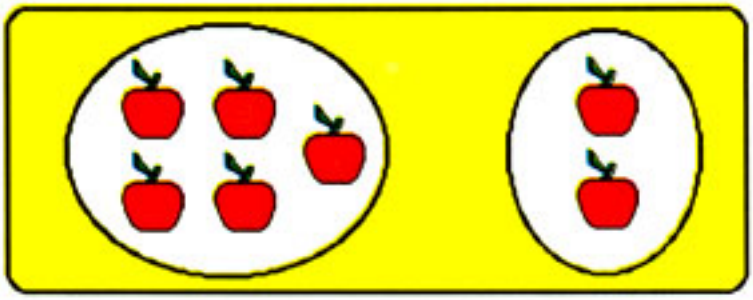

5 + 2 = 7
7 − 2 = 5

7 > 5

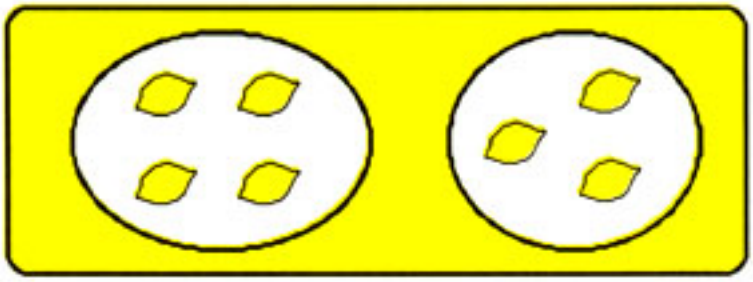

4 + 3 = 7
7 − 3 = 4

7 > 4

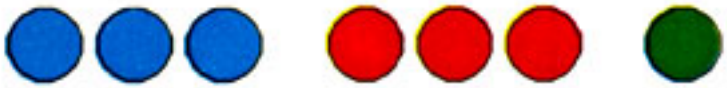

3 + 3 + 1 = 7
7 − 3 − 1 = 3

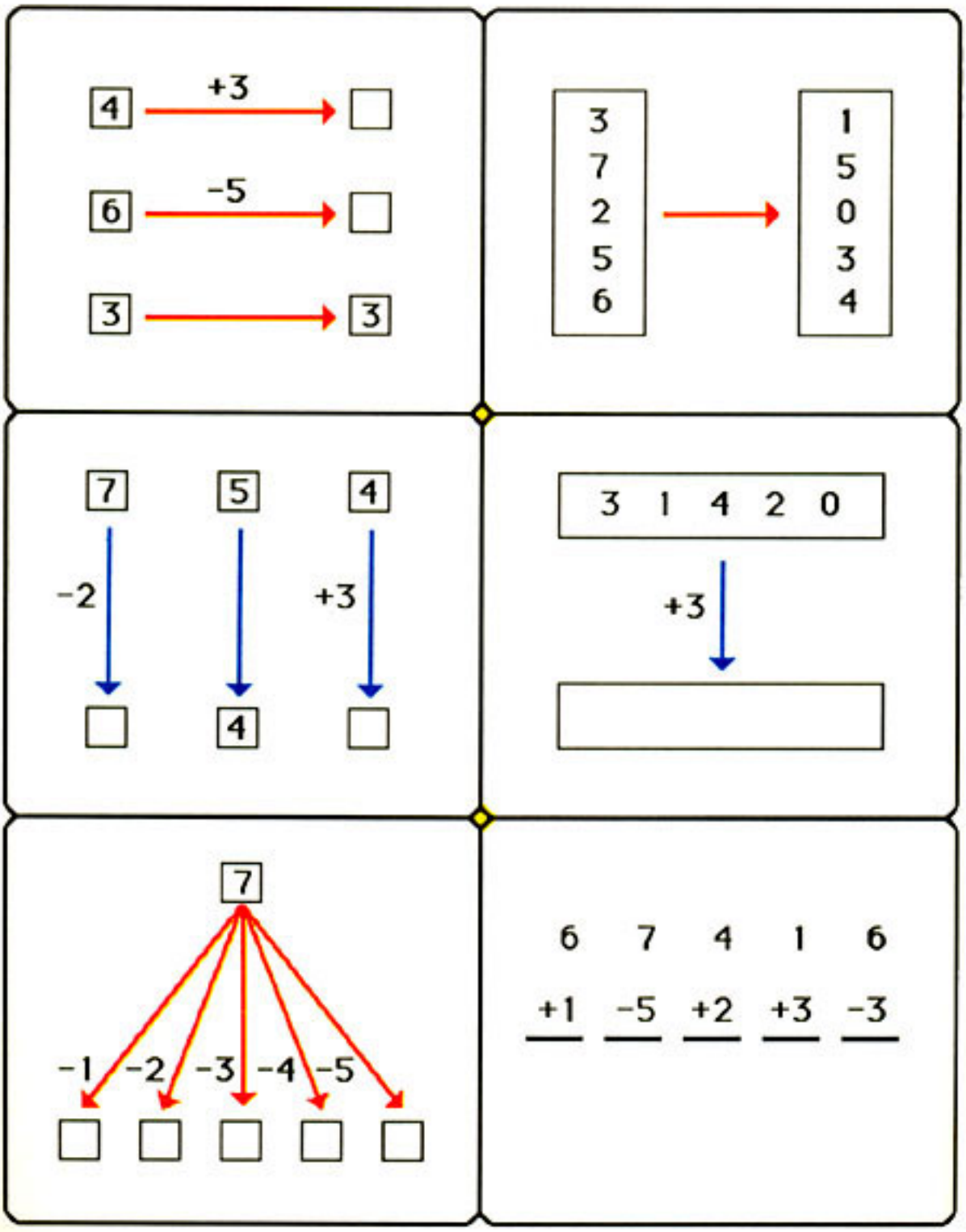
4 +3 ☐
6 −5 ☐
3 3
3 7 2 5 6
1 5 0 3 4
7 5 4
−2 +3
☐ 4 ☐
3 1 4 2 0
+3
7
−1 −2 −3 −4 −5
☐ ☐ ☐ ☐ ☐
6 7 4 1 6
+1 −5 +2 +3 −3

63

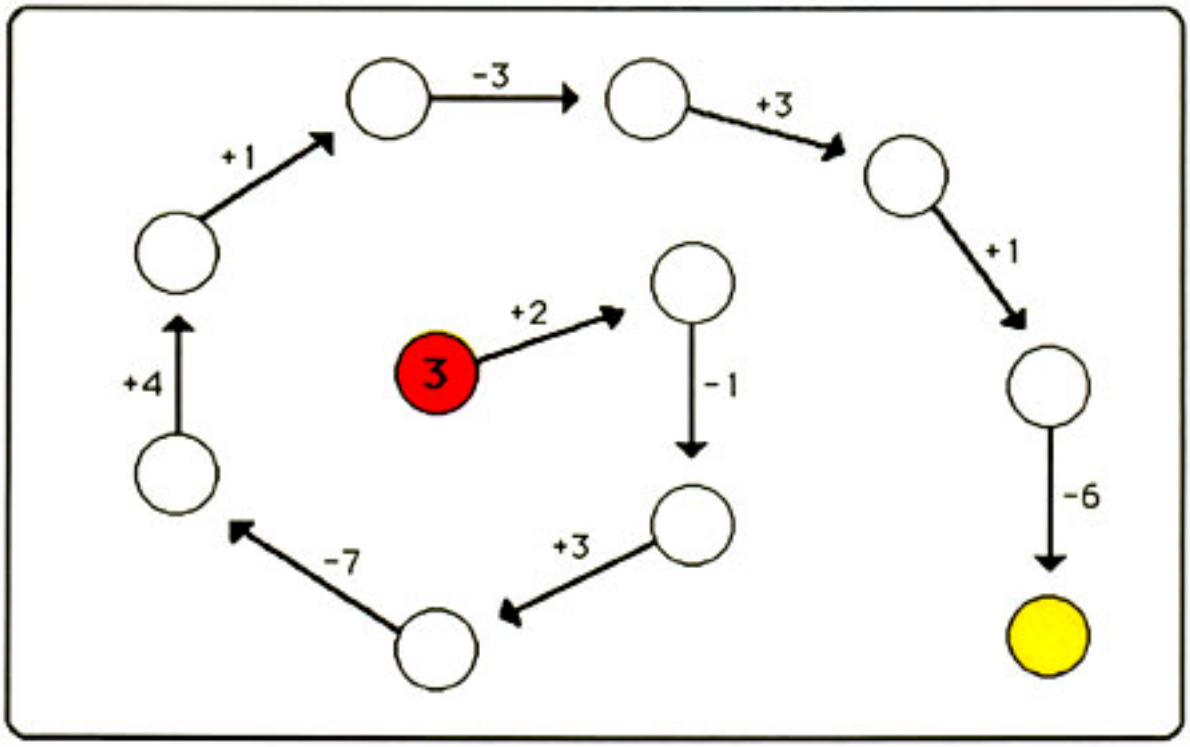

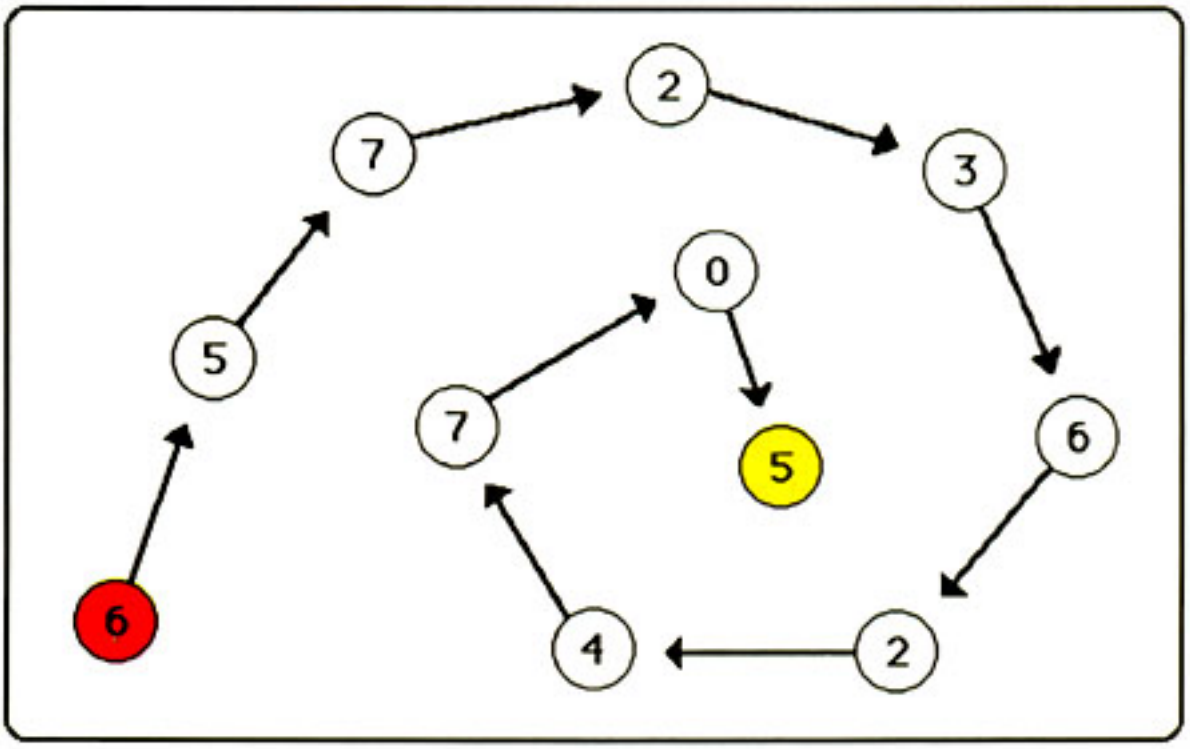

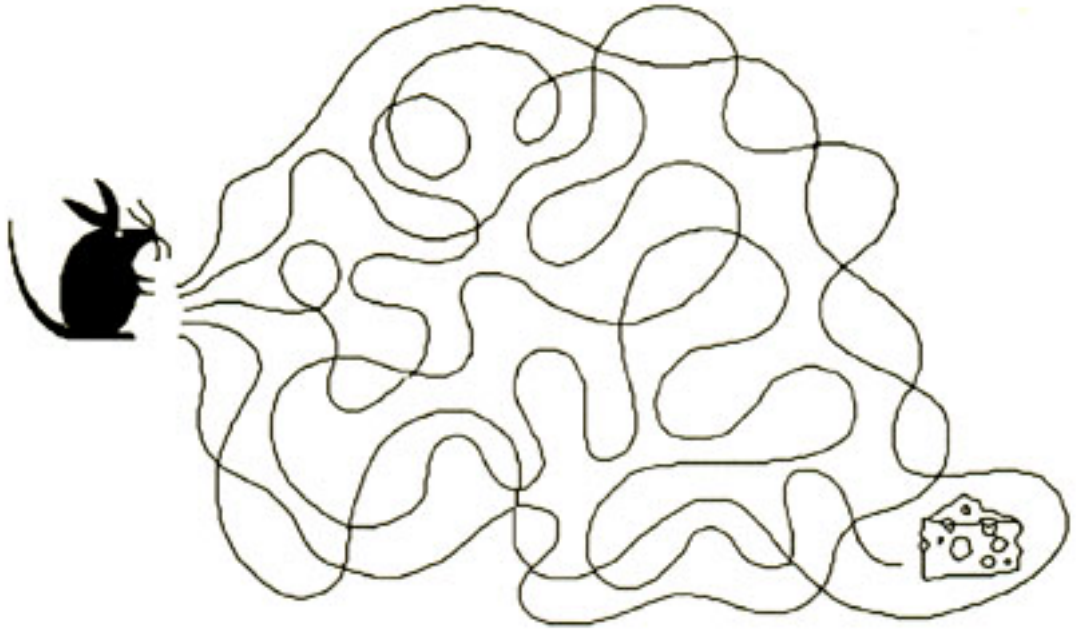

6 + 0 =	5 - 4 =	5 - 4 =
4 + 1 =	4 - 0 =	4 - 2 =
4 + 0 =	1 - 1 =	5 + 1 =
1 + 1 =	3 - 3 =	6 - 4 =
1 + 2 =	3 - 0 =	3 + 2 =
0 + 4 =	5 - 2 =	1 + 2 =
3 + 3 =	6 - 5 =	4 - 4 =
1 + 5 =	6 + 0 =	4 + 2 =
2 + 1 + 1 =	3 + 1 + 2 =	2 + 2 + 2 =

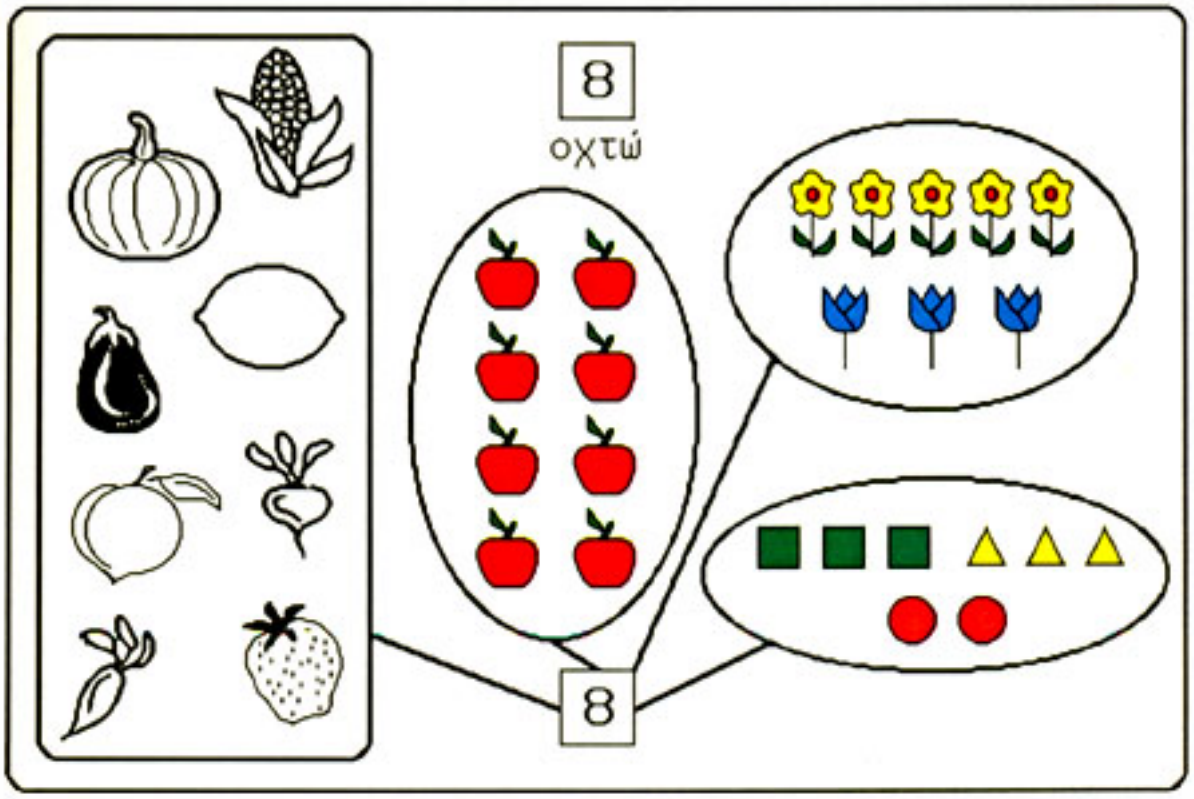
8
οχτώ
8

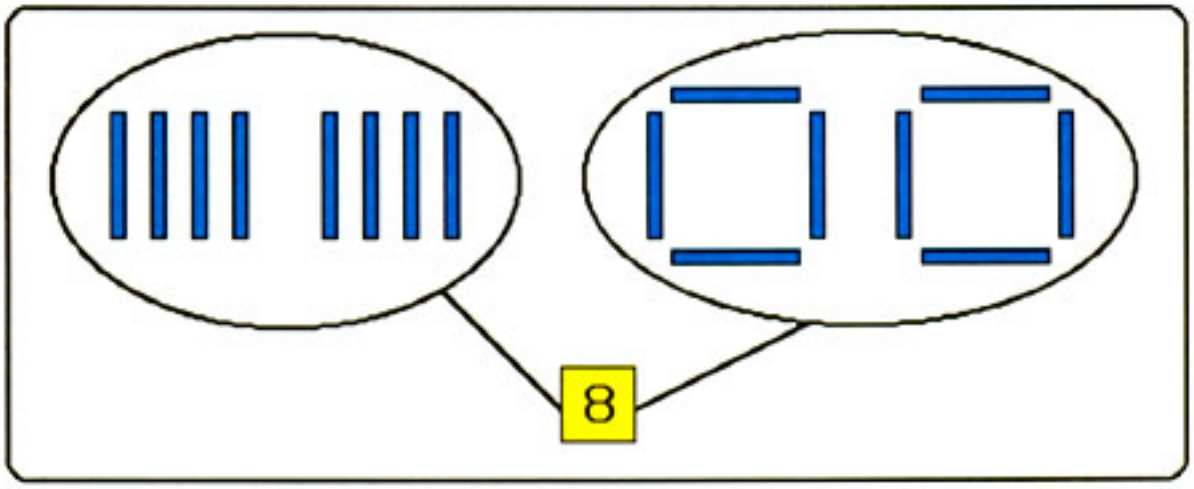
8

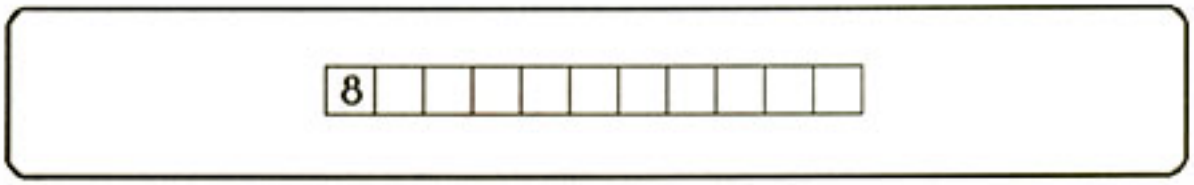
8

66

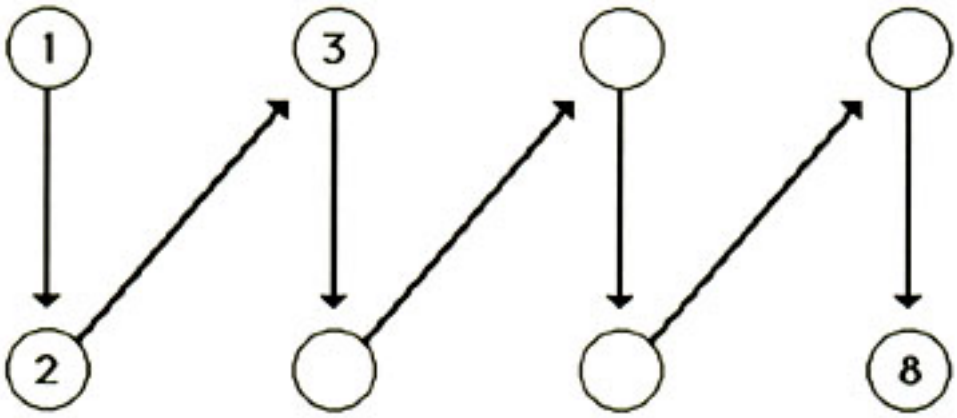

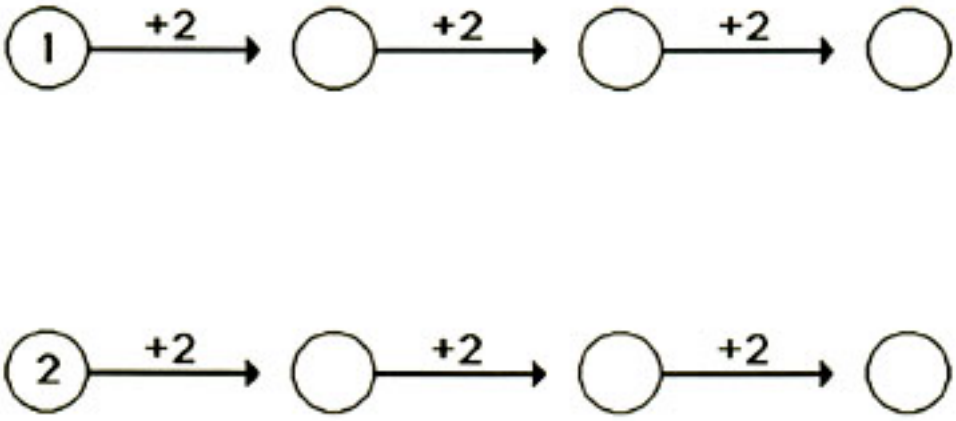

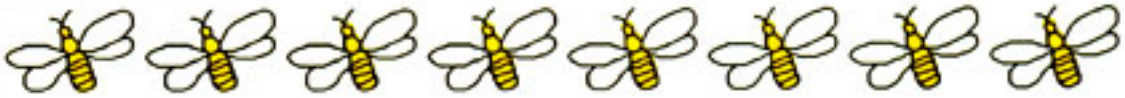

1 + 1 + 1 + 1 + 1 + 1 + 1 + 1 = 8

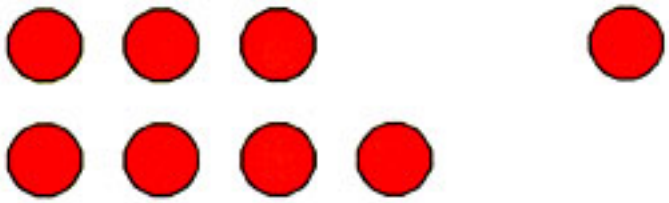

7 + 1 = 8
8 − 1 = 7

8 > 7

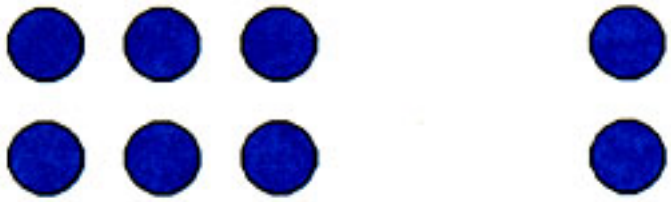

6 + 2 = 8
8 − 2 = 6

8 > 6

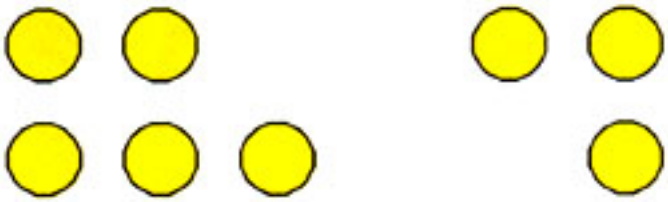

5 + 3 = 8
8 − 3 = 5

8 > 5

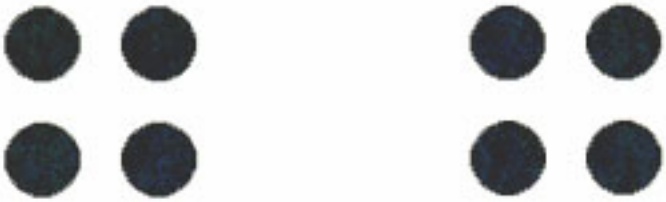

4 + 4 = 8
8 − 4 = 4

8 > 4

5 —+3→ ☐

8 —−7→ ☐

6 → 8

8 → −5 ☐, −2 ☐, −6 ☐, −1 ☐, −8 ☐

6 —−2→ ☐ 8 → 4 2 —+3→ ☐

0 2 4 1 3 —+4→ ☐

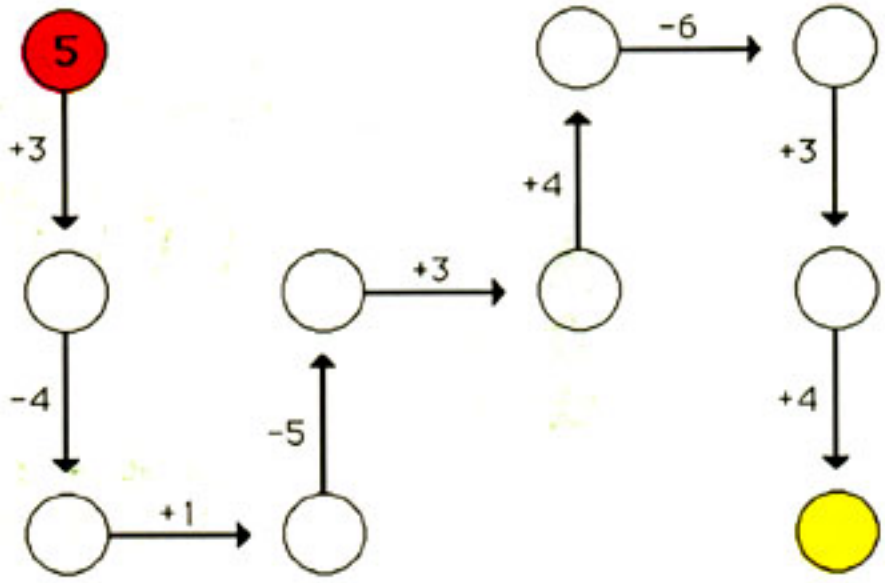

8	1	7	4	7	5
−5		+1	+2		+2
	4			4	

1 + 0 =	4 - 3 =	4 - 2 =
0 + 5 =	5 - 1 =	6 + 0 =
2 + 3 =	3 - 2 =	6 - 6 =
0 + 2 =	6 - 1 =	5 - 5 =
3 + 0 =	4 - 2 =	2 + 2 =
1 + 3 =	6 - 4 =	5 - 1 =
2 + 2 =	4 - 4 =	2 - 1 =
0 + 3 =	6 - 2 =	1 + 4 =
2 + 2 + 2 =	8 - 2 - 2 =	8 - 3 - 3 =

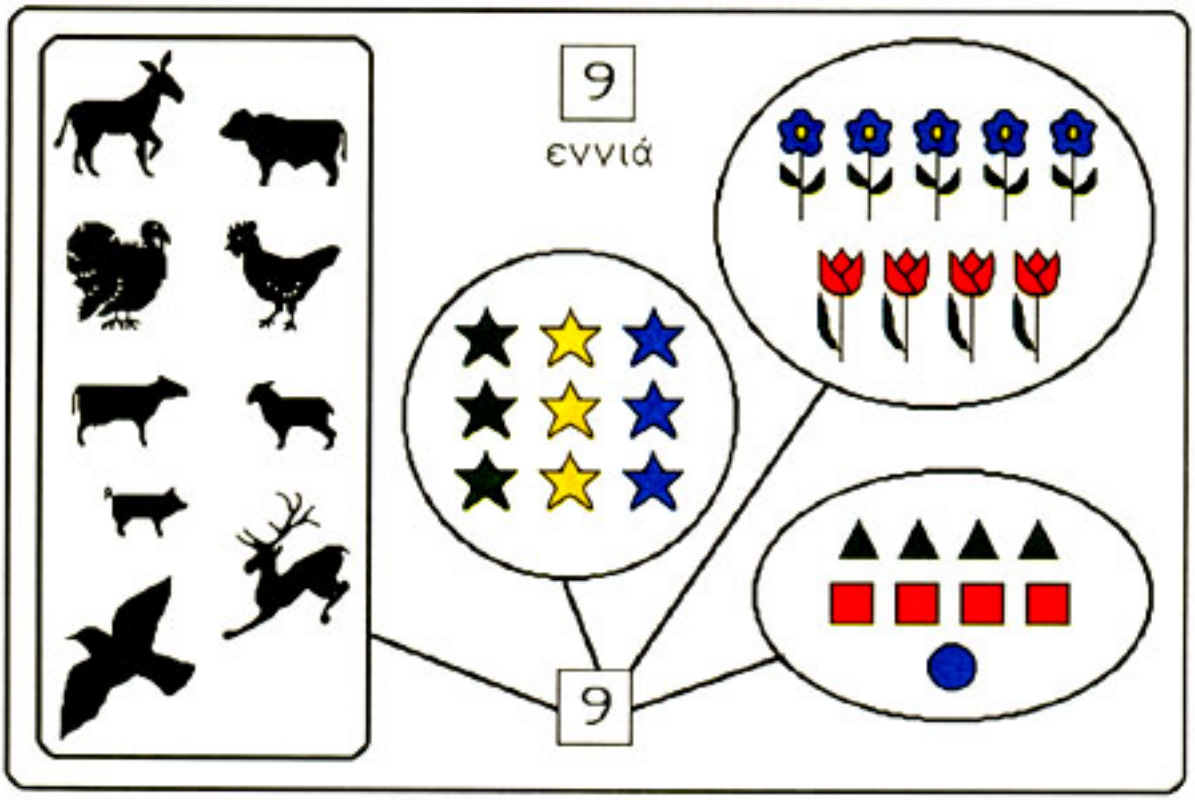
9
εννιά
9

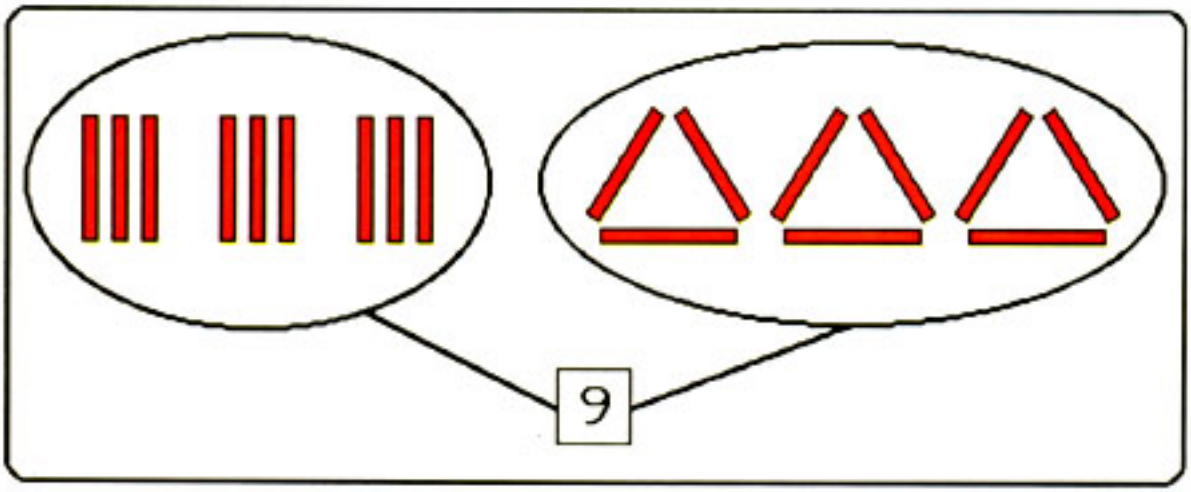
9

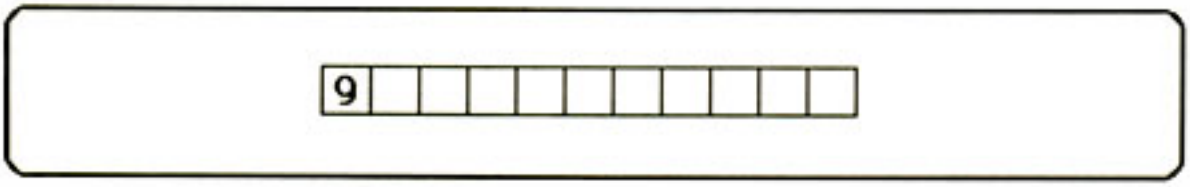
9

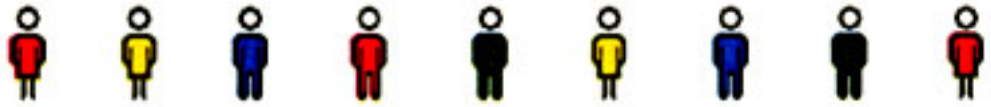

1 + 1 + 1 + 1 + 1 + 1 + 1 + 1 + 1 = 9

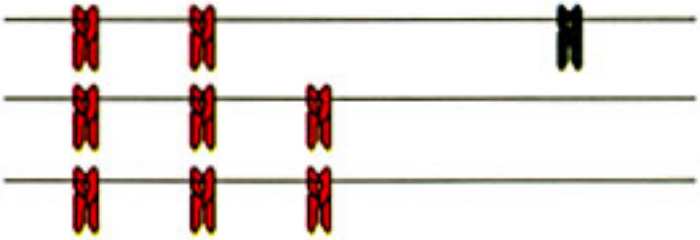

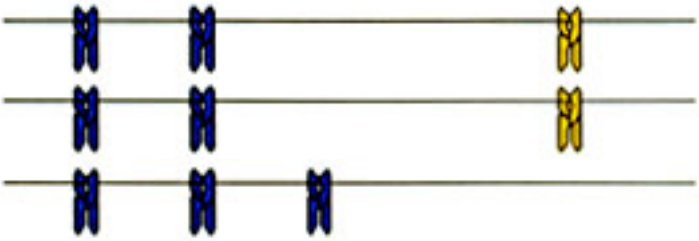

8 + 1 = 9
9 − 1 = 8

9 > 8

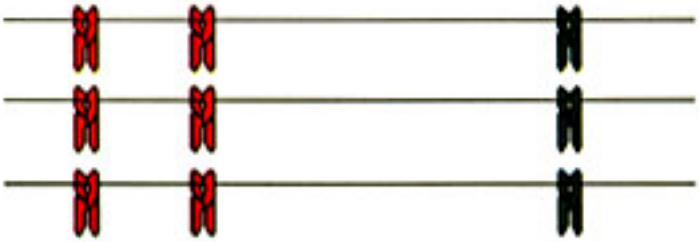

7 + 2 = 9
9 − 2 = 7

9 > 7

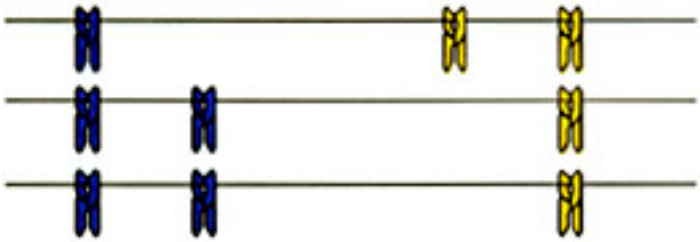

6 + 3 = 9
9 − 3 = 6

9 > 6

5 + 4 = 9
9 − 4 = 5

9 > 5

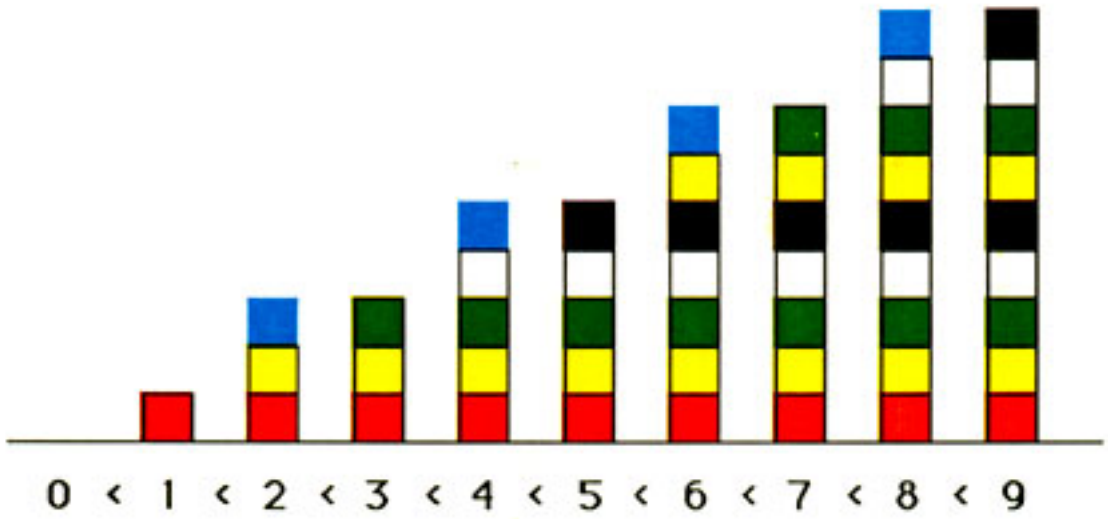
0 < 1 < 2 < 3 < 4 < 5 < 6 < 7 < 8 < 9

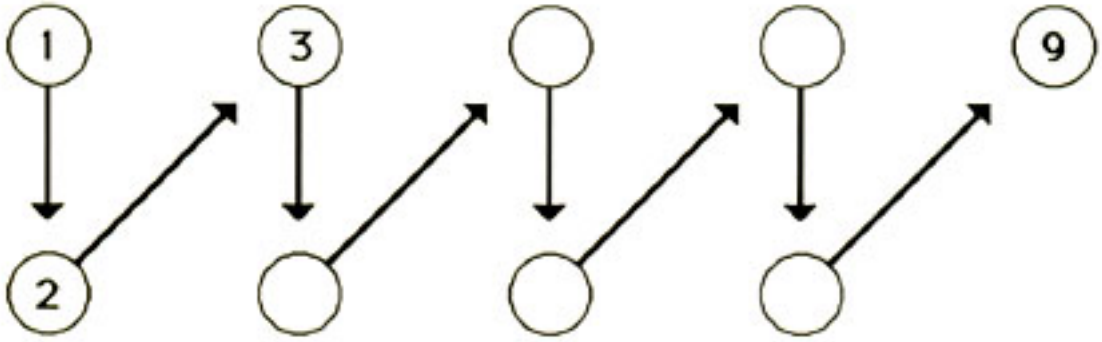
1
3
9
2

5 —+3→ ☐

9 —−5→ ☐

8 → 8

7
9
6
8
5
—−4→ ☐

9

−8 −3 −5 −2 −7

☐ ☐ ☐ ☐ ☐

3 6 4 1 5

+3

☐

8 6 4

−2 +5

☐ 4 ☐

6	5	7	1	9
−2			+8	
	9	3		4

74

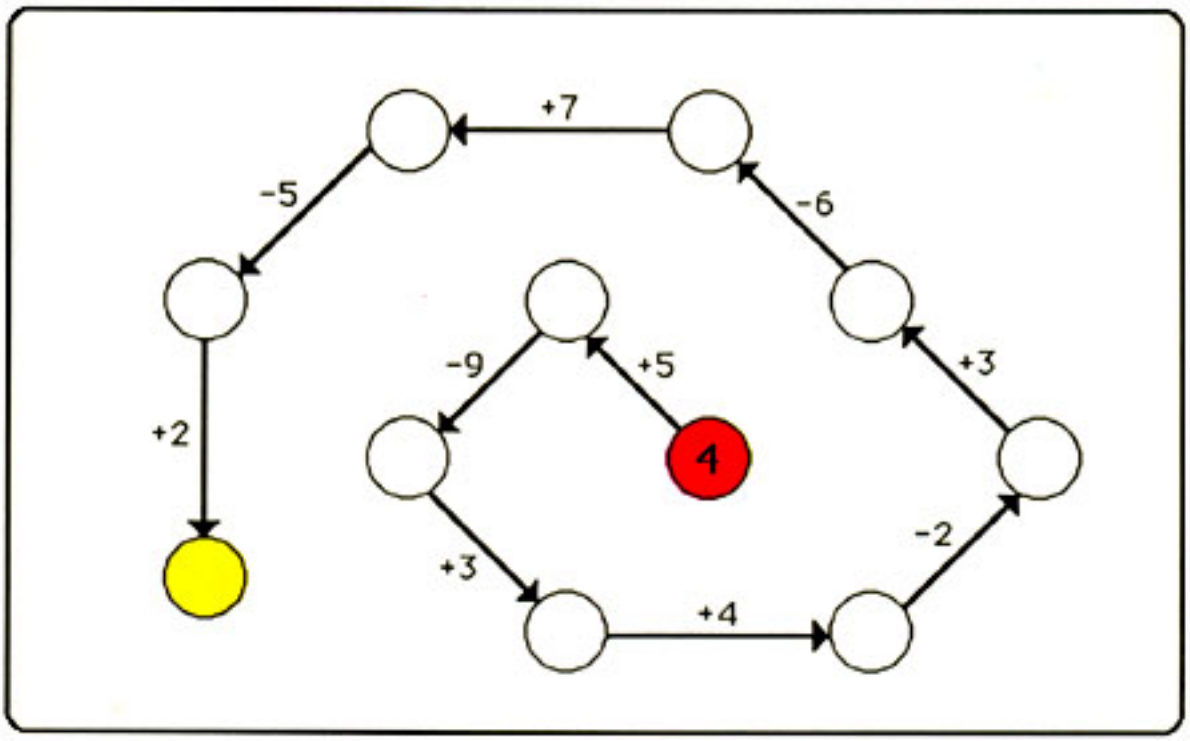

1 + 4 =	4 - 3 =	4 - 1 =
3 + 1 =	2 - 1 =	1 - 1 =
2 + 4 =	6 - 3 =	3 - 3 =
5 + 1 =	5 - 3 =	2 + 4 =
4 + 2 =	5 - 2 =	6 - 2 =
3 + 2 =	4 - 2 =	2 + 1 =
3 + 3 =	6 - 4 =	5 - 2 =
2 + 2 =	6 - 2 =	3 + 3 =
5 + 2 + 2 =	9 - 2 - 2 =	9 - 3 - 3 =

10

δέκα

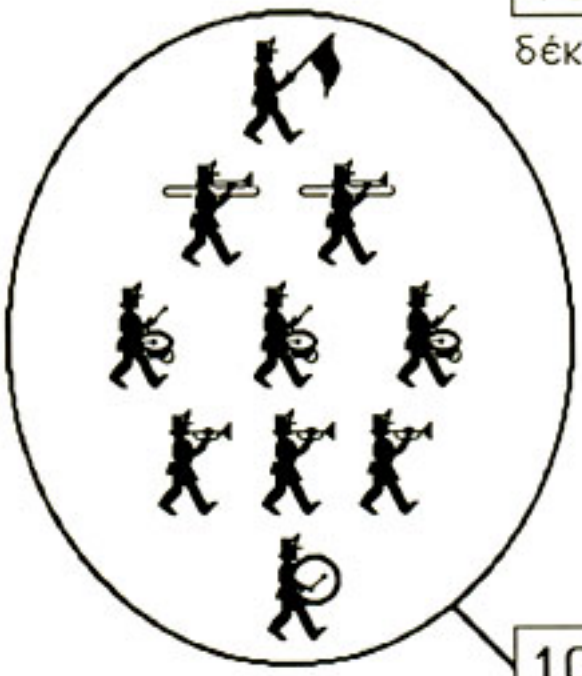

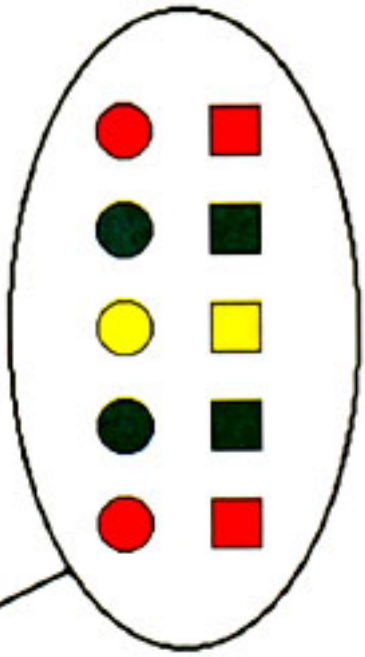

10

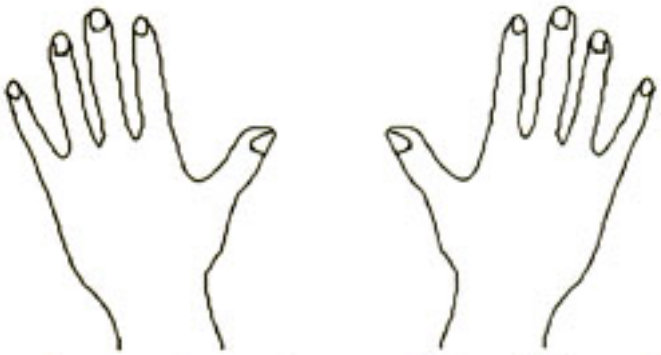

τα δύο χέρια έχουν δέκα δάχτυλα

10								

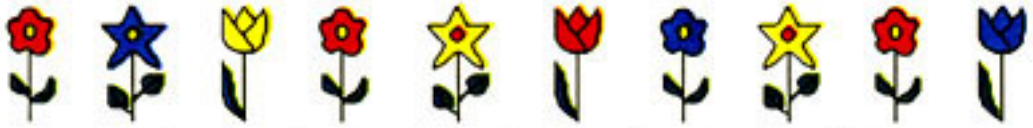

1 + 1 + 1 + 1 + 1 + 1 + 1 + 1 + 1 + 1 = 10

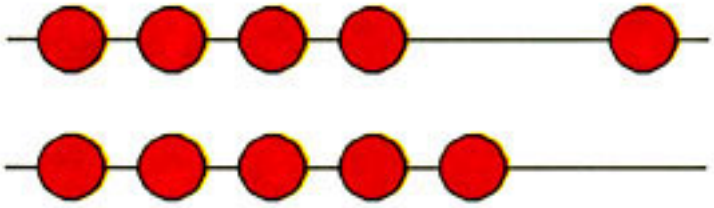

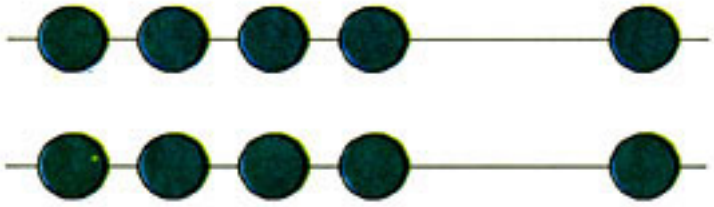

9 + 1 = 10
10 - 1 = 9

10 > 9

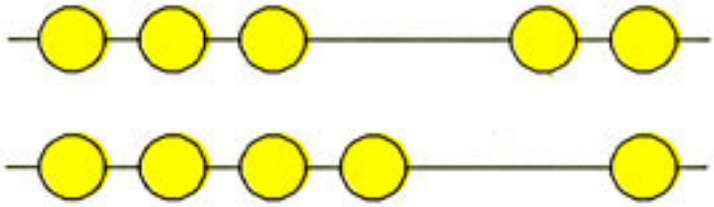

8 + 2 = 10
10 - 2 = 8

10 > 8

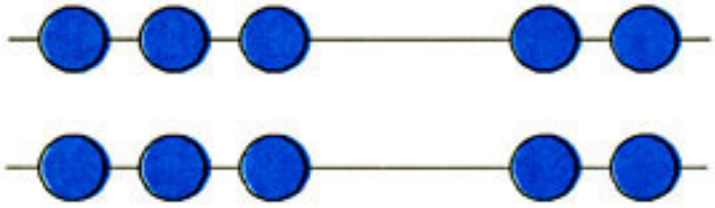

7 + 3 = 10
10 - 3 = 7

10 > 7

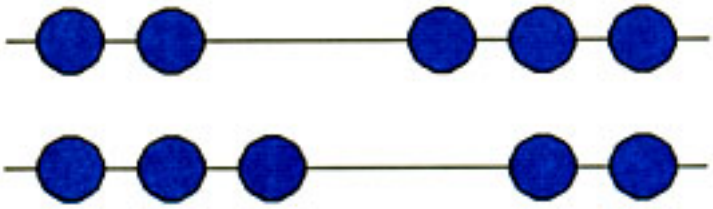

6 + 4 = 10
10 - 4 = 6

10 > 6

5 + 5 = 10
10 - 5 = 5

10 > 5

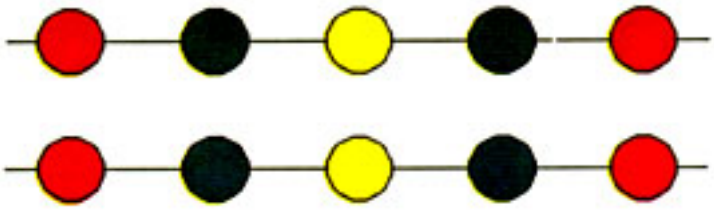

2+2+2+2+2 = 10

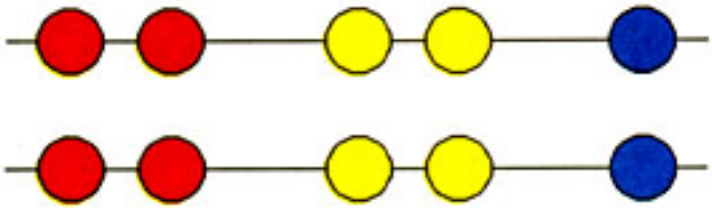

4 + 4 + 2 = 10

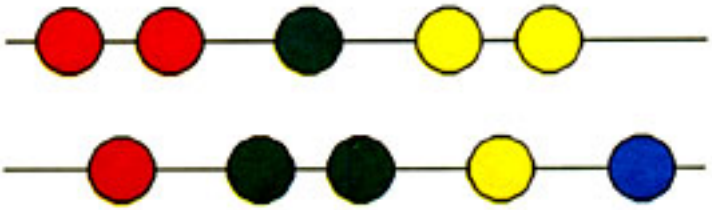

3+3+3+1 = 10

0 , 1 , ___ , ___ , ___ , ___ , ___ , ___ , ___ , ___ , 10

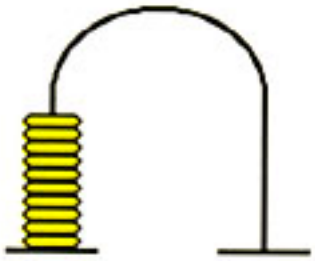

Αριστερά	Δεξιά
10	0
	10 > 0

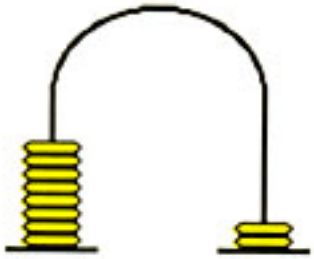

βγάζω 2	βάζω 2
10 − 2 = 8	0 + 2 = 2
8 < 10	2 > 0
	8 > 2

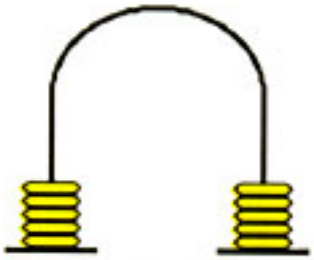

βγάζω 3	βάζω 3
8 − 3 = 5	2 + 3 = 5
5 < 8	5 > 2
	5 = 5

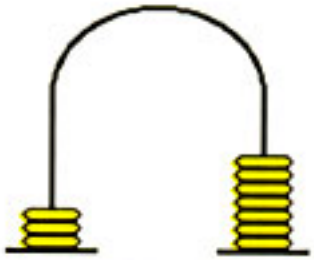

βγάζω 2	βάζω 2
5 − 2 = 3	5 + 2 = 7
3 < 5	7 > 5
	3 < 7

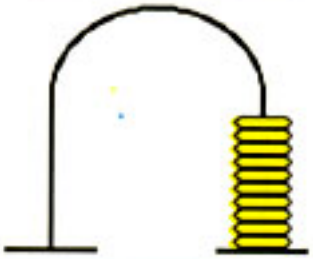

βγάζω 3	βάζω 3
3 − 3 = 0	7 + 3 = 10
0 < 3	10 > 7
	0 < 10

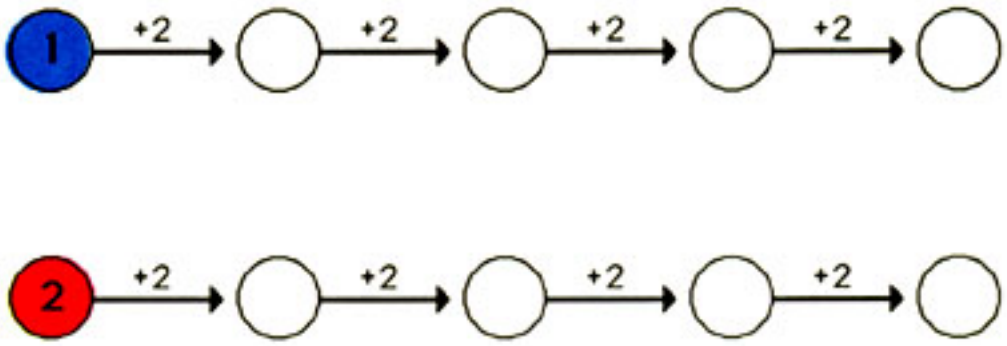

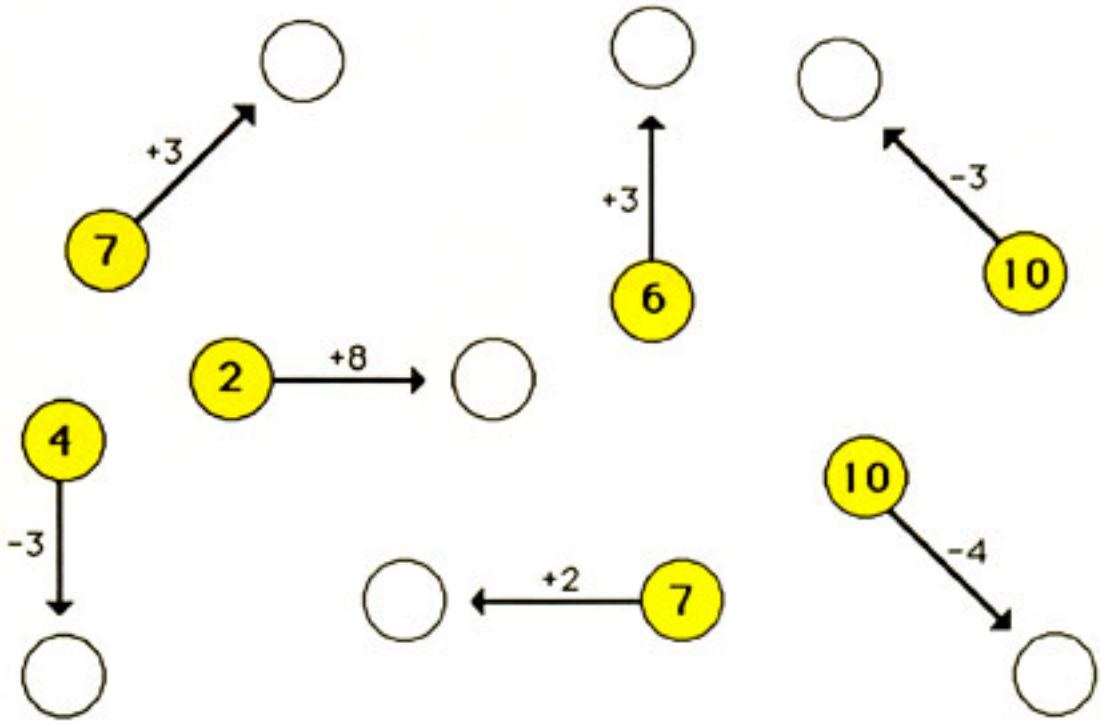

1
+2
+2
+2
+2
2
+2
+2
+2
+2

7
+3
6
+3
10
-3
2
+8
4
-3
7
+2
10
-4

3
7
0
4
6

+3 →

7
9
6
8
5

−5 →

9 10 6

−3 ↓ ↓ ↓

□ 2 1

2 5 0 4 1

+5 ↓

□

10

−1 −2 −3 −4 −5

□ □ □ □ □

10	3	10	5	4
−4			+2	
	10	9		10

Πίνακας της πρόσθεσης

+	0	1	2	3
0	0	1	2	3
1	1	2	3	4
2	2	3	4	5
3	3	4	5	6

1 + 1 = 2

2 + 3 = 5

+	0	1	2	3	4	5	6	7	8	9	10
0											
1											
2				5							
3											
4			6								
5											
6											
7											
8											
9											
10											